पाठ 4

11 से 50 तक की संख्याएँ

देखो और समझो

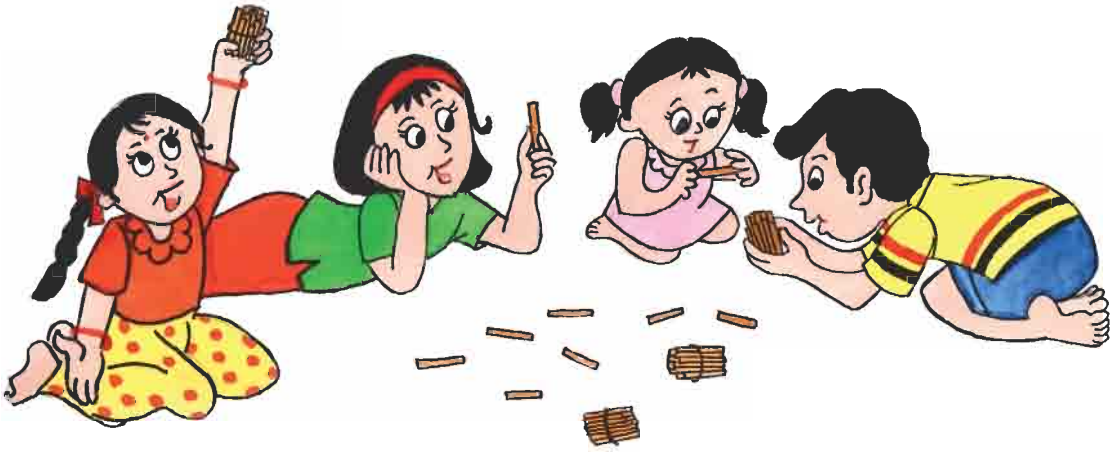

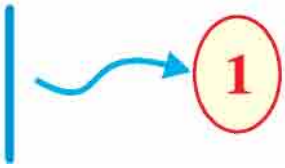

1 इकाई

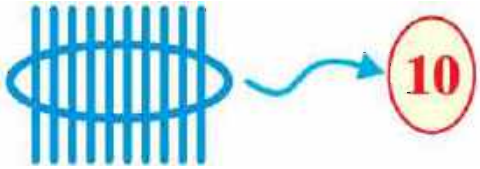

1 दहाई

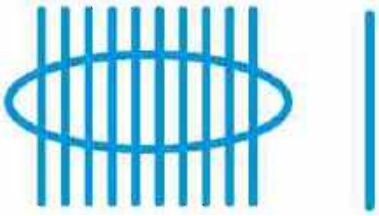	11
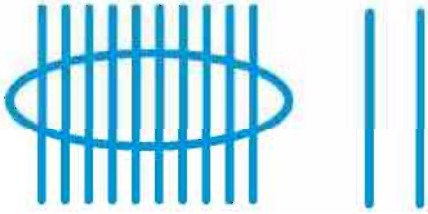	12

गिने व लिखें (11 से 20 तक की संख्याएँ)

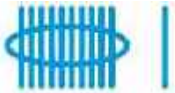	11				
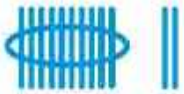	12				
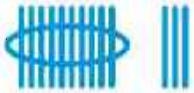	13				
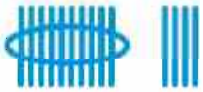	14				
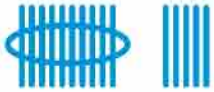	15				
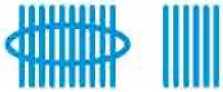	16				
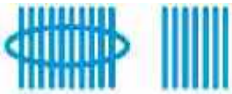	17				
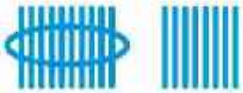	18				
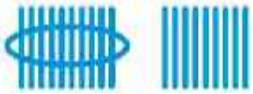	19				
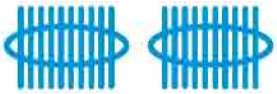	20				

गिने व लिखें

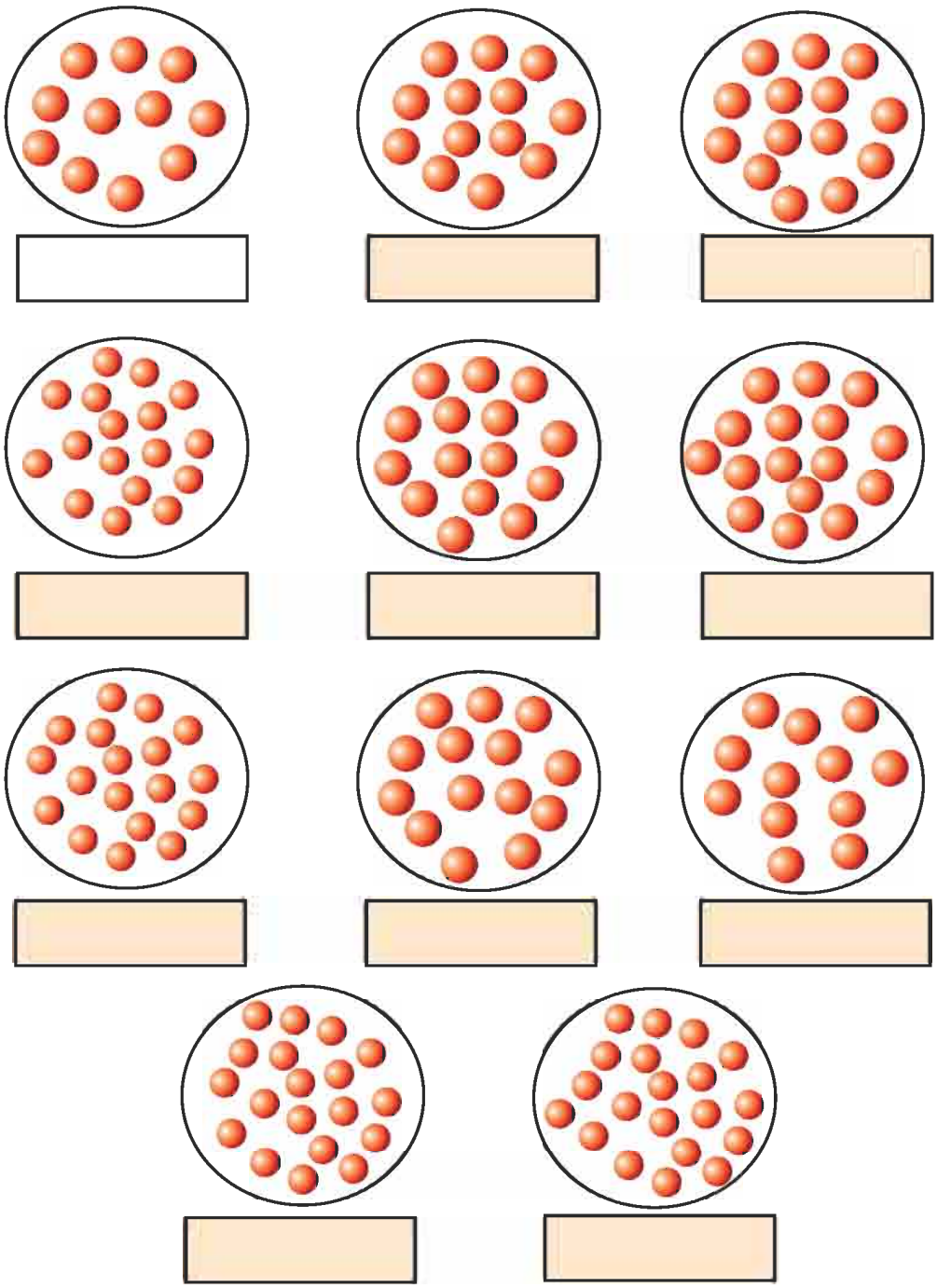

क्रम से मिलाएँ

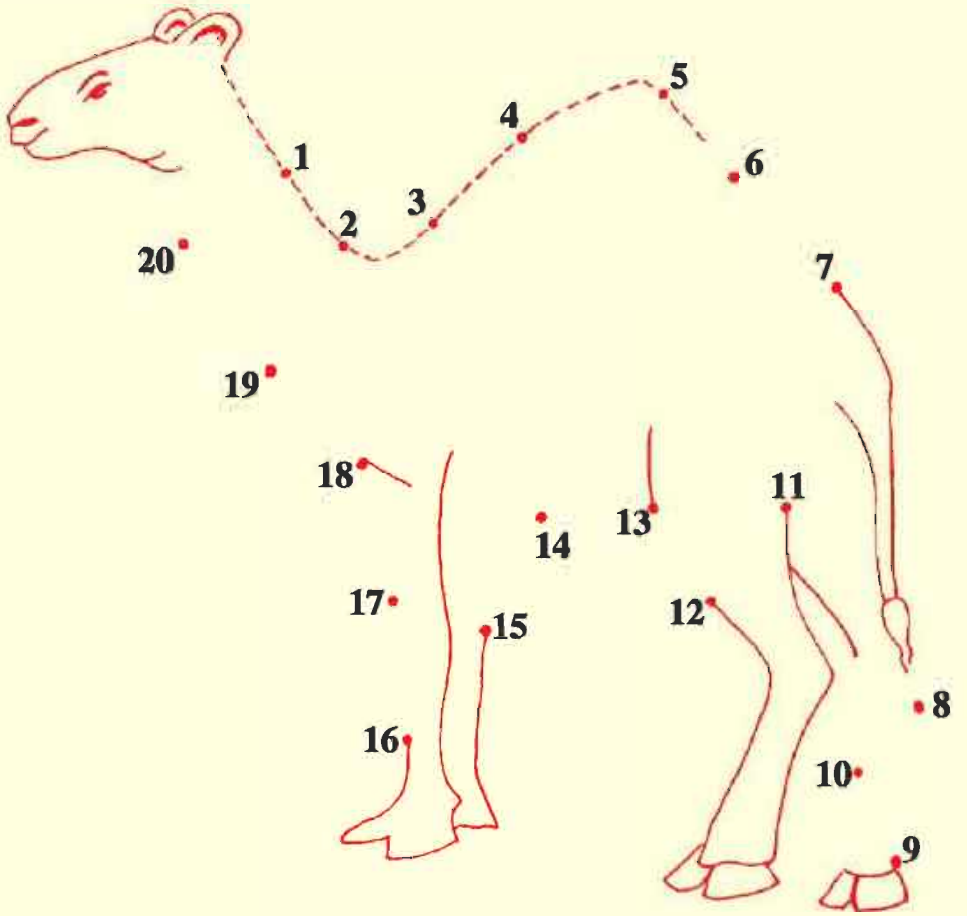

दस-दस पर घेरे लगाइए और बची वस्तुओं की संख्या एवं बनी संख्या लिखिए

चित्र/वस्तुएँ	10-10 के कितने घेरे (दहाई)	शेष बची (इकाई)	बनी संख्या
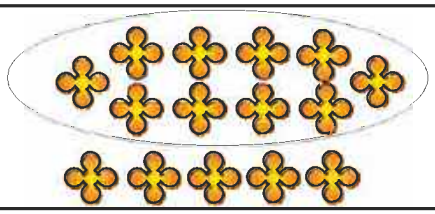	1	5	15
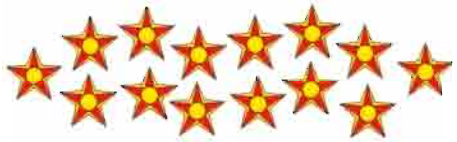			
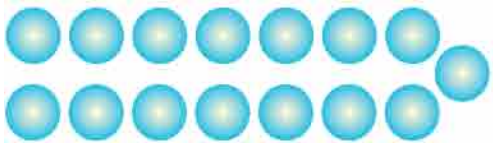			
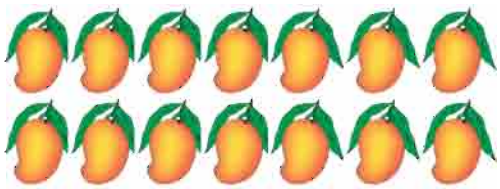			
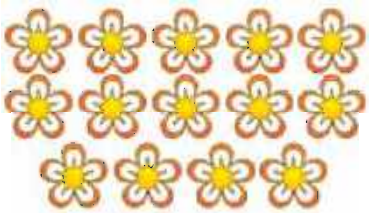			

20 तक की संख्याएँ

●●●●●●●●●●	10
●●●●●●●●●● ●	11
●●●●●●●●●● ●●	
●●●●●●●●●● ●●●	
●●●●●●●●●● ●●●●	
●●●●●●●●●● ●●●●●	
●●●●●●●●●● ●●●●●●	
●●●●●●●●●● ●●●●●●●	
●●●●●●●●●● ●●●●●●●●	
●●●●●●●●●● ●●●●●●●●●	
●●●●●●●●●● ●●●●●●●●●●	

बढ़ते क्रम में संख्याएँ

10	11	12	13	14	15	16	17	18	19	20

घटते क्रम में संख्याएँ

20	19	18	17	16	15	14	13	12	11	10

क्रम से लिखिए

10	11									
20	19									
14	15									
15	14									
13	14									

गिने व लिखें (21 से 30 तक की संख्याएँ)

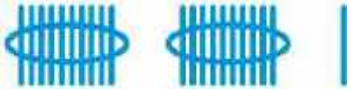	21				
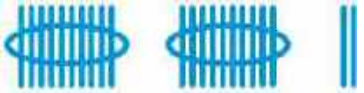	22				
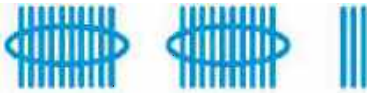	23				
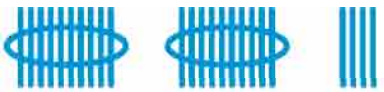	24				
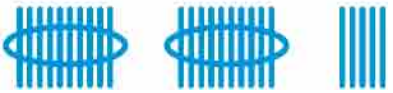	25				
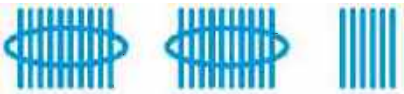	26				
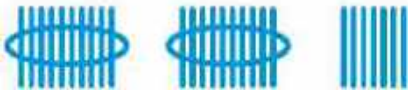	27				
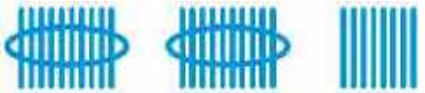	28				
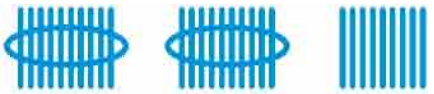	29				
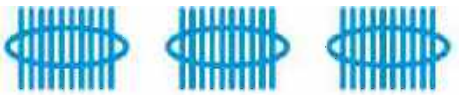	30				

क्रम से मिलाएँ

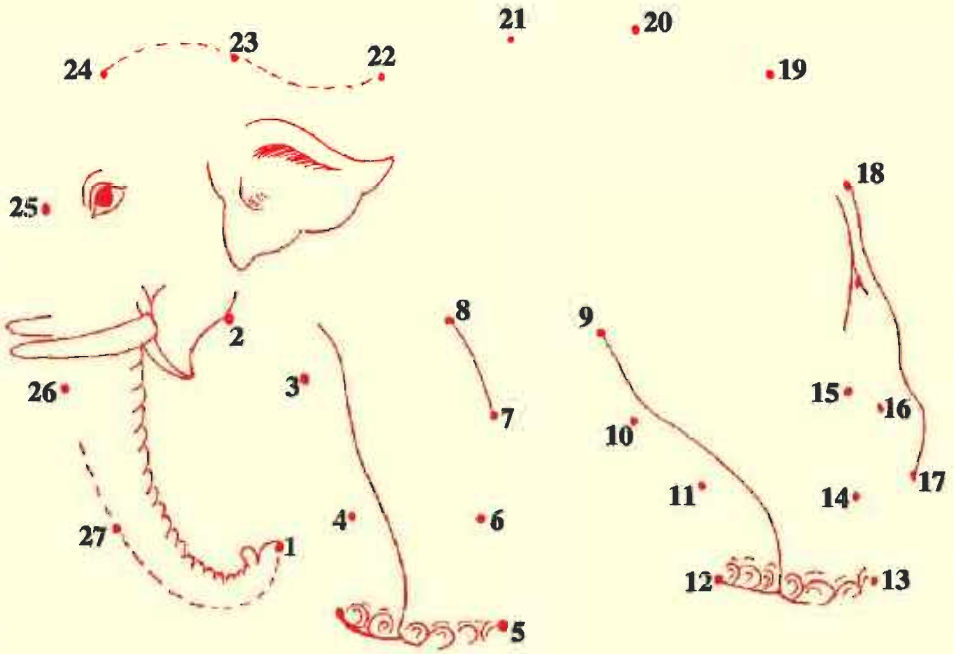

30 तक की संख्याएँ

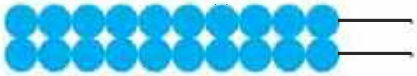	20
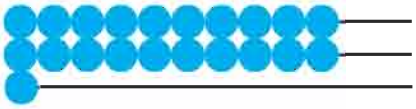	21
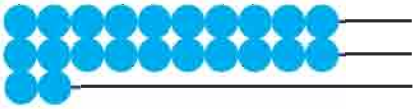	
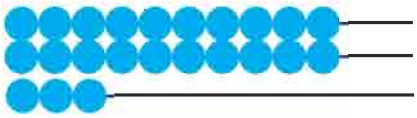	
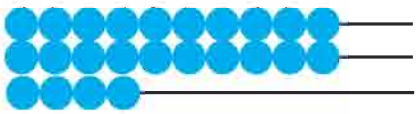	
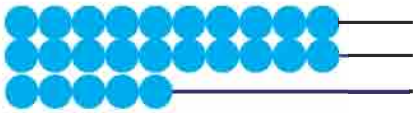	
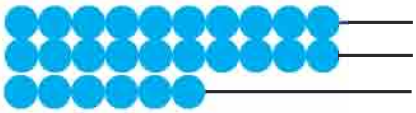	
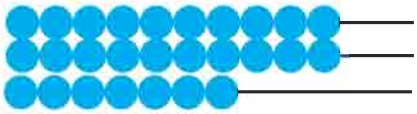	
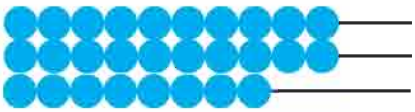	
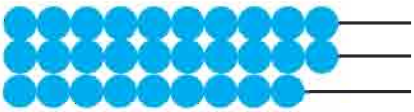	
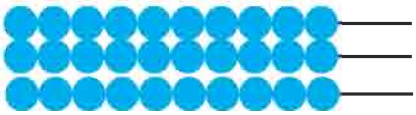	

बढ़ते क्रम में संख्याएँ

20	21	22	23	24	25	26	27	28	29	30

घटते क्रम में संख्याएँ

30	29	28	27	26	25	24	23	22	21	20

क्रम से लिखिए

20	21									
30	29									
24	25									
25	24									
23	24									

गिने व लिखें (31 से 40 तक की संख्याएँ)

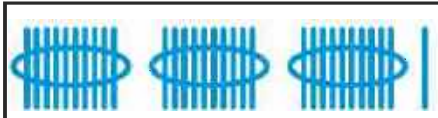	31				
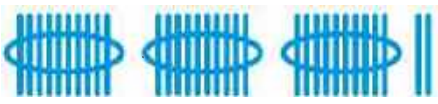	32				
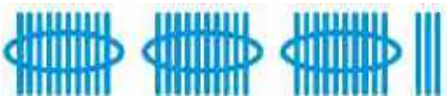	33				
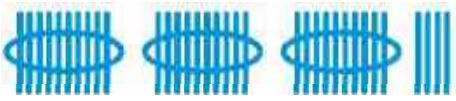	34				
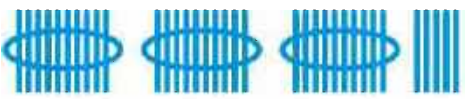	35				
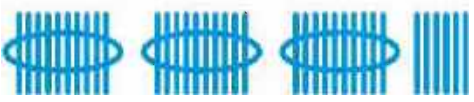	36				
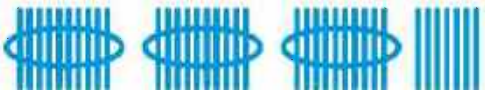	37				
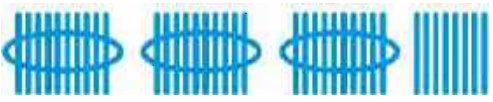	38				
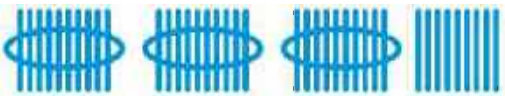	39				
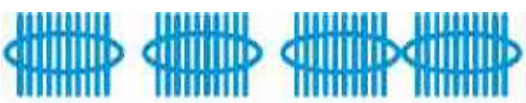	40				

35 तक की संख्याएँ

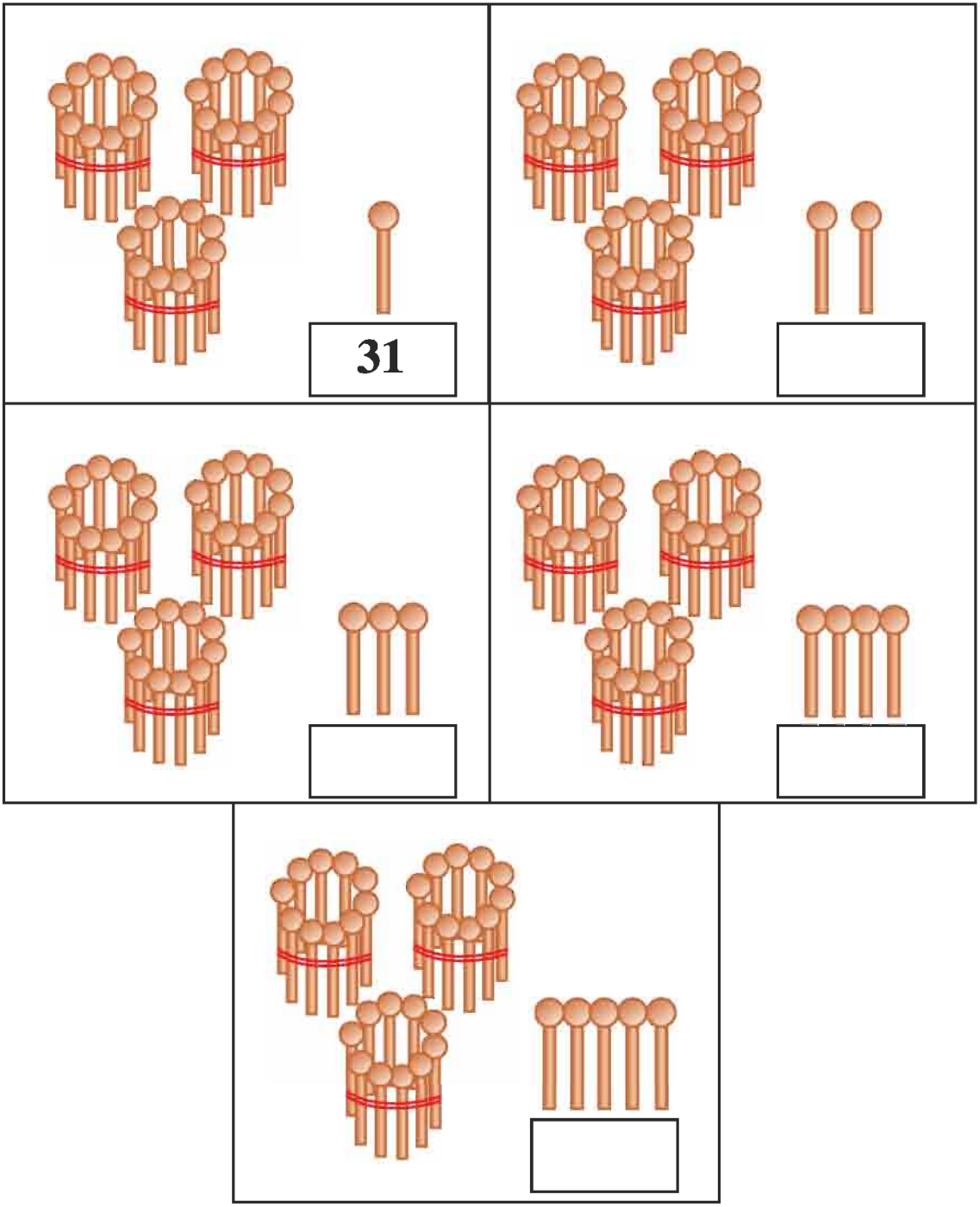

40 तक की संख्याएँ

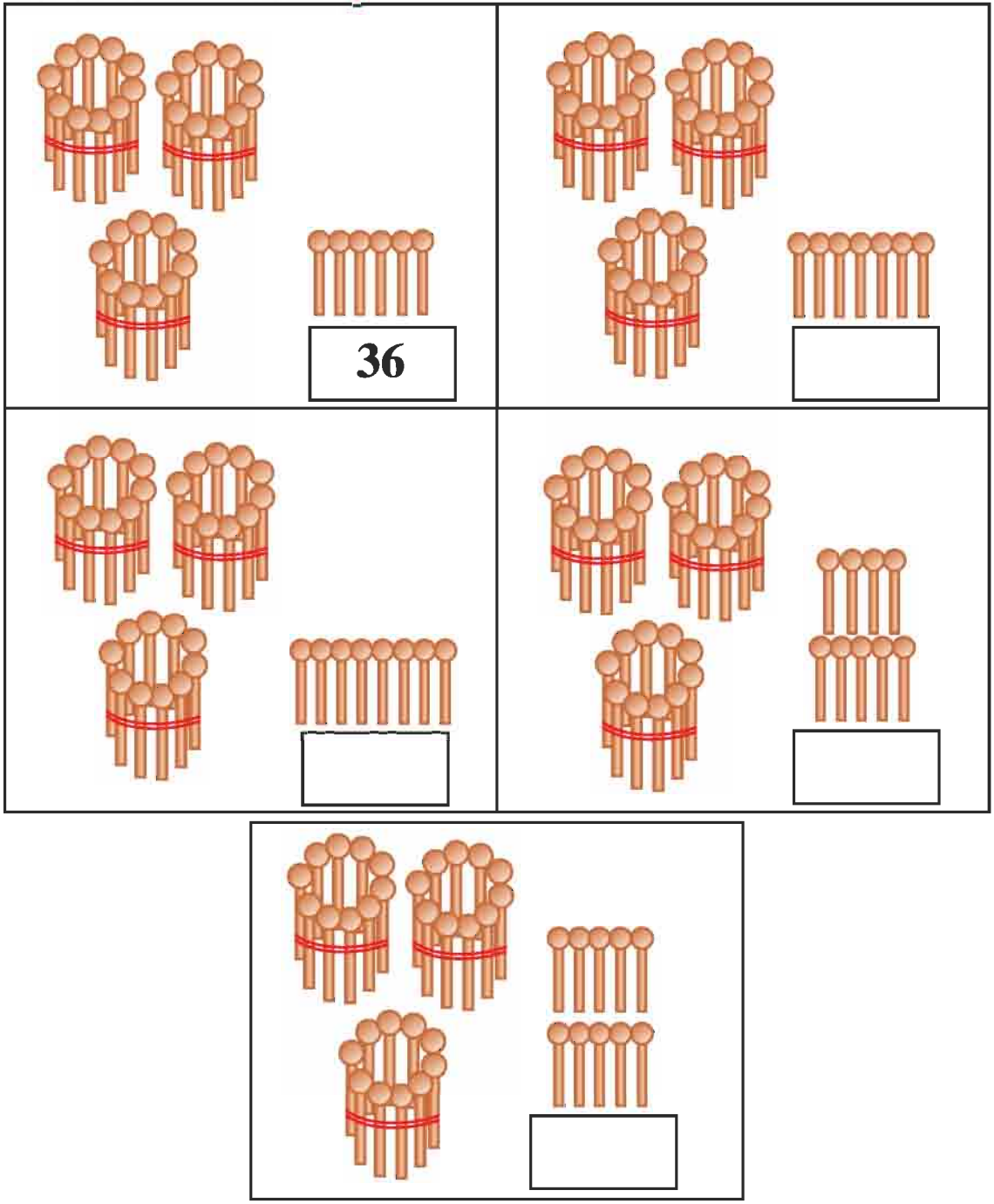

गिने व लिखें (41 से 50 तक की संख्याएँ)

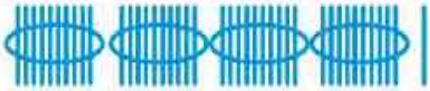	41				
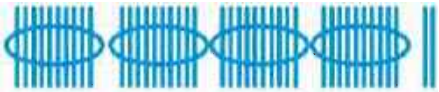	42				
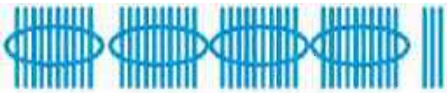	43				
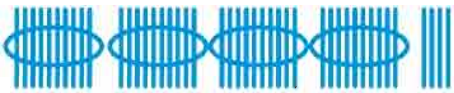	44				
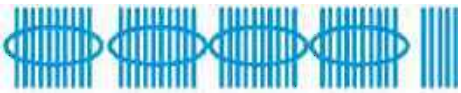	45				
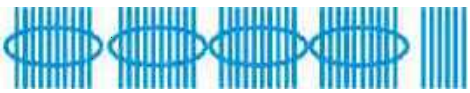	46				
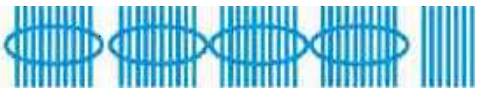	47				
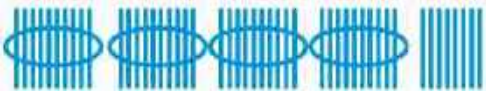	48				
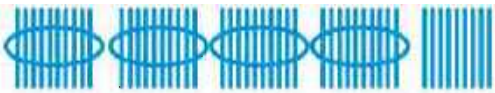	49				
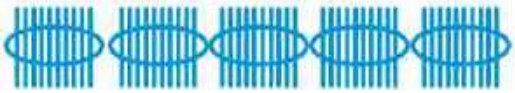	50				

45 तक की संख्याएँ

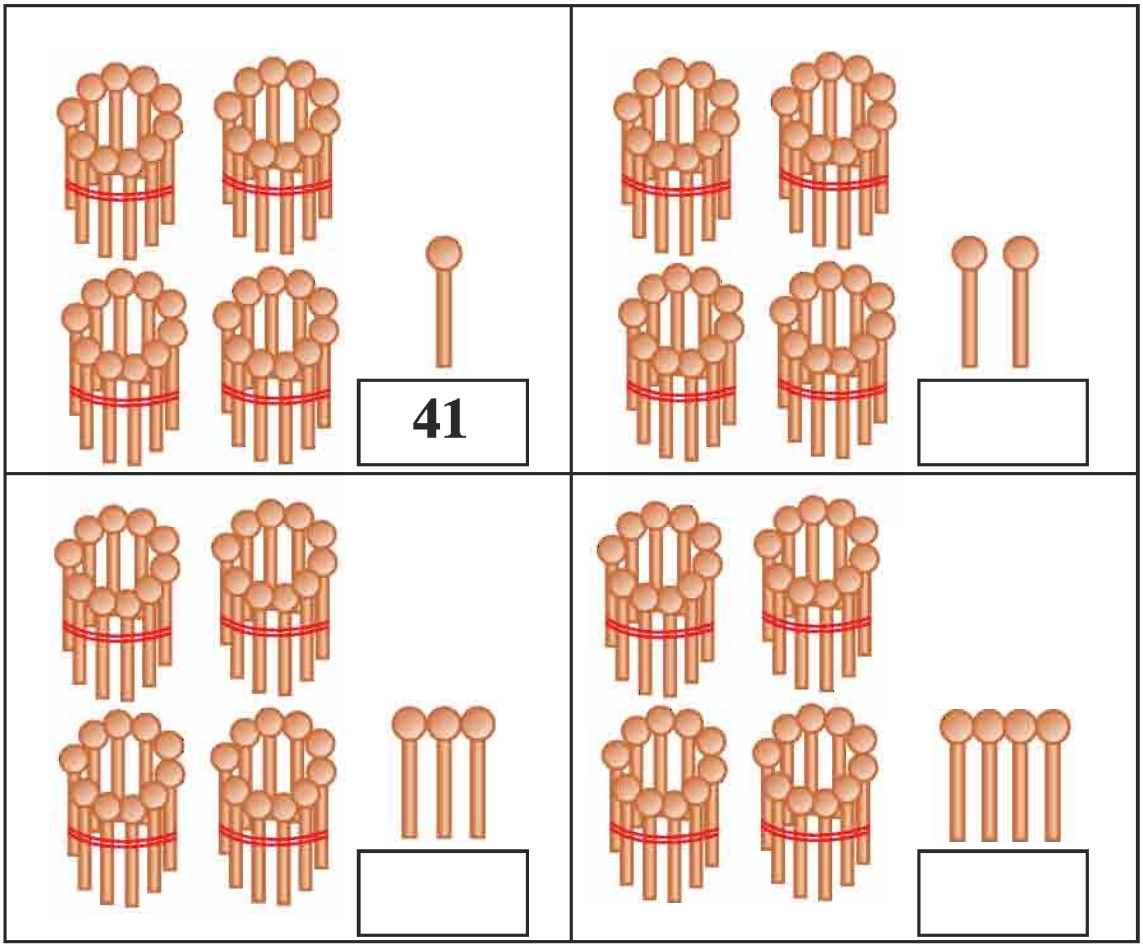

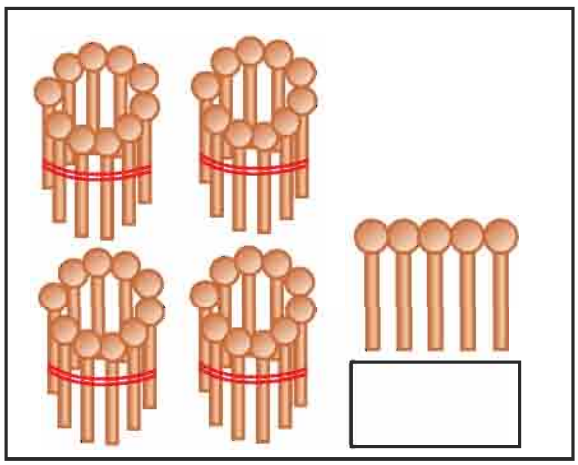

50 तक की संख्याएँ

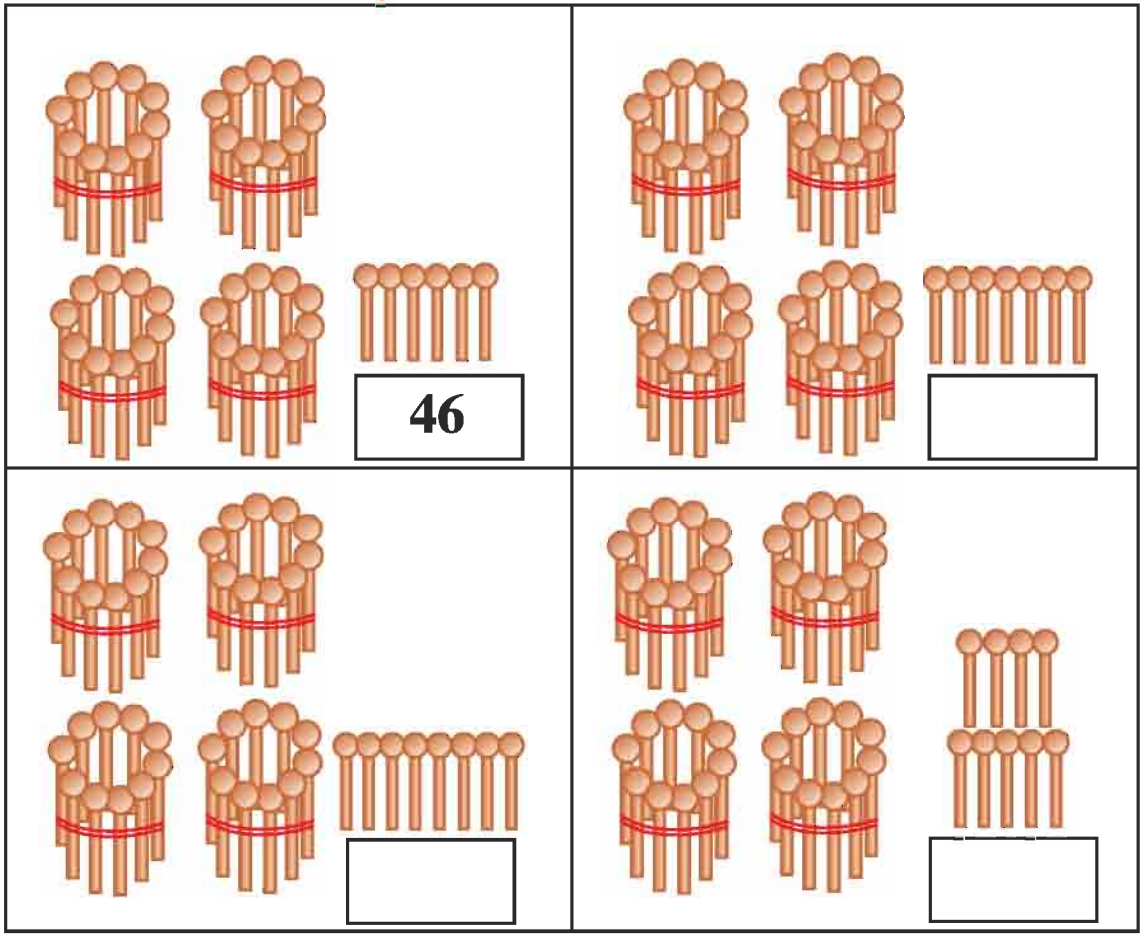

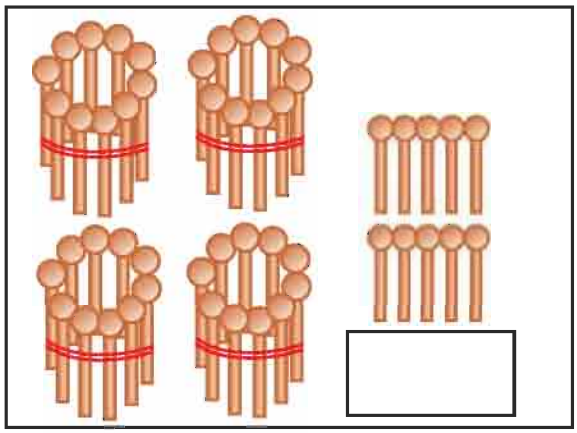

लिखें

21		31		41	
22		32		42	
23		33		43	
24		34		44	
25		35		45	
26		36		46	
27		37		47	
28		38		48	
29		39		49	
30		40		50	

अभ्यास

31	32	33	34	35	36	37	38	39
27								
3								
38								
15								

10	9	8						
20	19	18						

20	18	16						
27	25	23						

39	36	33						
46	43	40						

एक से एक मिलाइए

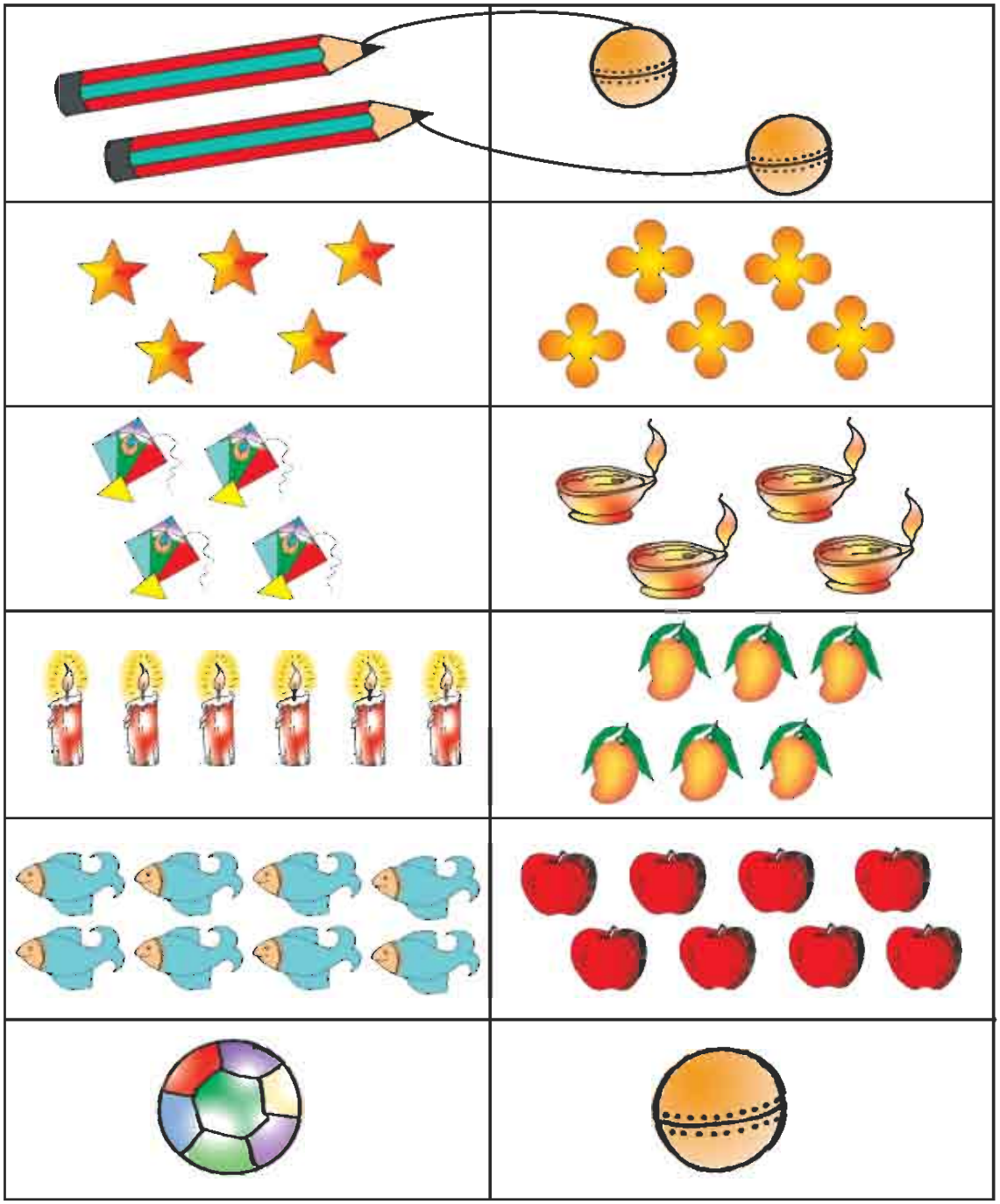

विविध प्रश्नावली 1

1.

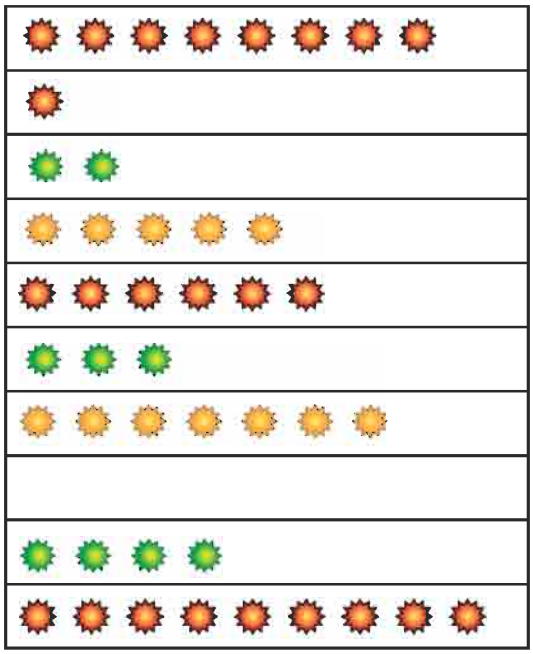

सही मिलान कीजिए

1
2
3
4
5
6
7
8
9
0

2.

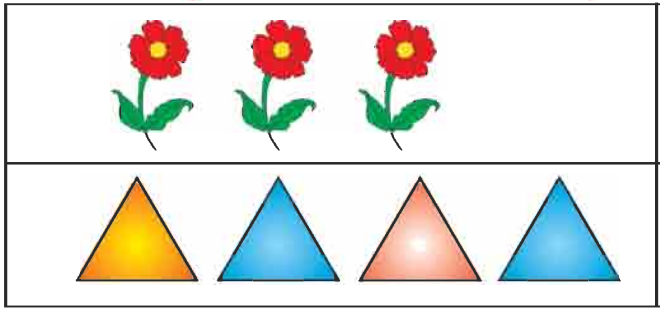

गिनिए और संख्या लिखिए

3.

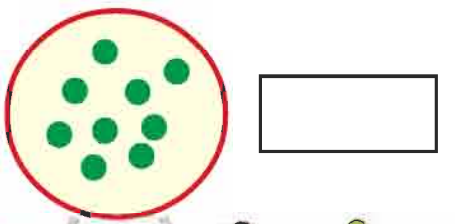

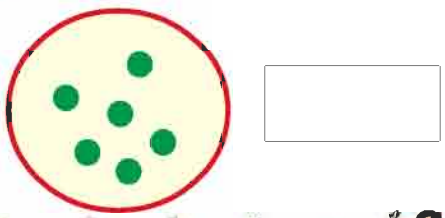

किसमें अधिक वस्तुएँ है, बताइए

- 8 बार तालियाँ बजाइए।
- 7 कंकड़ लाइए।
- 5 कदम चलिए।

4.

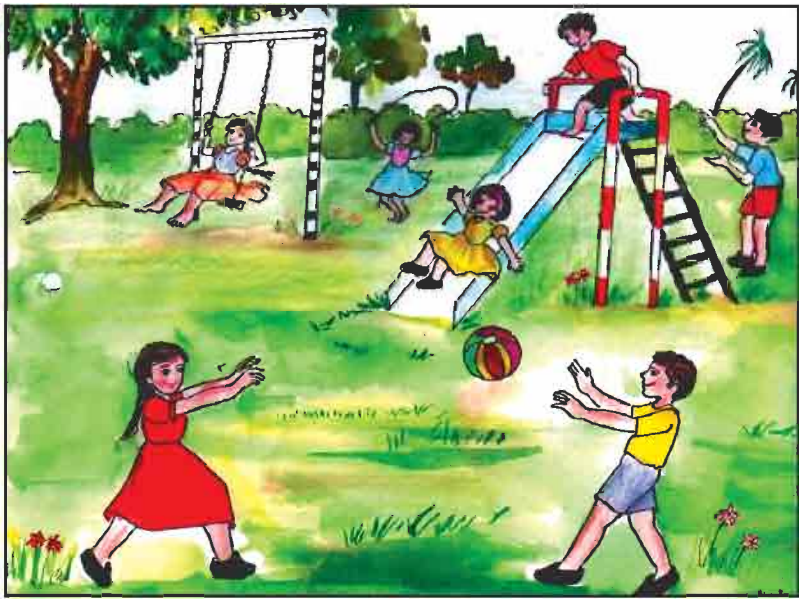

चित्र देखकर उत्तर बताइए

- चित्र में कितनी लड़कियाँ हैं? ☐
- चित्र में कितने लड़के हैं? ☐

5.

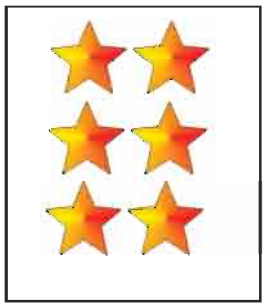

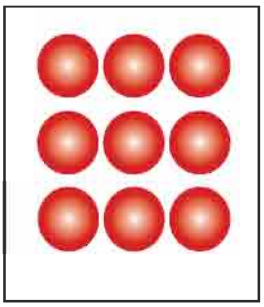

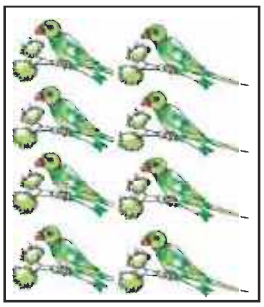

गिनकर अंकों में लिखिए-