Exercise: 7.2 (Page No: 123)

1.

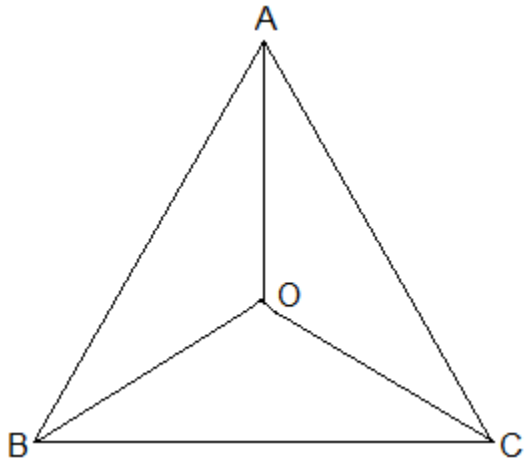

In an isosceles triangle ABC, with AB = AC, the bisectors of ∠B and ∠C intersect each other at O. Join A to O. Show that :

(i) OB = OC (ii) AO bisects ∠A

Solution:

Given:

-> AB = AC and

-> the bisectors of ∠B and ∠C intersect each other at O

(i) Since ABC is an isosceles with AB = AC,

=> ∠B = ∠C

⇒ 1/2 ∠B = 1/2 ∠C

⇒ ∠OBC = ∠OCB (Angle bisectors)

∴ OB = OC (Side opposite to the equal angles are equal.)

(ii) In ΔAOB and ΔAOC,

AB = AC (Given in the question)

AO = AO (Common arm)

OB = OC (As Proved Already)

So, ΔAOB ≅ ΔAOC by SSS congruence condition.

∠BAO = ∠CAO (by CPCT)

Thus, AO bisects ∠A.

2.

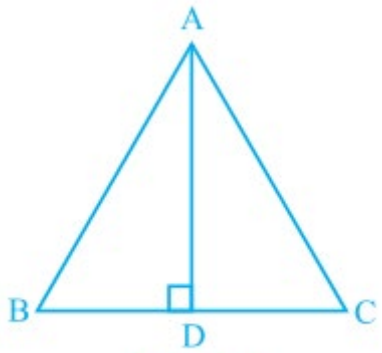

Fig. 7.30

Solution:

In ΔABC, AD is the perpendicular bisector of BC (see Fig. 7.30). Show that ΔABC is an isosceles triangle in which AB = AC.

It is given that AD is the perpendicular bisector of BC

To prove:

AB = AC

Proof:

In ΔADB and ΔADC,

AD = AD (It is the Common arm)

$\angle ADB = \angle ADC$

BD = CD (Since AD is the perpendicular bisector)

So, ΔADB ≅ ΔADC by **SAS congruency criterion**.

AB = AC (by CPCT)

3.

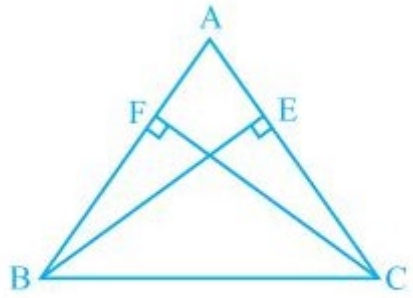

Fig. 7.31

Solution:

ABC is an isosceles triangle in which altitudes BE and CF are drawn to equal sides AC and AB respectively (see Fig. 7.31). Show that these altitudes are equal.

Given:

(i) BE and CF are altitudes.

(ii) AC = AB

To prove:

BE = CF

Proof:

Triangles ΔAEB and ΔAFC are similar by AAS congruency since

∠A = ∠A (It is the common arm)

∠AEB = ∠AFC (They are right angles)

AB = AC (Given in the question)

∴ ΔAEB ≅ ΔAFC and so, BE = CF (by CPCT).

4.

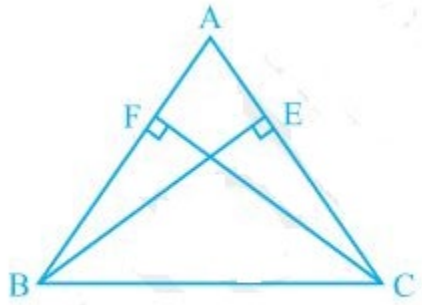

Fig. 7.32

Solution:

ABC is a triangle in which altitudes BE and CF to sides AC and AB are equal (see Fig. 7.32). Show that

(i) ΔABE ≅ ΔACF

(ii) AB = AC, i.e., ABC is an isosceles triangle.

It is given that BE = CF

(i) In ΔABE and ΔACF,

∠A = ∠A (It is the common angle)

∠AEB = ∠AFC (They are right angles)

BE = CF (Given in the question)

∴ ΔABE ≅ ΔACF by **AAS congruency condition**.

(ii) AB = AC by CPCT and so, ABC is an isosceles triangle.

5.

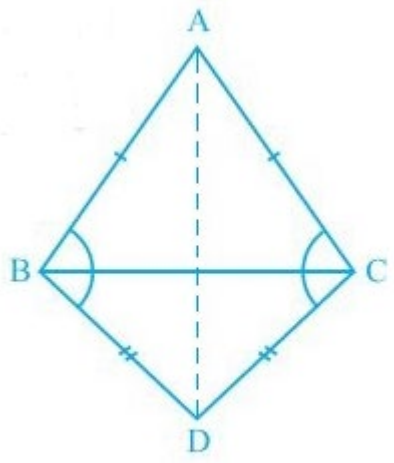

Fig. 7.33

Solution:

ABC and DBC are two isosceles triangles on the same base BC (see Fig. 7.33). Show that ∠ABD = ∠ACD.

In the question, it is given that ABC and DBC are two isosceles triangles.

We will have to show that $\angle ABD = \angle ACD$

Proof:

Triangles ΔABD and ΔACD are similar by SSS congruency since

AD = AD (It is the common arm)

AB = AC (Since ABC is an isosceles triangle)

BD = CD (Since BCD is an isosceles triangle)

So, ΔABD ≅ ΔACD.

∴ $\angle ABD = \angle ACD$ by CPCT.

6.

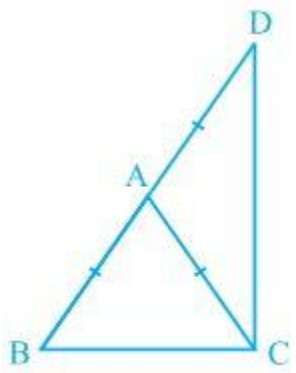

Fig. 7.34

Solution:

ΔABC is an isosceles triangle in which AB = AC. Side BA is produced to D such that AD = AB (see Fig. 7.34). Show that $\angle BCD$ is a right angle.

It is given that AB = AC and AD = AB

We will have to now prove $\angle BCD$ is a right angle.

Proof:

Consider ΔABC,

AB = AC (It is given in the question)

Also, $\angle ACB = \angle ABC$ (They are angles opposite to the equal sides and so, they are equal)

Now, consider ΔACD,

AD = AB

Also, $\angle ADC = \angle ACD$ (They are angles opposite to the equal sides and so, they are equal)

Now,

In ΔABC,

$\angle CAB + \angle ACB + \angle ABC = 180^\circ$

So, $\angle CAB + 2\angle ACB = 180^\circ$

$\Rightarrow \angle CAB = 180^\circ - 2\angle ACB$-- (i)

Similarly in ΔADC,

$\angle CAD = 180^\circ - 2\angle ACD$-- (ii)

also,

$\angle CAB + \angle CAD = 180^\circ$ (BD is a straight line.)

Adding (i) and (ii) we get,

$\angle CAB + \angle CAD = 180^\circ - 2\angle ACB + 180^\circ - 2\angle ACD$

$\Rightarrow 180^\circ = 360^\circ - 2\angle ACB - 2\angle ACD$

$\Rightarrow 2(\angle ACB + \angle ACD) = 180^\circ$

$\Rightarrow \angle BCD = 90^\circ$

7. ABC is a right-angled triangle in which $\angle A = 90^\circ$ and AB = AC. Find $\angle B$ and $\angle C$.

Solution:

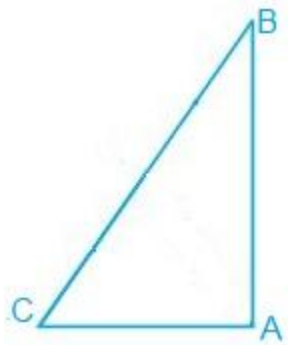

In the question, it si given that

$\angle A = 90^\circ$ and AB = AC

AB = AC

$\Rightarrow \angle B = \angle C$ (They are angles opposite to the equal sides and so, they are equal)

Now,

$\angle A + \angle B + \angle C = 180^\circ$ (Since the sum of the interior angles of the triangle)

$\therefore 90^\circ + 2\angle B = 180^\circ$

$\Rightarrow 2\angle B = 90^\circ$

$\Rightarrow \angle B = 45^\circ$

So, $\angle B = \angle C = 45^\circ$

8. Show that the angles of an equilateral triangle are 60° each.

Solution:

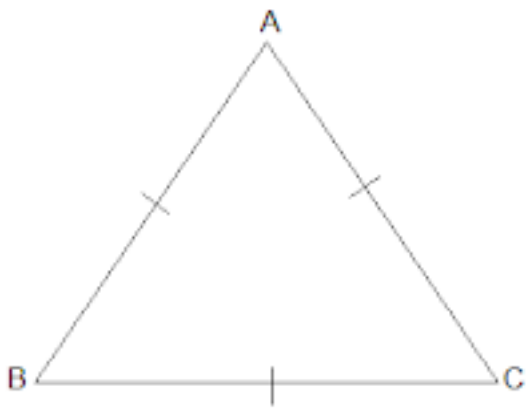

Let ABC be an equilateral triangle as shown below:

Here, BC = AC = AB (Since the length of all sides is same)

$\Rightarrow \angle A = \angle B = \angle C$ (Sides opposite to the equal angles are equal.)

Also, we know that

$\angle A + \angle B + \angle C = 180^\circ$

$\Rightarrow 3\angle A = 180^\circ$

$\Rightarrow \angle A = 60^\circ$

$\therefore \angle A = \angle B = \angle C = 60^\circ$

So, the angles of an equilateral triangle are always 60° each.