Intext Questions - 1 Page: 100

1. An object has moved through a distance. Can it have zero displacement? If yes, support your answer with an example.

Solution

Yes, an object moving a certain distance can have zero total displacement. Displacement refers to the shortest distance between the initial and the final positions of the object. Even if an object moves through a considerable distance, if it eventually comes back to its initial position, the corresponding displacement of the object would be zero.

2. A farmer moves along the boundary of a square field of side 10m in 40 s. What will be the magnitude of displacement of the farmer at the end of 2 minutes 20 seconds from his initial position?

Solution

Given that the farmer covers the entire boundary of the square field in 40 seconds, the total distance traveled by the farmer in 40 seconds is 4*(10) = 40 meters.

Therefore, the average distance covered by the farmer in one second is: $\frac{40m}{40} = 1m$

Two minutes and 20 seconds can be written as 140 seconds. The total distance traveled by the farmer in this timeframe is: $1m * 140 = 140m$

Since the farmer is moving along the boundary of the square field, the total number of laps completed by the farmer will be: $\frac{140}{40} = 3.5\ laps$

Now, the total displacement of the farmer depends on the initial position. If the initial position of the farmer is at one corner of the field, the terminal position would be at the opposite corner (since the field is square).

In this case, the total displacement of the farmer will be equal to the length of the diagonal line across the opposite corners of the square.

Applying the Pythagoras theorem, the length of the diagonal can be obtained as follows: $\sqrt{10 + 10^2}$ = $\sqrt{200}$ = **14.14m**.

This is the **maximum** possible displacement of the farmer.

If the initial position of the farmer is at the mid-point between two adjacent corners of the square, the net displacement of the farmer would be equal to the side of the square, which is 10m. This is the **minimum** displacement.

If the farmer starts at a random point around the perimeter of the square, his net displacement after traveling 140m will lie between 10m and 14.14m.

3. Which of the following is true for displacement? (a) It cannot be zero. (b) Its magnitude is greater than the distance travelled by the object.

Solution

Neither of the statements are true. Statement (a) is false because the displacement of an object which travels a certain distance and comes back to its initial position is zero. Statement (b) is false because the displacement of an object can be equal to, but never greater than the distance traveled.

Intext Questions - 2 Page: 102

1. Distinguish between speed and velocity.

Solution

Difference Between Speed and Velocity	
Velocity	**Speed**
It refers to the displacement of a given object over a time interval.	It refers to the distance moved by an object over a time interval.
It has a specific direction	It does not have any direction.
Velocity = $\frac{\text{displacement}}{\text{time}}$	Speed = $\frac{\text{distance}}{\text{time}}$
Velocity can hold a negative value	Speed cannot hold a negative value.

2. Under what condition(s) is the magnitude of average velocity of an object equal to its average speed?

Solution

Since average speed is the total distance traveled in a time frame and velocity is the total displacement in the time frame, the magnitude of average velocity and average speed will be the same when the total

distance traveled is equal to the displacement.

3. What does the odometer of an automobile measure?

Solution

The odometer measures the total distance traveled by the automobile.

4. What does the path of an object look like when it is in uniform motion?

Solution

The path of an object in uniform motion is a straight line.

5. During an experiment, a signal from a spaceship reached the ground station in five minutes. What was the distance of the spaceship from the ground station? The signal travels at the speed of light, that is, 3×10^8 m/s.

Solution

Given that the signal travels in a straight line, the distance between the spaceship and the ground station is equal to the total distance traveled by the signal.

5 minutes = 5*60 seconds = 300 seconds.

Speed of the signal = 3×10^8 m/s.

Therefore, total distance = (3×10^8 m/s) * 300s

= $9*10^{10}$ meters.

Intext Questions - 3 Page: 103

1. When will you say a body is in (i) uniform acceleration? (ii) non-uniform acceleration?

Solution

Uniform Acceleration: In this type of acceleration, the body moves along a straight line and its velocity increases/decreases at a uniform rate (it changes at a constant rate in any constant time interval).

Non-Uniform Acceleration: In this type of acceleration, the body moves along a straight line and its velocity increases/decreases at a rate that is not uniform (it changes at a different rate for a given constant time interval).

2. A bus decreases its speed from 80 km h–1 to 60 km h–1 in 5 s. Find the acceleration of the bus.

Solution

Given, the initial velocity (u) = 80km/hour = $\frac{80,000m}{3600s}$ = 22.22 m.s^{-1}

The final velocity (v) = 60km/hour = $\frac{60,000m}{3600s}$ = 16.66 m.s^{-1}

Time frame, t = 5 seconds.

Therefore, acceleration (a) = $\frac{v-u}{t} = \frac{16.66\ m.s^{-1} - 22.22\ m.s^{-1}}{5s}$

= -1.112 m.s^{-2}

Therefore, the total acceleration of the bus is -1.112m.s^{-2}. It can be noted that the negative sign indicates that the velocity of the bus is decreasing.

3. A train starting from a railway station and moving with uniform acceleration attains a speed 40 km h–1 in 10 minutes. Find its acceleration.

Solution

Given, the initial velocity (u) of the train = 0m.s^{-1} (at rest)

Terminal velocity (v) of the train = 40km/hour = 11.11 m.s^{-1}

Time interval, t = 10 minutes = 600 s.

The acceleration of the train is given by $a = \frac{v-u}{t} = \frac{11.11\ ms^{-1} - 0}{600s}$ = **0.0185 m.s^{-2}**

Intext Questions - 4 Page: 107

1. What is the nature of the distance-time graphs for uniform and non-uniform motion of an object?

Solution

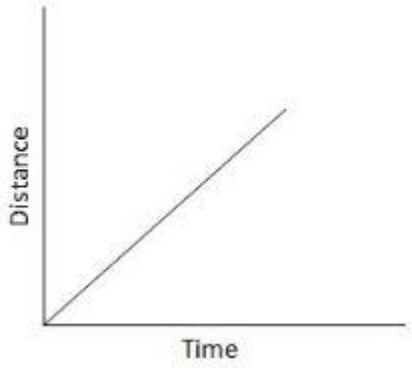

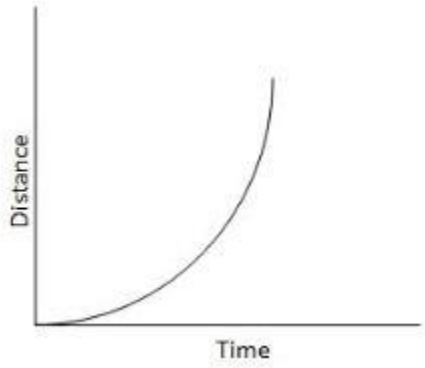

For uniform motion, the distance-time graph is a straight line. On the other hand, the distance-time graph of an object in non-uniform motion is a curve.

The graph on the left describes uniform motion and the one on the right describes non-uniform motion.

2. What can you say about the motion of an object whose distance-time graph is a straight line parallel to the time axis?

Solution

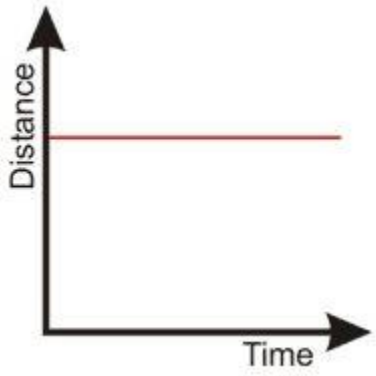

This distance-time graph can be plotted as follows.

Since there is no change in the distance traveled by the object (or the Y-Axis value) at any point in the X-Axis (time), the object is at rest.

3. What can you say about the motion of an object if its speed-time graph is a straight line parallel to the time axis?

Solution

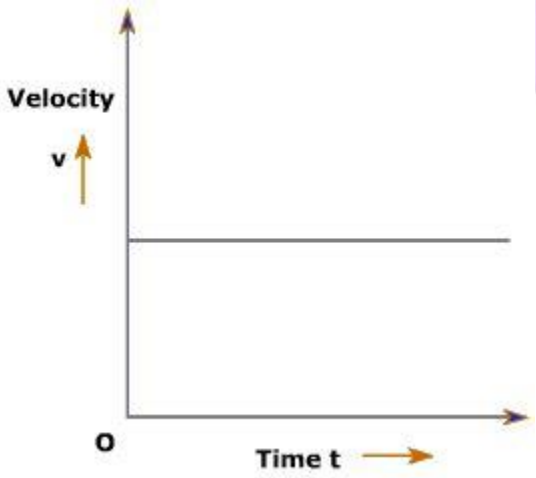

This speed-time graph can be plotted as follows.

Since there is no change in the velocity of the object (Y-Axis value) at any point of time (X-axis value), the object is said to be in uniform motion.

4. What is the quantity which is measured by the area occupied below the velocity-time graph?

Solution

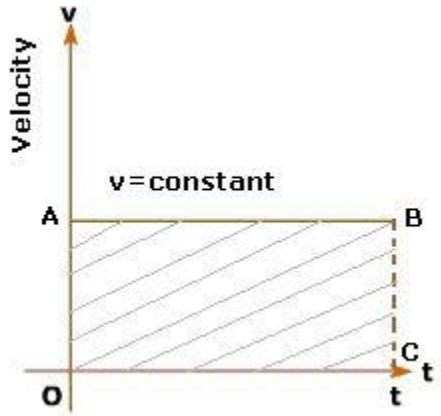

Considering an object in uniform motion, its velocity-time graph can be represented as follows.

Now, the area below the velocity-time graph is the area of the rectangle OABC, which is given by OA*OC. But OA is the velocity of the object and OC represents time. Therefore, the shaded area can be represented as:

Area under the velocity-time graph = velocity*time.

Substituting the value of velocity as $\frac{displacement}{time}$ in the previous equation, it is found that the area under the velocity-time graph represents the total displacement of the object.

Intext Questions - 5 Page: 109,110

1. A bus starting from rest moves with a uniform acceleration of 0.1 m s^{-2} for 2 minutes. Find (a) the speed acquired, (b) the distance travelled.

Solution

(a) Given, the bust starts from rest. Therefore, initial velocity (u) = 0 m/s

Acceleration (a) = 0.1 m.s^{-2}

Time = 2 minutes = 120 s

Acceleration is given by the equation $a = \frac{v-u}{t}$

Therefore, terminal velocity (v) = $(at) + u$

= (0.1 m.s^{-2} * 120s) + 0 m.s^{-1}

= 12m.s^{-1} + 0 m.s^{-1}

Therefore, terminal velocity (v) = 12m/s

(b) As per the third motion equation, $2as = v^2 - u^2$

Since a = 0.1 m.s^{-2}, v = 12 m.s^{-1}, u = 0 m.s^{-1}, and t = 120s, the following value for s (distance) can be obtained.

Distance, s = $\frac{v^2-u^2}{2a}$

= $\frac{12^2-0^2}{2(0.1)}$

Therefore, s = 720m.

The speed acquired is 12m.s^{-1} and the total distance traveled is 720m.

2. A train is travelling at a speed of 90 km h^{-1}. Brakes are applied so as to produce a uniform acceleration of –0.5 m s^{-2}. Find how far the train will go before it is brought to rest.

Solution

Given, initial velocity (u) = 90 km/hour = 25 m.s^{-1}

Terminal velocity (v) = 0 m.s^{-1}

Acceleration (a) = -0.5 m.s^{-2}

As per the third motion equation, $v^2 - u^2 = 2as$

Therefore, distance traveled by the train (s) = $\frac{v^2-u^2}{2a}$

s = $\frac{(0^2)-(25^2)}{2(-0.5)}$ meters = 625 meters

The train must travel 625 meters at an acceleration of -0.5 ms^{-2} before it reaches the rest position.

3. A trolley, while going down an inclined plane, has an acceleration of 2 cm s^{-2}. What will be its velocity 3 s after the start?

Solution

Given, initial velocity (u) = 0 (the trolley begins from the rest position)

Acceleration (a) = 0.02 ms^{-2}

Time (t) = 3s

As per the first motion equation, $v = u + at$

Therefore, terminal velocity of the trolley (v) = 0 + $(0.02\ ms^{-2})(3s)$ = 0.06 ms^{-2}

Therefore, the velocity of the trolley after 3 seconds will be 6 cm.s^{-2}

4. A racing car has a uniform acceleration of 4 m s^{-2}. What distance will it cover in 10 s after start?

Solution

Given, the car is initially at rest; initial velocity (u) = 0 ms^{-1}

Acceleration (a) = 4 ms^{-2}

Time period (t) = 10 s

As per the second motion equation, $s = ut + \frac{1}{2}at^2$

Therefore, the total distance covered by the car (s) = $0 * 10\ m + \frac{1}{2}(4ms^{-2})(10s)^2$

= 200 meters

Therefore, the car will cover a distance of 200 meters after 10 seconds.

5. A stone is thrown in a vertically upward direction with a velocity of 5 m s^{-1}. If the acceleration of the stone during its motion is 10 m s^{-2} in the downward direction, what will be the height attained by the stone and how much time will it take to reach there?

Solution

Given, initial velocity (u) = 5 m/s

Terminal velocity (v) = 0 m/s (since the stone will reach a position of rest at the point of maximum height)

Acceleration = 10 ms^{-2} in the direction opposite to the trajectory of the stone = -10 ms^{-2}

As per the third motion equation, $(v^2 - u^2) = 2as$

Therefore, the distance traveled by the stone (s) = $\frac{0^2-5^2}{2(10)}\ meters$

Distance (s) = 1.25 meters

As per the first motion equation, $v = u + at$

Therefore, time taken by the stone to reach a position of rest (maximum height) = $\frac{v-u}{a}$

= $\frac{0-5}{-10}\ seconds$

Time taken = 0.5 seconds

Therefore, the stone reaches a maximum height of 1.25 meters in a timeframe of 0.5 seconds.

Exercises Page: 112,113

1. An athlete completes one round of a circular track of diameter 200 m in 40 s. What will be the distance covered and the displacement at the end of 2 minutes 20 s?

Solution

Given, diameter of the track (d) = 200m

Therefore, circumference of the track (π*d) = 200π meters.

Distance covered in 40 seconds = 200π meters

Distance covered in 1 second = $\frac{200\pi}{40}\ meters$

Distance covered in 2minutes and 20 seconds (140 seconds) = $140 * \frac{200\pi}{40}$ meters

$= \frac{140*200*22}{40*7}$ meters = 2200 meters

Number of laps completed by the athlete in 140 seconds = $\frac{140}{40}$ = 3.5

Therefore, the final position of the athlete (with respect to the initial position) is at the opposite end of the circular track. Therefore, the net displacement will be equal to the diameter of the track, which is 200m.

Therefore, the net distance covered by the athlete is 2200 meters and the total displacement of the athlete is 200m.

2. Joseph jogs from one end A to the other end B of a straight 300 m road in 2 minutes 30 seconds and then turns around and jogs 100 m back to point C in another 1 minute. What are Joseph's average speeds and velocities in jogging (a) from A to B and (b) from A to C?

Solution

Given, distance covered from point A to point B = 300 meters

Distance covered from point A to point C = 300m + 100m = 400 meters

Time taken to travel from point A to point B = 2 minutes and 30 seconds = 150 seconds

Time taken to travel from point A to point C = 2 min 30 secs + 1 min = 210 seconds

Displacement from A to B = 300 meters

Displacement from A to C = 300m – 100m = 200 meters

Average speed = $\frac{total\ distance\ traveled}{total\ time\ taken}$

Average velocity = $\frac{total\ displacement}{total\ time\ taken}$

Therefore, the average speed while traveling from A to B = $\frac{300}{150} ms^{-1}$ = 2 m/s

Average speed while traveling from A to C = $\frac{400}{210} ms^{-1}$ = 1.9 m/s

Average velocity while traveling from A to B = $\frac{300}{150} ms^{-1}$ = 2 m/s

Average velocity while traveling from A to C = $\frac{200}{210} ms^{-1}$ = 0.95 m/s

3. Abdul, while driving to school, computes the average speed for his trip to be 20 km.h^{-1}. On his return trip along the same route, there is less traffic and the average speed is 30 km.h^{-1}. What is the average speed for Abdul's trip?

Solution

Distance traveled to reach the school = distance traveled to reach home = d (say)

Time taken to reach school = t_1

Time taken to reach home = t_2

therefore, average speed while going to school = $\frac{total\ distance\ traveled}{total\ time\ taken}$ = d/t_1 = 20 kmph

Average speed while going home = = $\frac{total\ distance\ traveled}{total\ time\ taken}$ = d/t_2= 30 kmph

Therefore, $t_1 = \frac{d}{20}$ and $t_2 = \frac{d}{30}$

Now, the average speed for the entire trip is given by $\frac{total\ distance\ traveled}{total\ time\ taken}$

$= \frac{(d+d)}{t_1+t_2}$ kmph $= \frac{2d}{\frac{d}{20}+\frac{d}{30}}$ kmph

$= \frac{\frac{2d}{3d+2d}}{60}$ kmh^{-1}

= 120/5 kmh^{-1} = 24 kmh^{-1}

Therefore, Abduls average speed for the entire trip is 24 kilometers per hour.

4. A motorboat starting from rest on a lake accelerates in a straight line at a constant rate of 3.0 m s^{-2} for 8.0 s. How far does the boat travel during this time?

Solution

Given, initial velocity of the boat = 0 m/s

Acceleration of the boat = 3 ms^{-2}

Time period = 8s

As per the second motion equation, $s = ut + \frac{1}{2}at^2$

Therefore, total distance traveled by the boat in 8 seconds = $0 + \frac{1}{2}(3)(8^2)$

= 96 meters

Therefore, the motorboat travels a distance of 96 meters in a time frame of 8 seconds.

5. A driver of a car travelling at 52 km h^{-1} applies the brakes and accelerates uniformly in the opposite direction. The car stops in 5 s. Another driver going at 3 km h^{-1} in another car applies his brakes slowly and stops in 10 s. On the same graph paper, plot the speed versus time graphs for the two cars. Which of the two cars travelled farther after the brakes were applied?

Solution

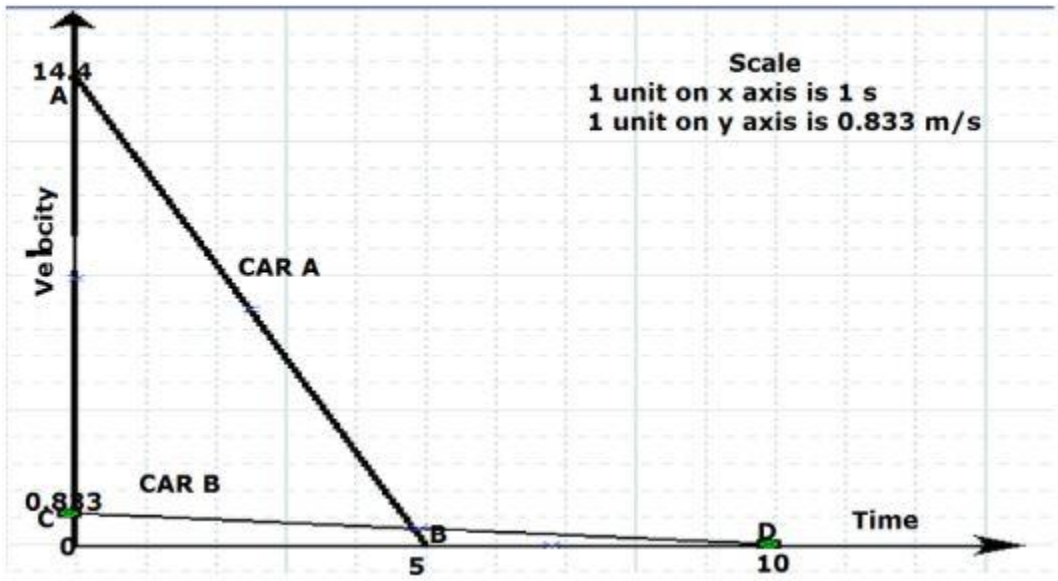

The speed v/s time graphs for the two cars can be plotted as follows.

The total displacement of each car can be obtained by calculating the area beneath the speed-time graph.

Therefore, displacement of the first car = area of triangle AOB

= (1/2)*(OB)*(OA)

But OB = 5 seconds and OA = 52 $km.h^{-1}$ = 14.44 m/s

Therefore, the area of the triangle AOB is given by: (1/2)*(5s)*(14.44ms^{-1}) = 36 meters

Now, the displacement of the second car is given by the area of the triangle COD

= (1/2)*(OD)*(OC)

But OC = 10 seconds and OC = 3$km.h^{-1}$ = 0.83 m/s

Therefore, area of triangle COD = (1/2)*(10s)*(0.83ms^{-1}) = 4.15 meters

Therefore, the first car is displaced by 36 meters whereas the second car is displaced by 4.15 meters.

Therefore, the first car (which was traveling at 52 kmph) traveled farther post the application of brakes.

6.

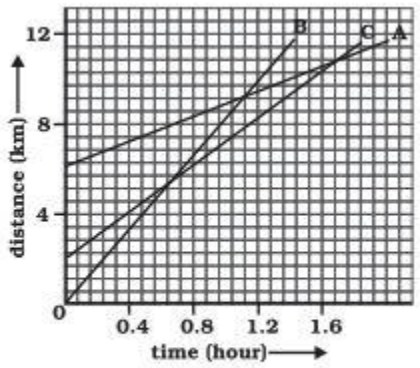

Fig. 8.11

Fig 8.11 shows the distance-time graph of three objects A,B and C. Study the graph and answer the following questions:

(a) Which of the three is travelling the fastest? (b) Are all three ever at the same point on the road? (c) How far has C travelled when B passes A? (d) How far has B travelled by the time it passes C?

Solution

(a) since the slope of line B is the greatest, B is traveling at the fastest speed.

(b) since the three lines do not intersect at a single point, the three objects never meet at the same point on the road.

(c) since there are 7 unit areas of the graph between 0 and 4 on the Y axis, 1 graph unit equals 4/7 km. Since the initial point of object C is 4 graph units away from the origin, Its initial distance from the origin is 4*(4/7)km = 16/7 km

When A passes B, the distance between the origin and C is 8km

Therefore, total distance traveled by C in this time = 8 - (16/7) km = 5.71 km

(d) the distance that object B has covered at the point where it passes C is equal to 9 graph units.

Therefore, total distance traveled by B when it crosses C = 9*(4/7) = 5.14 km

7. A ball is gently dropped from a height of 20 m. If its velocity increases uniformly at the rate of 10 m s^{-2}, with what velocity will it strike the ground? After what time will it strike the ground?

Solution

Given, initial velocity of the ball (u) = 0 (since it began at the rest position)

Distance traveled by the ball (s) = 20m

Acceleration (a) = 10 ms^{-2}

As per the third motion equation, $2as = v^2 - u^2$

Therefore, $v^2 = 2as + u^2$

= 2*(10ms^{-2})*(20m) + 0

v^2 = 400m^2s^{-2}

Therefore, v= $20ms^{-1}$

The ball hits the ground with a velocity of 20 meters per second.

As per the first motion equation, $v = u + at$

Therefore, $t = \frac{v-u}{a}$

$= \frac{(20-0)ms^{-1}}{10ms^{-2}}$

= 2 seconds

Therefore, the ball reaches the ground after 2 seconds.

8.

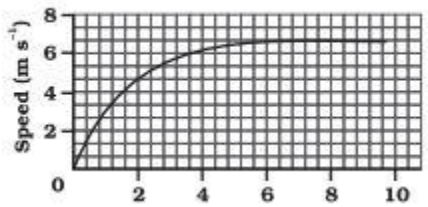

The speed-time graph for a car is shown is Fig. 8.12

(a) Find how far does the car travel in the first 4 seconds. Shade the area on the graph that represents the distance travelled by the car during the period. (b) Which part of the graph represents uniform motion of the car?

Solution

(a)

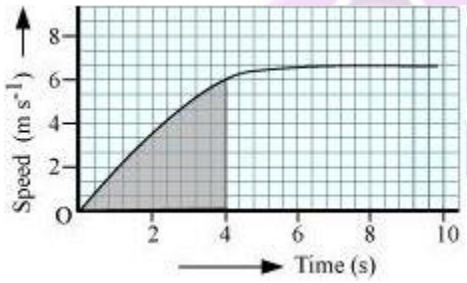

The shaded area represents the displacement of the car over a time period of 4 seconds. It can be calculated as:

(1/2)*4*6 = 12 meters. Therefore the car travels a total of 12 meters in the first four seconds.

(b) Since the speed of the car does not change from the points (x=6) and (x=10), the car is said to be in uniform motion from the 6th to the 10th second.

9. State which of the following situations are possible and give an example for each of these: (a) an object with a constant acceleration but with zero velocity (b) an object moving with an acceleration but with uniform speed. (c) an object moving in a certain direction with an

acceleration in the perpendicular direction.

Solution

(a) It is possible; an object thrown up into the air has a constant acceleration due to gravity acting on it. However, when it reaches its maximum height, its velocity is zero.

(b) it is impossible; acceleration implies an increase or decrease in speed, and uniform speed implies that the speed does not change over time

(c) It is possible; for an object accelerating in a circular trajectory, the acceleration is perpendicular to the direction followed by the object.

10. An artificial satellite is moving in a circular orbit of radius 42250 km. Calculate its speed if it takes 24 hours to revolve around the earth.

Solution

Given, radius of the orbit = 42250 km

Therefore, circumference of the orbit = 2*π*42250km = 265571.42 km

Time taken for the orbit = 24 hours

Therefore, speed of the satellite = 11065.4 $km.h^{-1}$

The satellite orbits the Earth at a speed of 11065.4 kilometers per hour.