Exercise 10.2 Page No: 157

1.

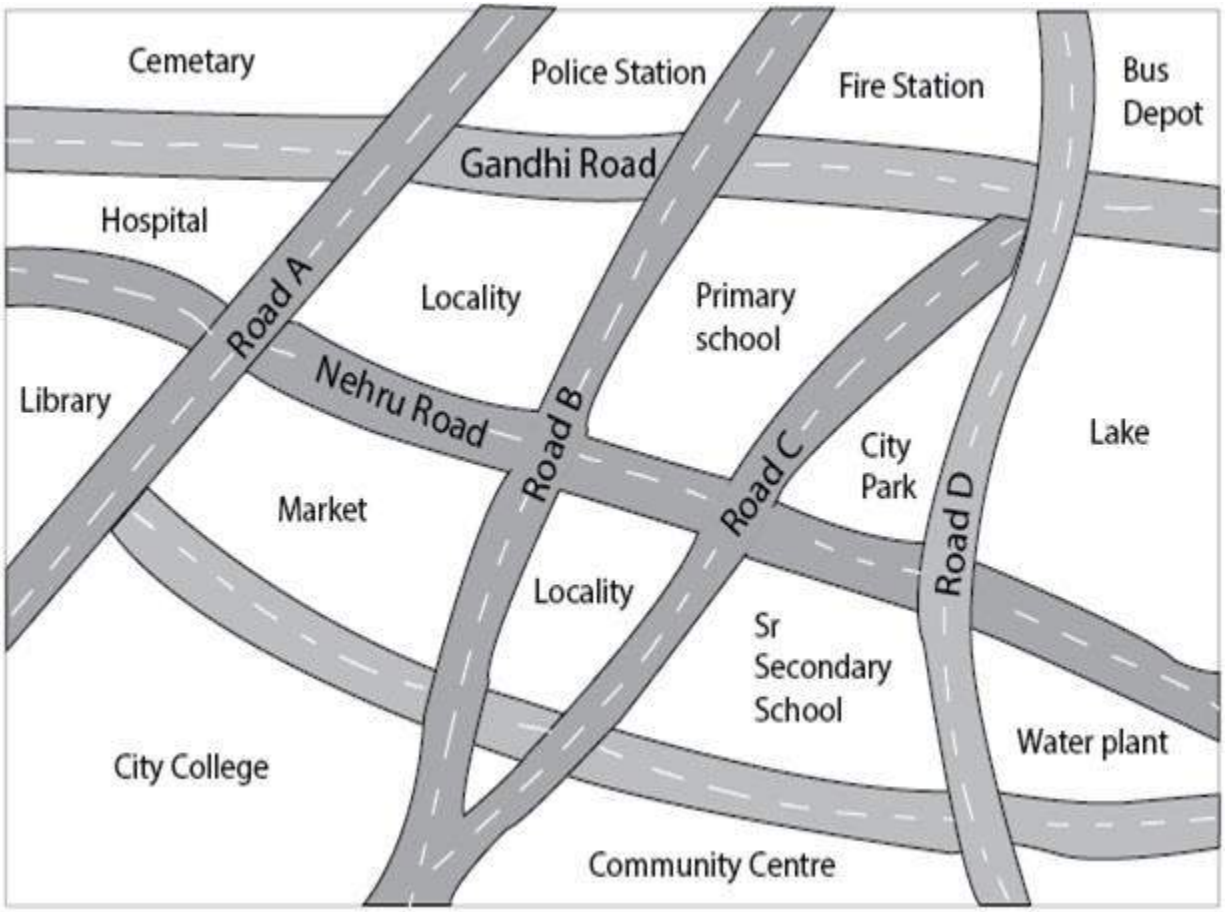

Look at the given map of a city.

Answer the following:

(a) Colour the map as follows : Blue-water, red-fire station , orange-library, yellow - schools, Green – Park , Pink - College, Purple – Hospital , Brown-Cemetery.
(b) Mark a green 'X' at the intersection of Road C and Nehru Road, Green 'Y' at the intersection of Gandhi Road and Road A.
(c) In red, draw a short street route from library to the bus depot.
(d) Which is the further east, the city park or the market?
(e) Which is further south, the primary School or the Sr. Secondary School?

Solution:

(a)

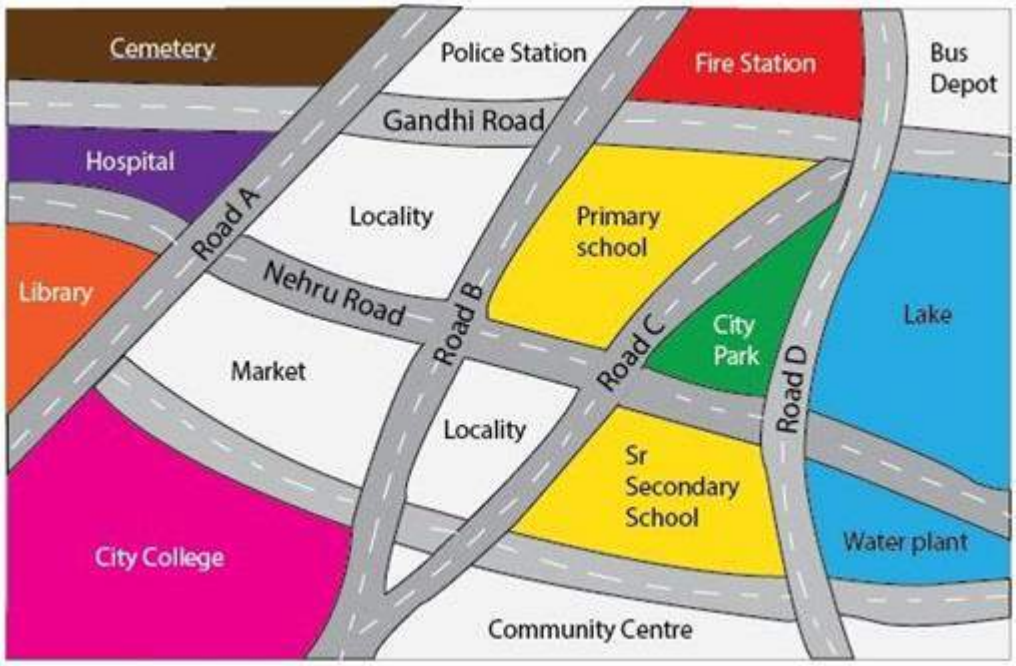
Cemetery
Police Station
Fire Station
Bus Depot
Gandhi Road
Hospital
Road A
Locality
Primary school
Library
Nehru Road
Road B
Road C
City Park
Lake
Market
Road D
Locality
Sr Secondary School
Water plant
City College
Community Centre

(b)

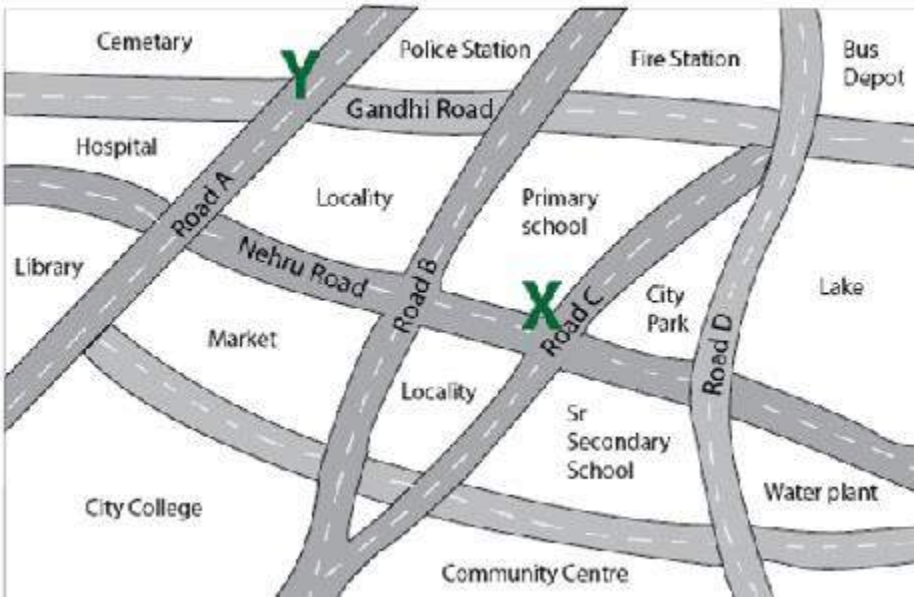
Cemetary
Y
Police Station
Fire Station
Bus Depot
Gandhi Road
Hospital
Road A
Locality
Primary school
Library
Nehru Road
Road B
X
Road C
City Park
Lake
Market
Road D
Locality
Sr Secondary School
Water plant
City College
Community Centre

(c)

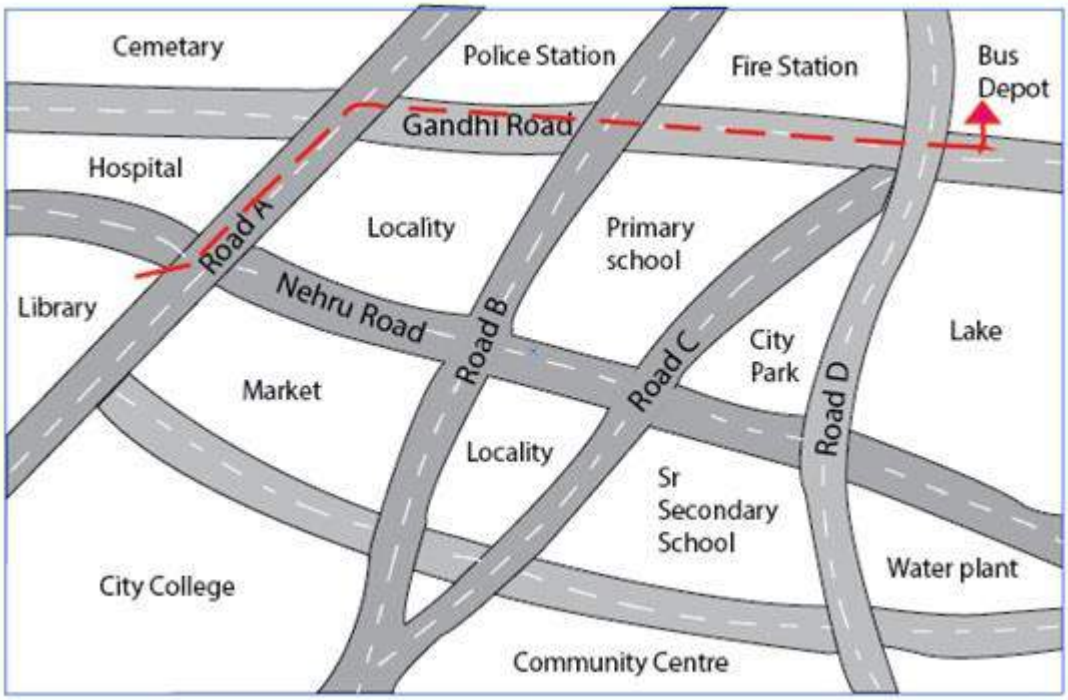

d) City Park

e) Sr. Secondary School

2. Draw a map of your class room using proper scale and symbols for different objects.

Solution:

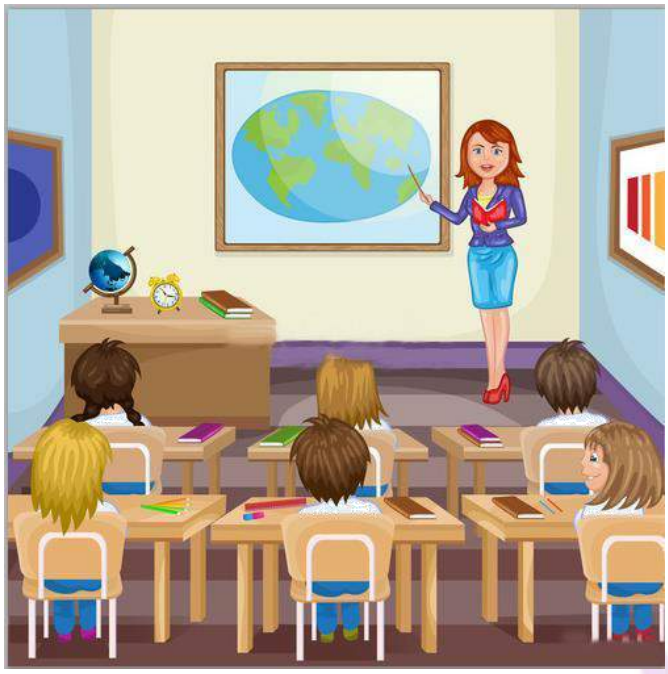

Can be anything. For your reference we have shared one classroom picture:

3. Draw a map of your school compound using proper scale and symbols for various features like playground, main building garden etc.

Solution: Do it yourself

4. Draw a map giving instructions to your friends so that she reaches your house without any difficulty.

Solution: Do it yourself