Question Paper Code 57/4/1

SECTION – A

(Q. Nos. 1 - 5 are of one mark each)

1. State from where do the signals for parturition originate in human females.

Ans Fully developed foetus , the placenta = ½+½

[1 Mark]

2. Name the pattern of inheritance where F_1 phenotype

(a) resembles only one of the two parents.

(b) does not resemble either of the two parents and is in between the two.

Ans a) (Complete) dominance / Mendelian inheritance

b) Incomplete dominance = ½+½

[1 Mark]

3. According to the Hardy-Weinberg principle, the allele frequency of a population remains constant. How do you interpret the change of frequency of alleles in a population ?

Ans i) Resulting in evolution /Speciation / original drifted population becomes founders

[1 Mark]

OR

***Coelacanth* was caught in South Africa. State the significance of discovery of *Coelacanth* in the evolutionary history of vertebrates.**

Evolved as first amphibian (lived on both land and water) / ancestor of modern day frogs and salamanders [1 Mark]

4. State the functions of mast cells in allergy response.

Ans Release of chemicals like histamine, serotonin = ½+½

[1 Mark]

OR

State the function of interpherons.

Ans Protects the non infected cells from viral infection(in the body) [1 Mark]

5. What is the cell that receives a recombinant gene called ?

Ans (Competent) host cell / recipient cell [1 Mark]

SECTION B

(Q. Nos. 6 - 12 are of two marks each)

6. Name a disorder a human suffers from as a result of monosomy of the sex chromosome. Give the karyotype and write the symptoms.

Ans Turner's Syndrome **,** 45 with XO/ 44+ XO = ½+½

female sterility/ rudimentary ovaries/ absence of secondary sexual characters (any two) = ½+½

[2 Marks]

7.

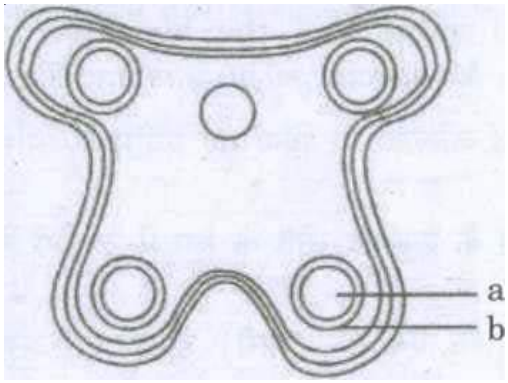

In the T.S. of a mature anther given below, identify "a" and "b" and mention their functions.

Ans a- Sporogenous tissue **/** Microspore mother cells / Pollen Mother cells =½

give rise to microspores or pollen grains = ½

b-Tapetum = ½

provides nourishment to developing pollen grains. = ½

[2 Marks]

OR

What is cleistogamy ? Write one advantage and one disadvantage of it, to the plant.

Ans Pollination occurring in closed flowers =1

Advantage : Ensures self pollination **/** Assured seed set formation in absence of pollinators = ½

Disadvantage :does not allow cross pollination / genetic variation /can cause inbreeding depression = ½

[2 Marks]

8. State the role of thymus as a lymphoid organ. Name the cells that are released from it and mention their function.

Ans Differentiates immature lymphocytes into antigen sensitive lymphocytes/ development and maturation of lymphocytes =1
T-lymphocytes, provide cell mediated immunity / stimulate B-cells to produce antibodies. = ½+½

[2 Marks]

9. "Artificial insemination helps overcome several problems of normal mating in cattle". Do you agree ? Support your answer with any three reasons.

Ans Yes =½

desirable mating can be carried **,** semen can be used immediately **,** can be frozen for later use, can be transported in frozen form where female is housed **(Any Three reasons)** =½×3

[2 Marks]

10. Name and explain the interaction that is seen between clownfish and sea anemones.

Ans Commensalism = 1

Clown fish gets protection from predators which stay away from stinging tentacles of sea anemone**,** sea anemone is neither harmed nor benefitted. =½+½

[2 Marks]

11. Write the relationship between productivity, gross primary productivity, net primary productivity and secondary productivity.

Ans The rate of production of biomass is **productivity ,** whereas rate of formation of organic matter during photosynthesis is **Gross primary productivity ,** Gross primary productivity minus respiratory losses(NPP=GPP-R) is **net primary productivity,** formation of new organic matter by consumers is **secondary productivity.** =½×4

[2 Marks]

12. Justify the need for signing of 'Montreal Protocol' by the participating nations in 1987.

Ans Control the emission of ozone depleting substances (which results in thinning of ozone layer) **,** which allows the UV rays to penetrate the earths surface / causing deleterious effects (cataract / skin cancer / ageing of skin.) 1+1

[2 Marks]

OR

Write the effective remedy found by Ahmed Khan of Bengaluru for the efficient use of the

plastic waste generated by big cities.

Ans He used plastic waste to produce polyblend , polybend mixed with bitumen , enhanced the water repellant properties of bitumen , (laid on the roads) to increase the roadlife.=½×4

[2 Marks]

SECTION C

(Q. Nos. 13 - 24 are of three marks each)

13. Emasculation and bagging are the two important steps carried during artificial hybridisation to obtain superior varieties of desired plants. Explain giving reasons, in which types of flowers and at what stages are the two processes carried out.

Ans Emasculation is carried out only in bisexual flowers , bagging is done in unisexual female flower as well as bisexual flowers , emasculation is done before the anther dehisces / matures , bagging is done before the stigma becomes receptive , it is done to prevent contamination of stigma with unwanted pollen , to allow the pollination to occur with desired pollens. =½×6

[3 Marks]

OR

State what is apomixis. Write its significance. How can it be commercially used ?

Ans It is a special mechanism of asexual reproduction that mimics sexual reproduction (to produce seeds without fertilization) , there is no segregation of characters in the progeny , farmers can develop apomicts of hybrids and use them year after year to cut the cost. 1+1+1=3

[3 Marks]

14. (a) Draw a sectional view of human ovary. Label the following parts :

(i) Primary follicle

(ii) Secondary oocyte

(iii) Graafian follicle

(iv) Corpus luteum

(b) Name the hormones influencing follicular development of corpus luteum.

Ans

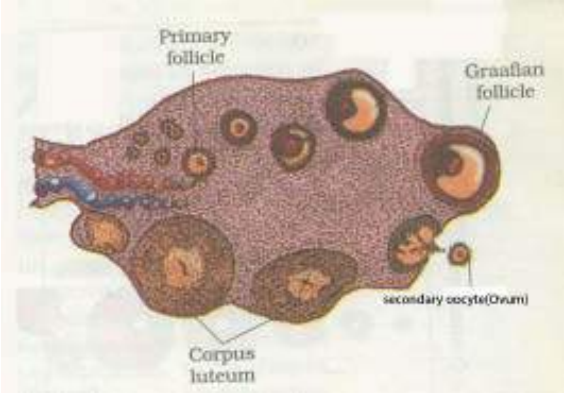

=½×4

Ans LH / Luteinising hormone & FSH /Follicle stimulating hormone ½+½

[3 Marks]

OR

(a) Draw an L.S. of pistil showing pollen tube entering into the embryo sac. Label the following :

(i) Nucellus

(ii) Antipodals

(iii) Synergids

(iv) Micropyle

(b) Write the functions of the following :

(i) Synergids

(ii) Micropyle

Ans (a)

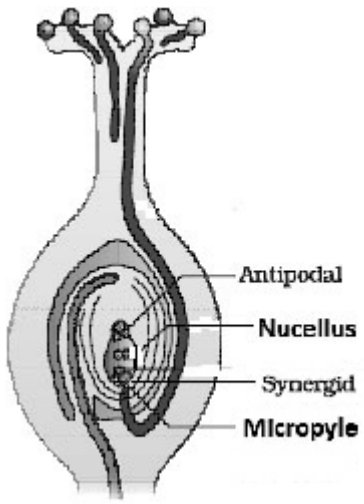

=½×4

(b) (i) Synergids have Filiform apparatus which guides the entry of pollen tube to the embryo sac =½

(ii) Micropyle allows the entry of pollen tube to embryo sacs.= ½

[2+1=3 Marks]

15

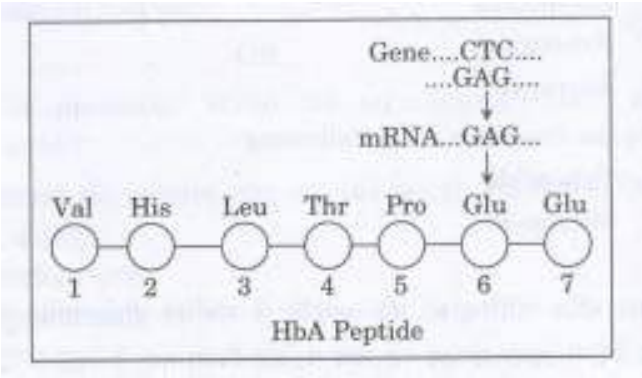

Given below is the representation of a relevant part of amino acid composition of the β -chain of haemoglobin, related to the shape of human red blood cells.

(a) Is this representation of the sequence of amino acids indicating a normal human or a sufferer from a certain blood related genetic disease ? Give reason in Support of your answer.

(b) Why is the disease referred to as a Mendelian disorder ? Explain.

Ans (a) Normal human , because at 6th position of the chain Glutamic Acid is present. =1+1

(b) Alteration / mutation occurs in a single gene , at 6th position Valine replaces Glutamic acid.=½+½

[2+1=3 Marks]

OR

Name the kind of diseases/disorders and any two symptoms that are likely to occur in humans if

(a) Mutation in the gene that codes for an enzyme phenylalanine hydroxylase occurs.

(b) The karyotype is XXY.

Ans (a) Phenylketonuria = ½

Accumulation of phenyl pyruvic acid in brain results in mental retardation /

phenyl pyruvic acid is excreted through urine / skin pigmentation / reduction in hair (any two) ½+½

(b) Klinefelter's Syndrome = ½,

Deveopment of breast in male / Gynaecomastia , Individuals are sterile ½+½

[1½+1½=3 Marks]

16. Name the technique and the property of plant cells that can help to grow somaclones of certain desired variety of apple. Explain how somaclones of apple can be obtained in the lab so as to get the desired variety on a large scale.

Ans Tissue Culture /Micropropagation , = ½

Totipotency = ½

Explants of apple plant (any small part) ,taken grown in a test tube under sterile conditions , in (special) nutrient media (Containing sucrose , inorganic salts , amino acids and vitamins) , with growth regulators =½×4

[3 Marks]

17.

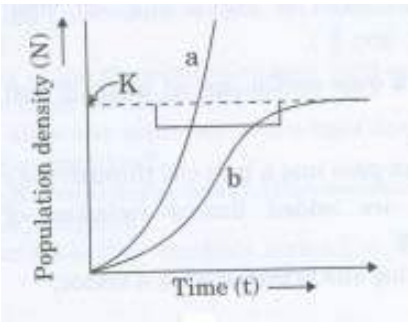

Study the graph given below and answer the questions that follow :

(i) The curve 'b' is described by the following equation :

$$\frac{dN}{dt} = rN\left(\frac{K-N}{K}\right)$$

What does 'K' stand for in this equation ? Mention its significance.

(ii) Which one of the two curves is considered a more realistic one for most of the animal populations ?

(iii) Which curve would depict the population of a species of deer if there are no predators in the habitat ? Why is it so ?

Ans i) K- Carrying capacity = ½

Any habitat having enough resources can support a maximum number of organisms, = 1

ii) Curve 'b' = ½

iii) Curve 'a', deer population will reach enormous numbers. = ½+½

[1½+½+1=3 Marks]

18. "A very small sample of tissue or even a drop of blood can help determine paternity." Provide a scientific explanation to substantiate how it is possible.

Ans DNA from all cells of an organism show the same degree of polymorphism, which is inheritable, thus DNA finger printing of the given sample can be useful for determining paternity. =1+1+1

[3 Marks]

19. Explain the phenomena of dominance, multiple allelism and co-dominance taking human ABO blood group as an example.

Ans Dominance -In A-blood group, I^A is dominant over 'i' /B-blood group, I^B is dominant over 'i' = ½+½

Multiple allelism - Human blood groups are controlled by the gene ***I*** **,** which has three alleles I^A I^B and ***'i'*** (showing multiple allelism) = ½+½

Co-dominance -In Blood group AB , both alleles I^A ***and*** I^B express themselves.
= ½+½

[3 Marks]

20. Name the genus to which baculoviruses belong. Describe their role in the integrated pest management programmes.

Ans Nucleopolyhedrovirus = 1

They are species specific, have narrow spectrum insecticidal application, no negative effect on non target insects or organisms **,** desirable when beneficial insects are conserved / when used in ecologically sensitive area. = ½×4

[3 Marks]

21. Give reasons why :

(a) DNA cannot pass into a host cell through the cell membrane.

(b) Proteases are added during isolation of DNA for genetic engineering.

(c) Single cloning site is preferred in a vector.

Ans (a) DNA is a hydrophilic molecule (cell membrane is hydrophobic) =1

(b) proteases are added to remove the proteins =1

(c) presence of more than one recognition site will generate several fragments which will complicate the gene cloning. = 1

[1+1+1=3 Marks]

22. State the medicinal value and the bioactive molecules produced by *Penicillium notatum, Monascus perpureus* and *Trichoderma polysporum.*

Ans *Penicillium notatum:* Penicillin , effective antibiotic =½+½

*Monascus purpureus:*Statins , blood cholesterol lowering agents. =½+½

Trichoderma polysporum: Cyclosporin A , immunosuppressive agent =½+½

[3 Marks]

23. Describe the roles of (a) high temperature, (b) primers, and (c) bacterium *Thermus aquaticus* in carrying the process of polymerase chain reaction.

Ans (a) High temperature- denaturation of double stranded DNA. = 1

(b) Primers -Initiates the process of polymerization =1

(c) Bacterium *Thermus aquaticus*- source of thermo stable DNA polymerase /Taq polymerase which remain active during the high temperature =½+½

[3 Marks]

OR

How does β -galactosidase coding sequence act as a selectable marker ?

Why is it a preferred selectable marker to antibiotic resistance genes ? Explain.

Ans When a recombinant DNA is inserted within the coding sequence of the enzyme β -galactosidase, it results into insertional inactivation / inactivation of the enzyme formation , the presence of chromogenic substrate gives blue coloured colonies if plasmid does not have an insert (non recombinant) , in the presence of insert no colour is produced (recombinant) . =½×4

selection of recombinant due to inactivation of antibiotic is a cumbersome procedure ,because it requires simultaneous plating having different antibiotics . =½×2

[3 Marks]

24. Answer the following questions ' based on Meselson and Stahl's experiment on *E. coli* :

(a) Write the name of the chemical substance used as the only source of nitrogen in the

experiment.

(b) Why did they allow the synthesis of the light and the heavy DNA molecules in the organism ?

(c) How did they distinguish the heavy DNA molecules from the light DNA molecules ? Explain.

(d) Write the conclusion the scientists arrived at, at the end of the experiment.

Ans a) NH_4Cl = ½

b) To distingish between the hybrid / newly synthesized and the parent DNA = 1

c) the heavy and the light DNA molecules formed different bands on centrifugation in a cesium chloride density gradient. = 1

c) DNA replication is semi conservative = ½

[3 Marks]

SECTION D

(Q. Nos. 25 - 27 are of five marks each)

25. Describe the process of megasporogenesis upto fully developed embryo sac formation in an angiosperm.

Ans A single large cell of nucellus with dense cytoplasm and prominent nucleus differentiated as megaspore mother cell (MMC) **,** in the micropylar region**,** the megaspore mother cell undergoes meiosis to form 4 megaspores**,** 3 cells degenerates and one is functional**,** functional megaspore undergoes three successive mitotic divisions **,** to develop 8 nuleated (7 celled) embryo sac**,** with 3 antipodals, one egg cell (female gamete) **,** 2 synergids **,** two polar nuclei =½×10

//

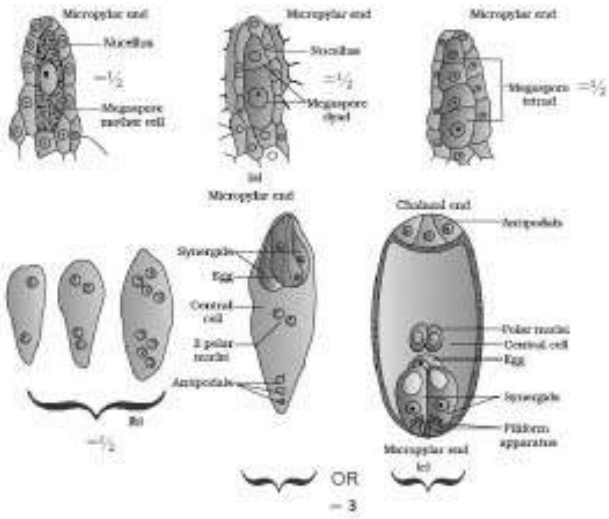

In lieu of above explanation the following diagram can be considered

[5 Marks]

OR

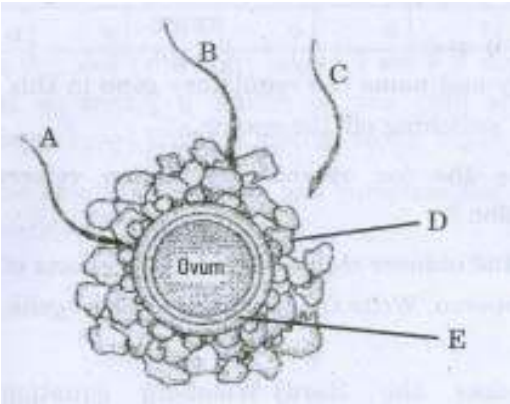

Given below is the diagram of a human ovum surrounded by a few sperms. Study the diagram and answer the following questions :

(a) Which one of the sperms would reach the ovum earlier ?

(b) Identify 'D' and 'E'. Mention the role of E

(c) Mention what helps the entry of sperm into the ovum and write the changes occurring in the ovum during the process.

(d) Name the specific region in the female reproductive system where the event represented in the diagram takes place.

Ans a) Sperm 'A' = ½

b) D= Cells of corona radiata = ½

E= zona pellucida , undergoes changes (when comes in contact with sperm) and ensures that only one sperm can fertilize the ovum = ½ + ½

c) the secretion of acrosome (enzymes) helps the entry of sperm into the ovum , induces the completion of meiotic division of secondary oocyte = 1+1

d) Ampulla /ampullary - isthmic junction of the fallopian tube = 1

[5 Marks]

26. Study the schematic representation of the genes involved in the *lac* operon given below and answer the questions that follow :

p	*i*	*p*	*o*	*z*	*y*	*a*

(a) Identify and name the regulatory gene in this operon. Explain its role in 'switching off the operon.

(b) Why is the *lac* operon's regulation referred to as negative regulation ?

(c) Name the inducer molecule and the products of the genes 'z' and 'y' of the operon. Write the functions of these gene products.

Ans a) 'i' gene, produces repressor that binds to the operator, prevents RNA polymerase from transcribing the operon = ½ +½ + ½

b) repressor binds to the operator, to switch off the operon = ½ +½

c) Lactose / Allolactose, z= β-galactosidase (β-gal) hydrolyses lactose / disaccharide into glucose and galactose, y = permease, increases the permeability of the cell to lactose / beta galactosides = ½ × 5

[5 Marks]

OR

(a) How does the Hardy-Wienberg equation explain genetic equilibrium ?

(b) Describe how this equilibrium is disturbed that may lead to founder effect.

Ans a) Allelic frequencies in a population are stable and remains constant from generation to generation / the sum total of all the allelic frequencies is one. =1

b) gene migration / gene flow / genetic drift / mutation / gene recombination / natural selection leads to disturbance in equilibrium, when changes in allelic frequencies occur many times in a population, leads to the formation of a new species, original drifted population becomes the founders and the effect is called founders effect = 1 × 4

[5 Marks]

27.

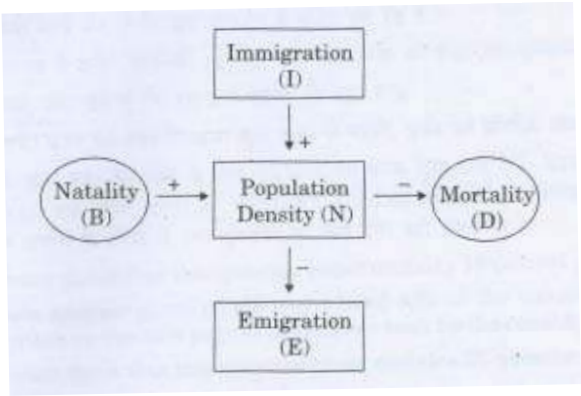

(a) Study the flow chart given below and complete the equation that follows by identifying 1, 2, 3 and 4.

$N_{t+1} = N_t + \{(1 + 2) - (3 + 4)\}$

(b) Mention the different ways by which the population density of different species can be measured.

Ans

a) 1- B (Natality) = ½

2- I (Immigration) = ½

3- D (Mortality) = ½

4- E- Emigration) = ½

b) i) percentage cover for trees with large canopy

ii) Number of fishes caught per trap

iii) Pug marks and feacal pellets for tiger census

iv) Biomass for laboratory culture of bacteria

v) Number for Siberian crane (any three)

1+1+1=3

//

Any other correct example (at least three)

[5 Marks]

OR

(a) The pyramid of energy is always upright.' Explain.

(b) Explain with the help of labelled diagrams, the difference between an upright pyramid of biomass and an inverted pyramid of biomass.

(a) As the energy always flows from a particular trophic level to the next trophic level, some energy is always lost as heat at each step = ½+½.

(b)

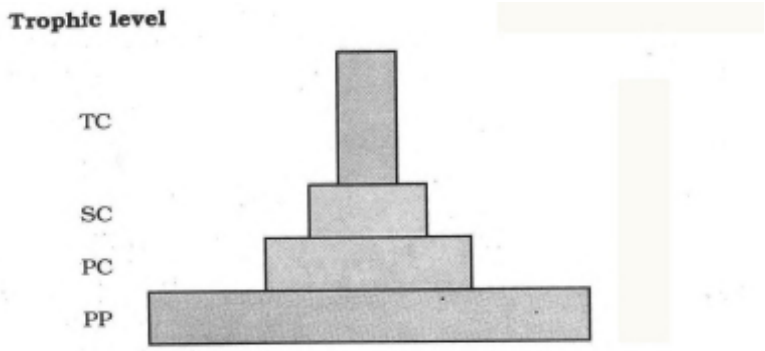

1

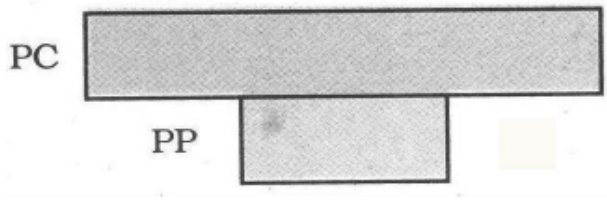

Pyramid of biomass shows a sharp decrease in biomass at higher trophic level in most of the ecosystem.

1

Inverted Pyramid of biomass in sea ecosystem

Upright pyramid of biomass	**Inverted pyramid of biomass**
Biomass of producer is more than the consumer of successive trophic level in most of the ecosystem	In a sea consumer i .e fish has more biomass than the producers i.e phytoplanktons.

1+1 =2

[5 Marks]