10 पैटर्न

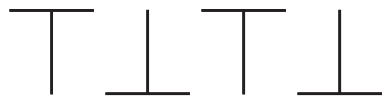

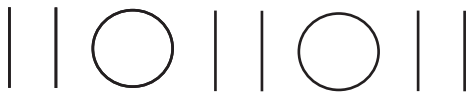

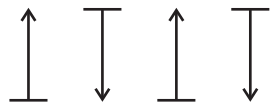

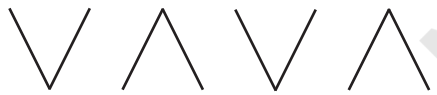

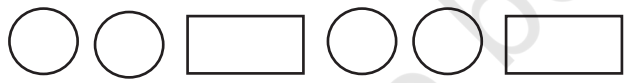

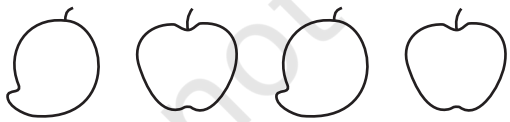

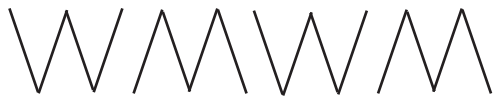

इसी क्रम में आगे बनाइए।

शिक्षकों के लिए

पैटर्न की समझ विकसित करने के लिए पृष्ठ संख्या 148 देखें।

© NCERT not to be republished

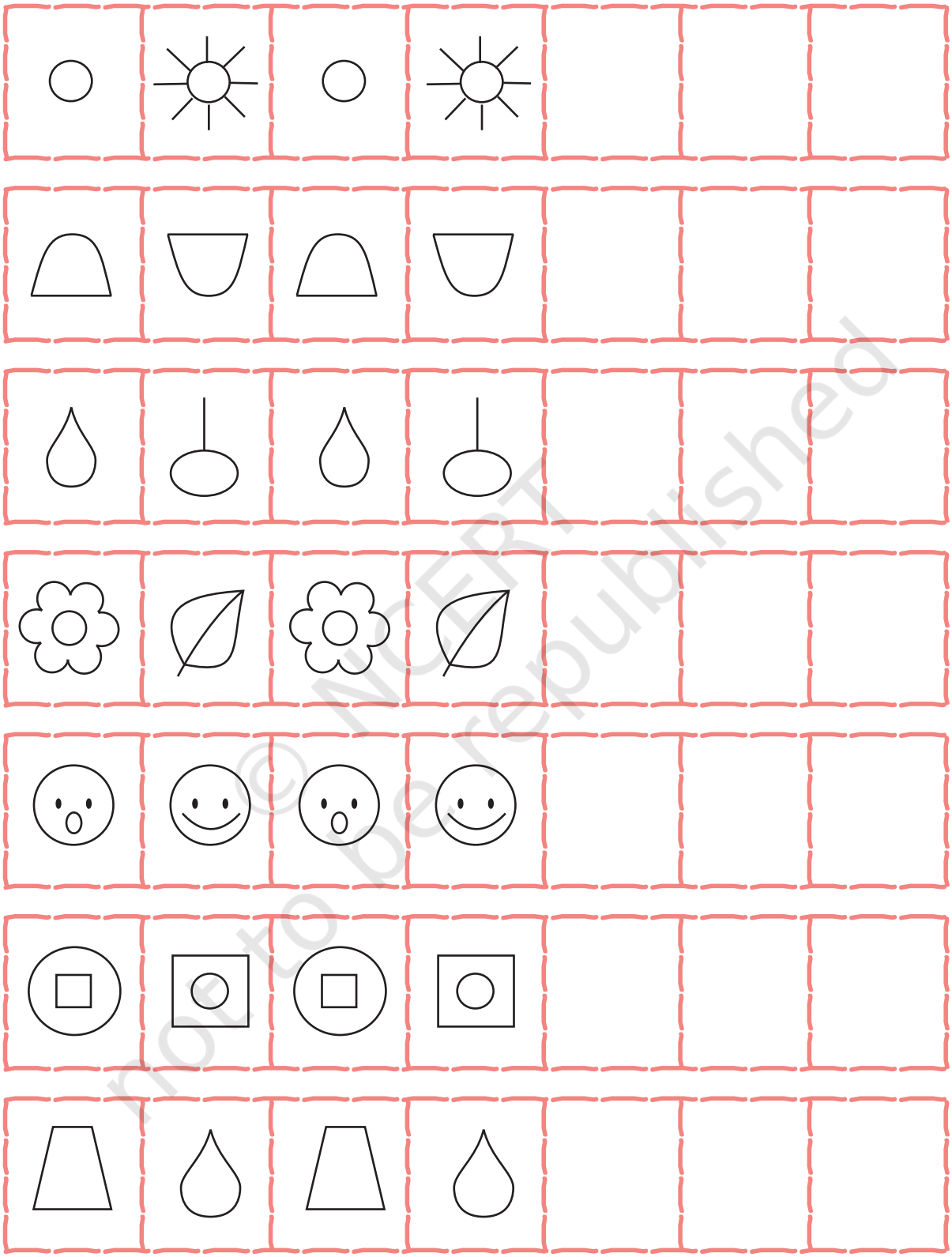

इसी क्रम में अगला क्या होगा?

© NCERT not to be republished

आकृतियों के पैटर्न

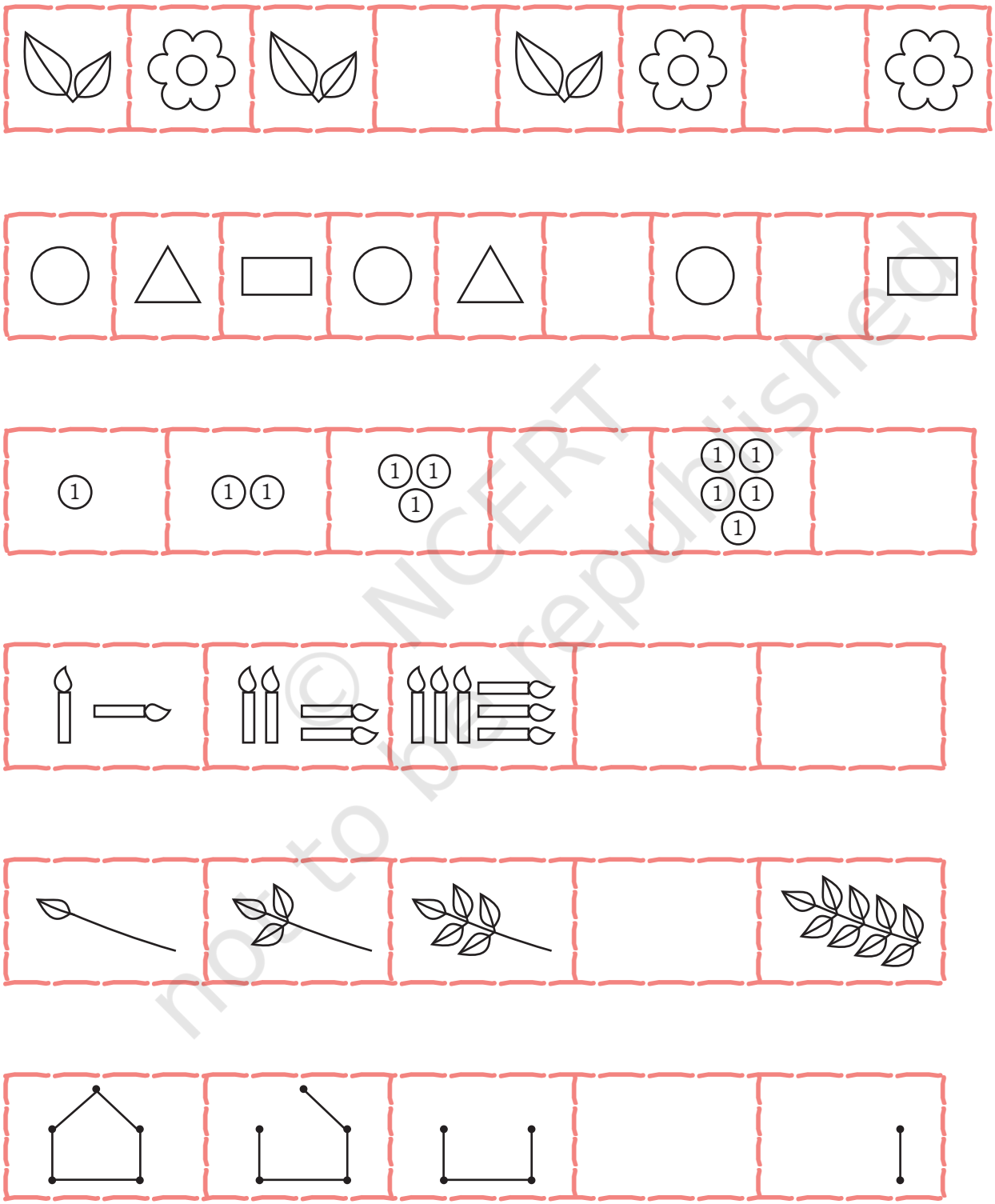

बाक्सों को क्रम में भरिए।

© NCERT not to be republished

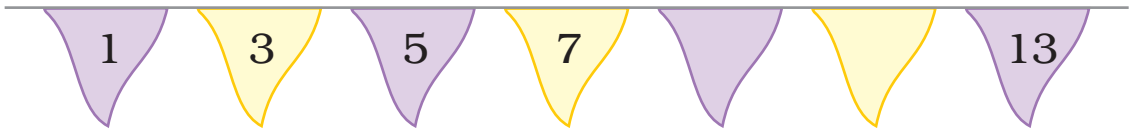

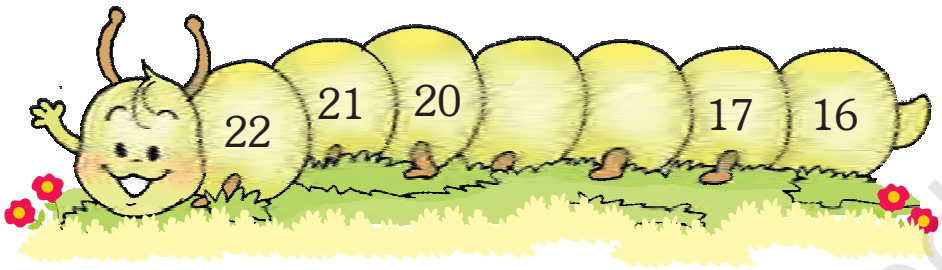

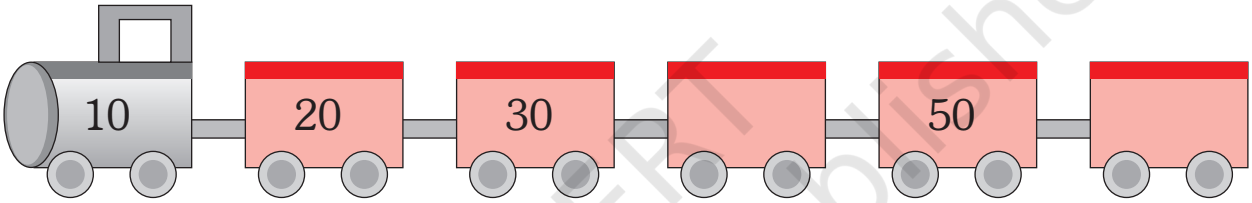

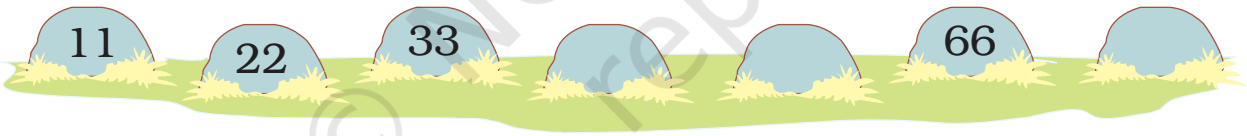

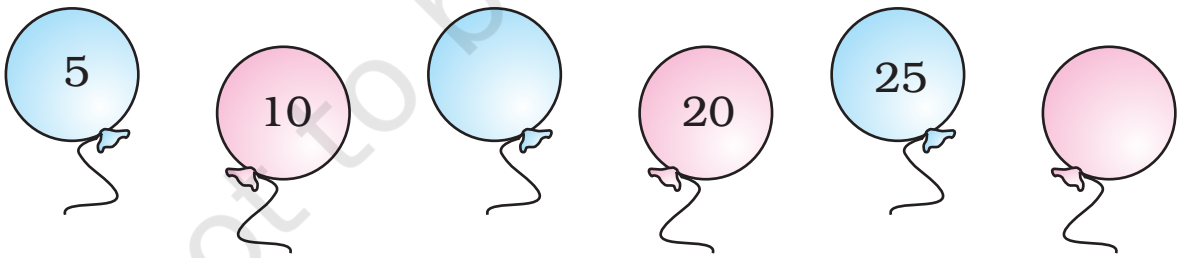

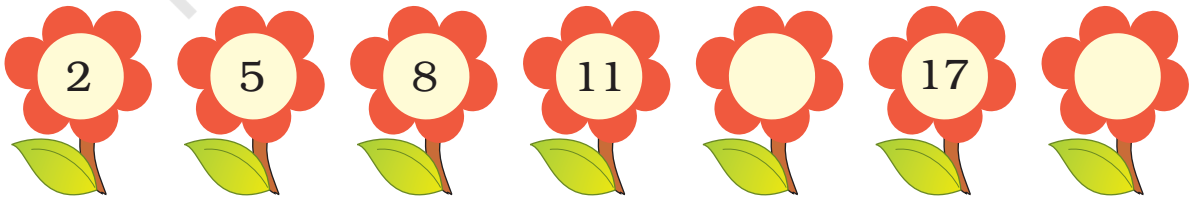

पैटर्न का अध्ययन कीजिए और छूटी हुई संख्याएँ भरिए।

© NCERT not to be republished

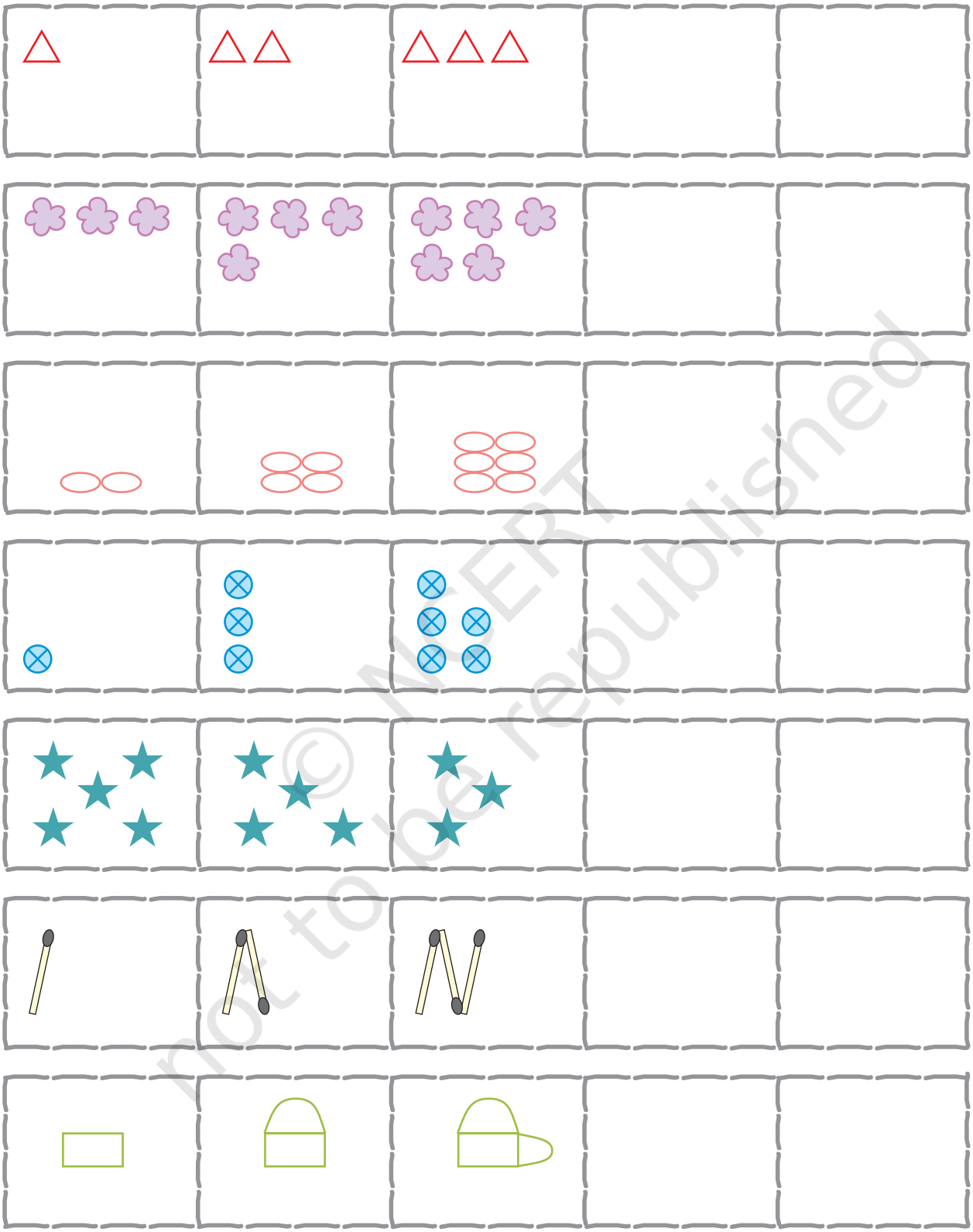

पैटर्न को पूरा कीजिए।

© NCERT not to be republished

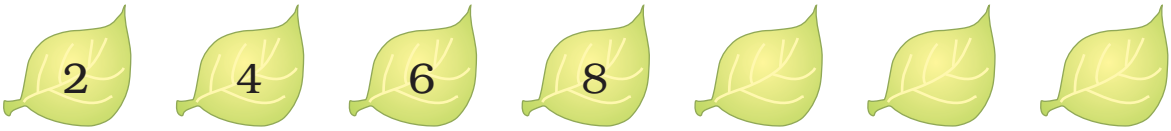

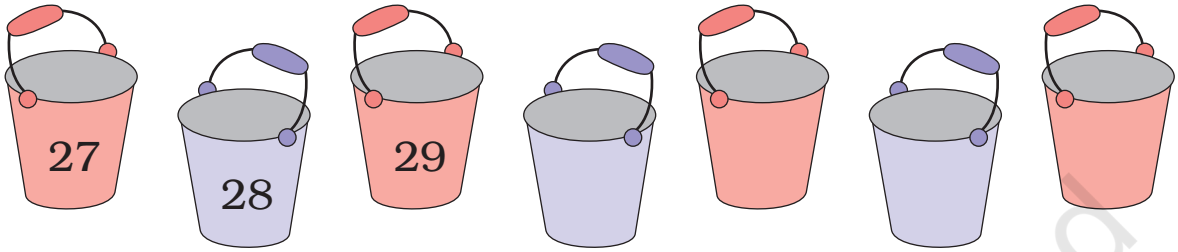

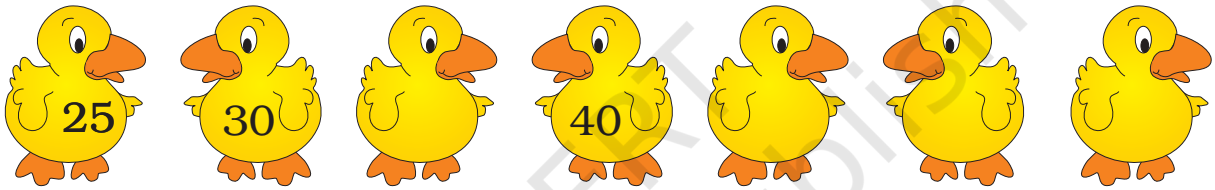

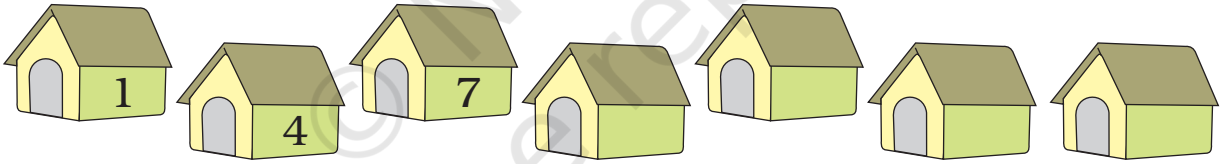

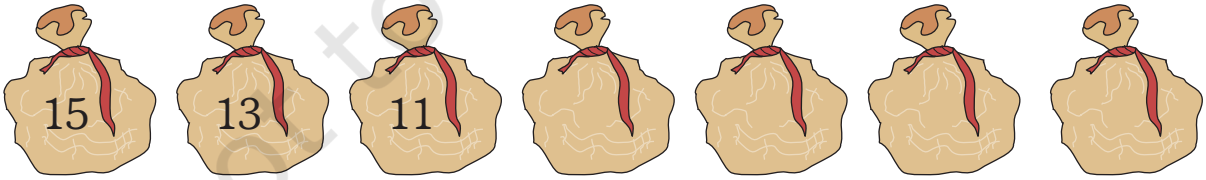

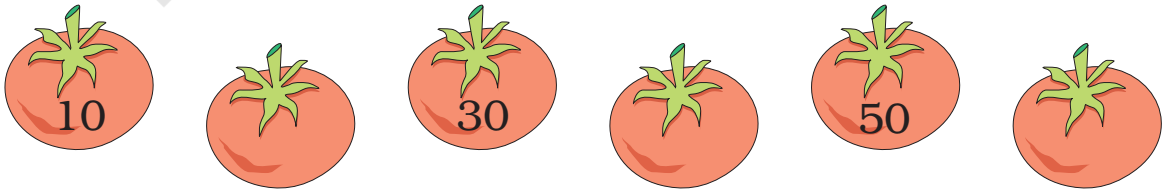

पैटर्न को पूरा कीजिए।

© NCERT not to be republished