BYJU'S The Learning App

HOW MANY 1 - 10

COUNTING NUMBERS WORKSHEETS

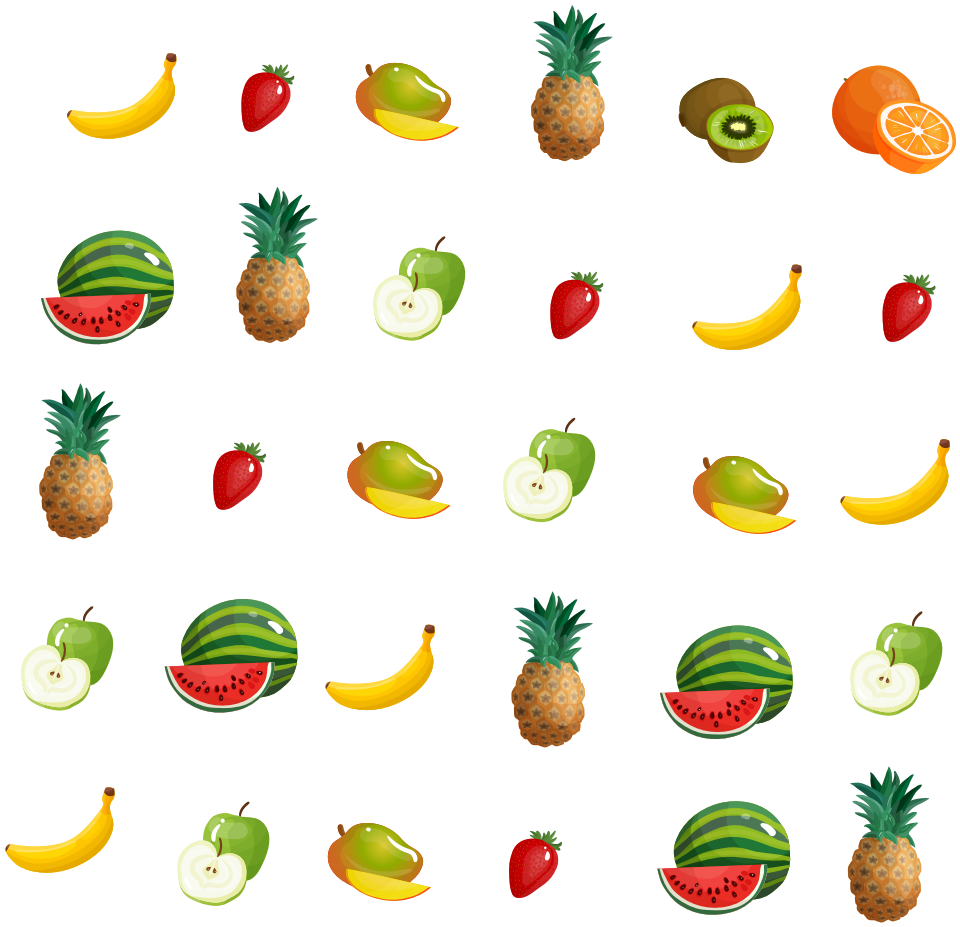

Count and write the right number in the boxes:

How many -

Apples		Mangos	
Strawberry		Pineapple	
Watermelon		Banana	

© Byjus.com

BYJU'S The Learning App

HOW MANY 1 - 10

COUNTING NUMBERS WORKSHEETS

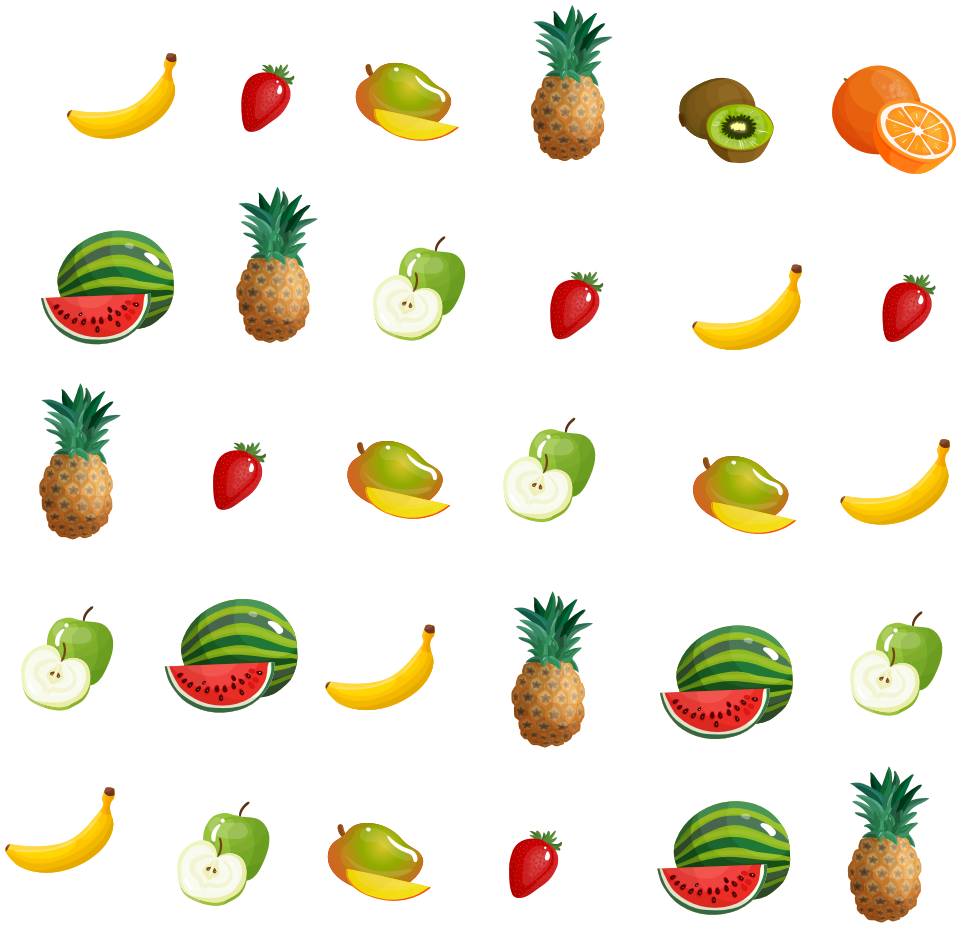

Count and write the right number in the boxes:

How many -

Apples	5	Mangos	4
Strawberry	5	Pineapple	5
Watermelon	4	Banana	5

© Byjus.com