DATA HANDLING

Question 1:

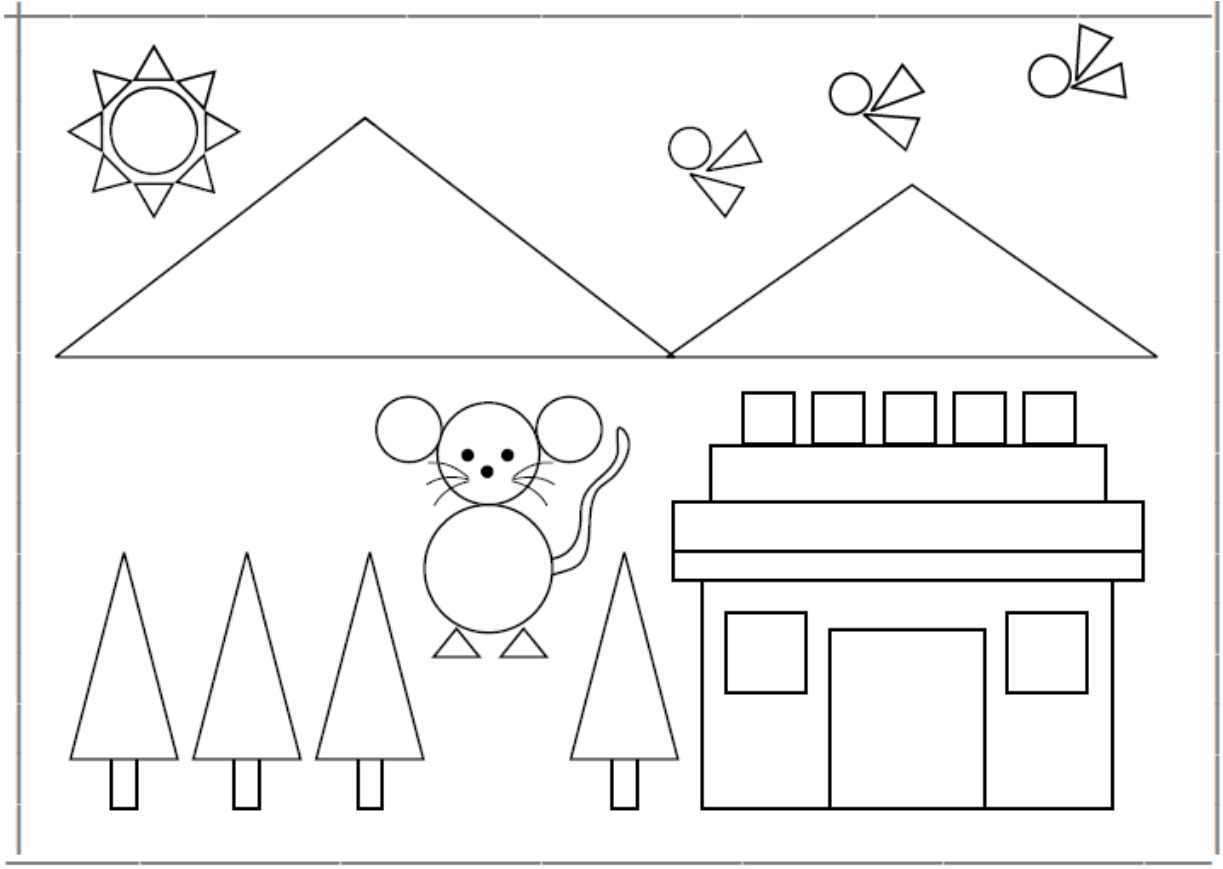

Count the shapes in the above picture.

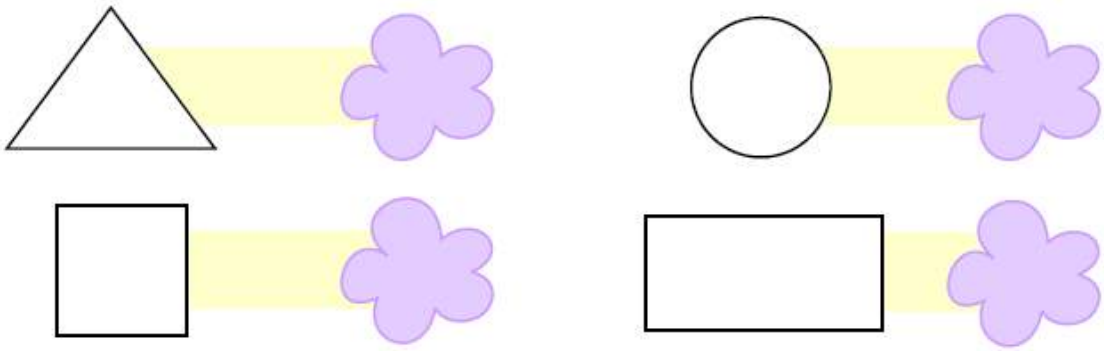

Answer:

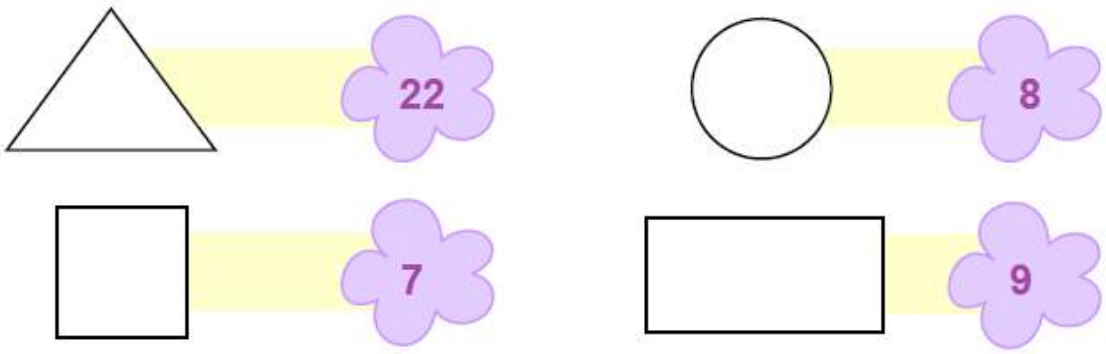

Question 2:
Name the shapes
(a) that occurs the most
(b) that occurs the least

Answer:
(a) Triangle occurs the most
(b) Square occurs the least

Question 3:

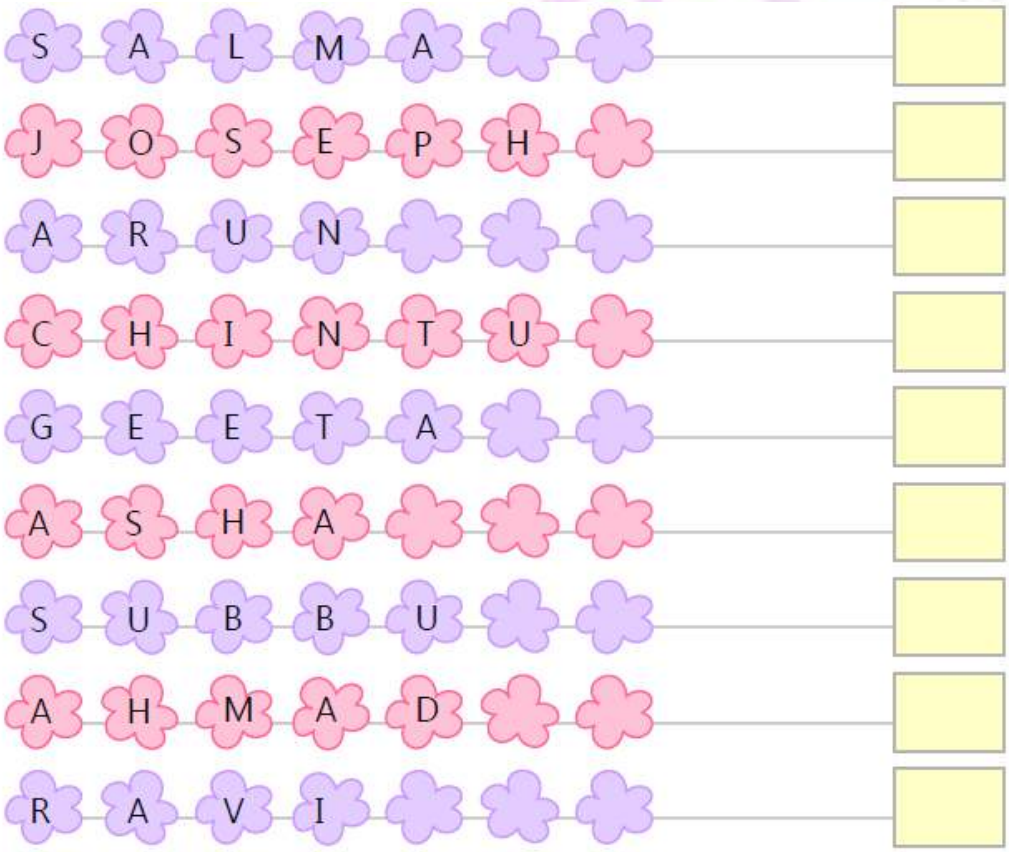

These children are friends. Count the number of letters in each name-word.

Answer:

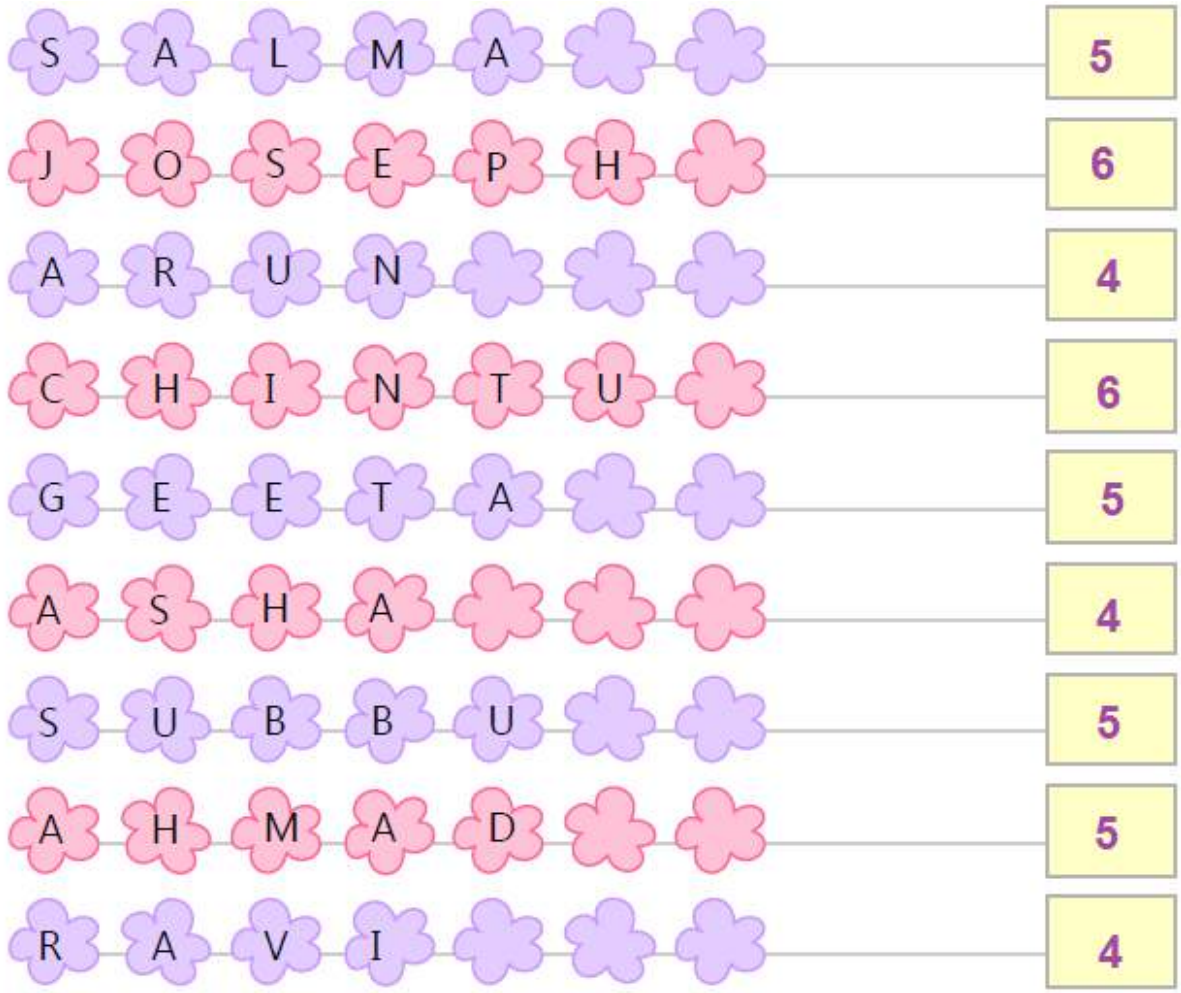

Question 4:
(a) How many names have four letters?
(b) How many names have five letters?
(c) How many names have six letters?

Answer:
(a) Names that have four letters: 3
(b) Names that have five letters: 4
(c) Names that have six letters: 2

Question 5:

How many times S comes in all the names taken together	
How many times A comes in all the names taken together	

Answer:

How many times S comes in all the names taken together	4
How many times A comes in all the names taken together	9