PAGE: 50

1.

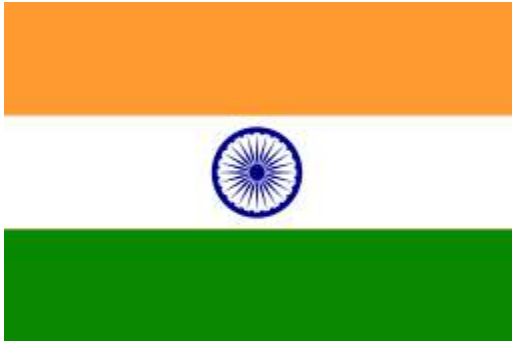

Draw a rectangle of length 9 cm and width 6 cm. Divide it into three equal parts and complete the flag.

The top one-third of our flag is saffron (or orange).
(i) What is the colour of the middle one-third of the flag?
Solution:-
The colour of the middle one-third of the flag is white.

(ii) Where will you draw the Ashoka chakra?
Solution:-
I will draw the Ashoka chakra in middle of white portion of the flag.

(iii)How much of the flag will you colour green?
Solution:-
(1/3)rd portion of the flag will coloured green.

(iv) Is the white colour now less than 1/3 of the flag? Why?
Solution:-
Yes, white colour is less than 1/3 of the flag. Because, Ashoka chakra present in the white portion.

2.

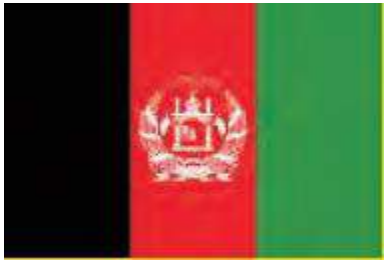

Now look at this flag. How much of it is black?

Solution:-
There are 3 portion, so (1/3)rd portion of the flag is contain black colour.

(i) The green part of the flag can be written as _____.
Solution:-
The green part of the flag can be written as one-third.

(ii) Is red less than one-third of the flag? Why?
Solution:-
Yes, red colour is less than 1/3 of the flag. Because, white emblem present in the red portion.

3.

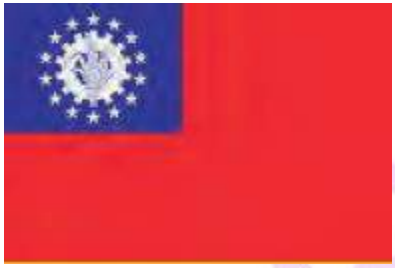

This is the flag of Myanmar, our neighbor.

(i) Is blue more than one-fourth of the flag or less?
Solution:-
Blue colour is less than one-fourth of flag.

(ii) Guess how much of the flag is red. Is it more than ½? Is it more than three-fourths?
Solution:-
It is more than half and also it is more than three-fourths also.

4. Practice time

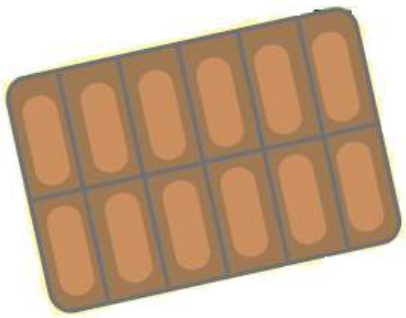

(A) Chocolate bar

Manju had a chocolate. She gave one-fourth of it to Raji, one-third to Sugatha and

one-sixth to Sheela. She ate the remaining part. How many pieces of chocolate did each get? Write here.

Solution:-

Manju had a chocolate.

Number of bites in the chocolate is 12.

She gave one-fourth of it to raji = ¼ × 12
= 3 bites

Sugatha got one-third of it = (1/3) × 12
= 4 bites

Sheela got one-sixth of it = (1/6) × 12
= 2 bites

(i) What part of the chocolate did Manju eat?

Solution:-

Part of the chocolate remains with manju = 12 – (3 + 4 + 2)
= 12 – 9
= 3 bites

Therefore, Manju eat 3 bites of chocolate.

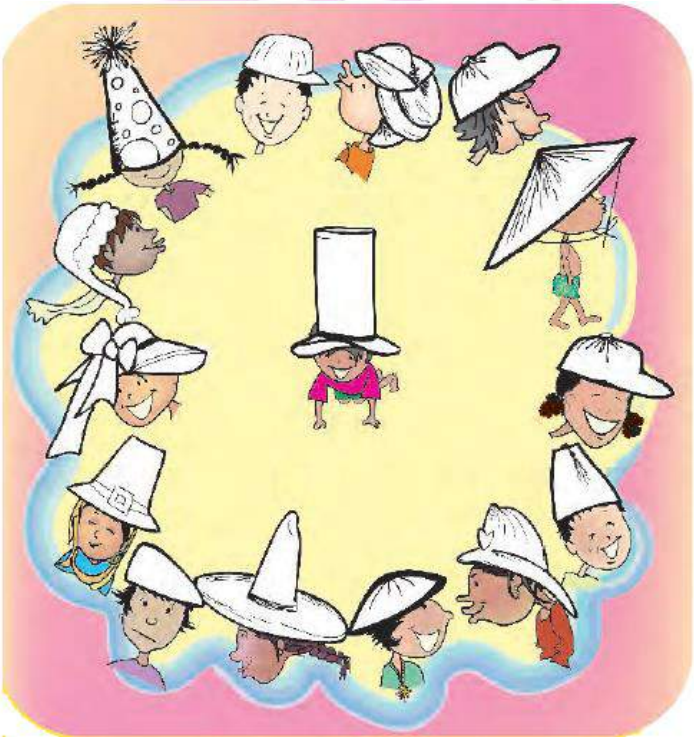

(B) Colour the hats

(i) Colour 1/3 of the hats red.

(ii) Colour three-fifth hats blue.
(iii) How many hats did you colour red?
(iv) How many hats did you colour blue?
(v) What part of the hats are not coloured?
Solution:-
The total number of hats in the given figure = 15
(i) Out of 15 colour 1/3 of the hats red = 1/3 × 15
= 5 hats

(ii) Out of 15 colour three-fifth hats blue = 3/5 × 15
= 3 × 3
= 9 hats

(iii) 5 hats are coloured red.

(iv) 9 hats are coloured blue.

(v) Number of hats coloured = 14
Total number of hats = 15
So, Number of hats not coloured = 15 – 14
= 1 hat
Therefore, $(1/15)^{th}$ part of the hats are not coloured.

PATTERNS IN PARTS PAGE: 57

1) Make different patterns by colouring some squares in the grids B, C, D. What part of the grid did you colour? What part of the grid remained white? Write.

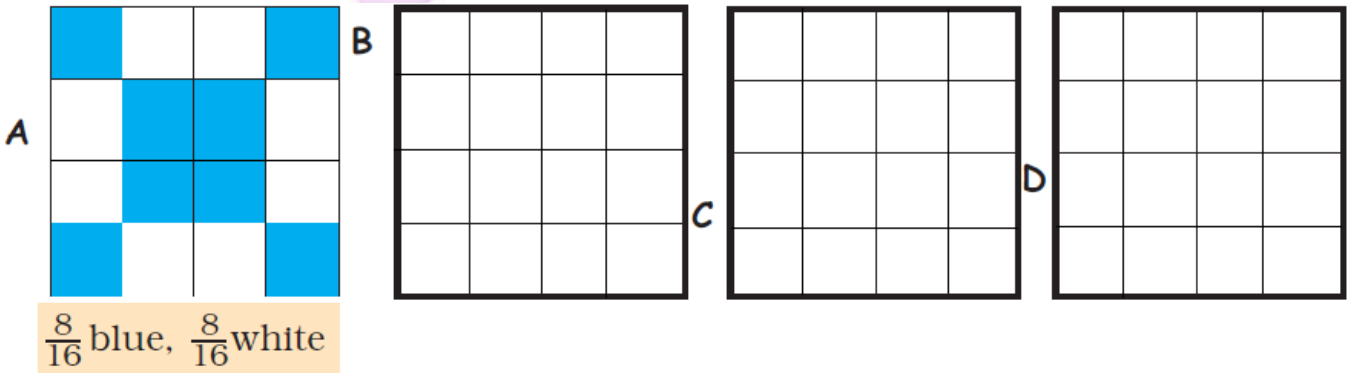

Solution:-

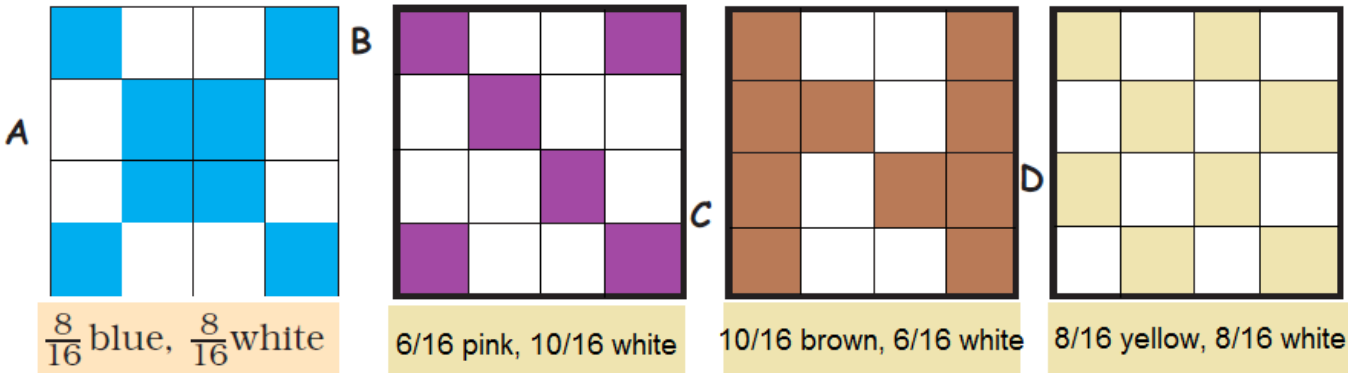

2) Look at grid A again. Is the grid coloured—

(a) ½ blue, ½ white? **(b) 2/4 blue, 2/4 white?**

(c) 3/8 blue, 5/8 white? **(d) 4/8 blue, 4/8 white?**

Mark (X) on the wrong answer.

Solution:-

(a) ½ blue, ½ white (b) 2/4 blue, 2/4 white

(c) 3/8 blue, 5/8 white (X) (d) 4/8 blue, 4/8 white

Because,

(a) ½ blue, ½ white = 8/16 = ½ … [divide both denominator and numerator by 8]

(b) 2/4 blue, 2/4 white = 8/16 = 2/8 … [divide both denominator and numerator by 4]

(d) 4/8 blue, 4/8 white = 8/16 = 4/8 … [divide both denominator and numerator by 2]

3) Draw grids of 16 squares and make patterns with

(a) 2/8 red, ½ yellow, ¼ green

(b) 3/16 blue, 5/16 red, ½ green

Solution:-

(a)

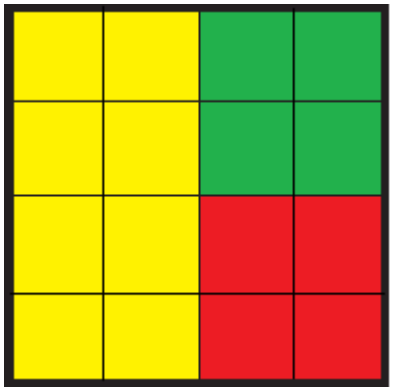

2/8 red, ½ yellow, ¼ green

Out of 16 squares 2/8 red = 2/8 × 16

= 2 × 2

= 4 red squares

Out of 16 squares ½ yellow = ½ × 16

= 1 × 8

= 8 yellow squares

Out of 16 squares ¼ green = ¼ × 16

= 1 × 4

= 4 green squares

(b)

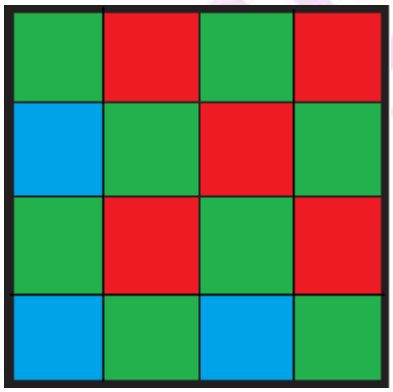

3/16 blue, 5/16 red, ½ green

Out of 16 squares 3/16 blue = 3/16 × 16
= 3 × 1
= 3 blue squares

Out of 16 squares 5/16 red = 5/16 × 16
= 5 × 1
= 5 red squares

Out of 16 squares ½ green = ½ × 16
= 1 × 8
= 8 green squares

RAMU'S VEGETABLE FIELD PAGE: 58

Ramu's vegetable field has 9 equal parts.

1.

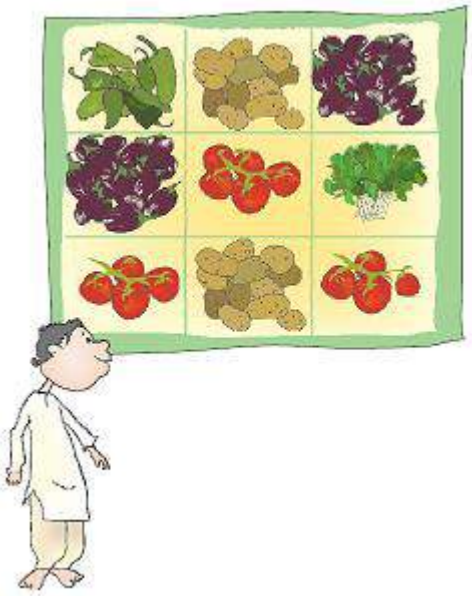

What vegetables does he grow?

Solution:-

Ramu grows chillis, potatoes, brinjals, tomatoes and spinach in his vegetable field.

i) Which vegetable grows in the biggest part of his field? What part?
Solution:-
He grows tomato in the biggest part of the field.
Out of 9 equal parts 3 of them contains tomato i.e. $(3/9)^{th}$ part of his field contains tomato.

ii) On what part of the field does he grow potatoes?
Solution:-
Out of 9 equal parts 2 of them contains potato.
So, $(2/9)^{th}$ part of his field contains potato.

iii) What part of the field is used to grow spinach? What part is used for brinjals?
Solution:-
Out of 9 equal parts only one part contains spinach.
So, $(1/9)^{th}$ part of his field contains spinach.

Out of 9 equal parts 2 parts contains brinjals.
So, $(2/9)^{th}$ part of his field contains brinjals.

2.

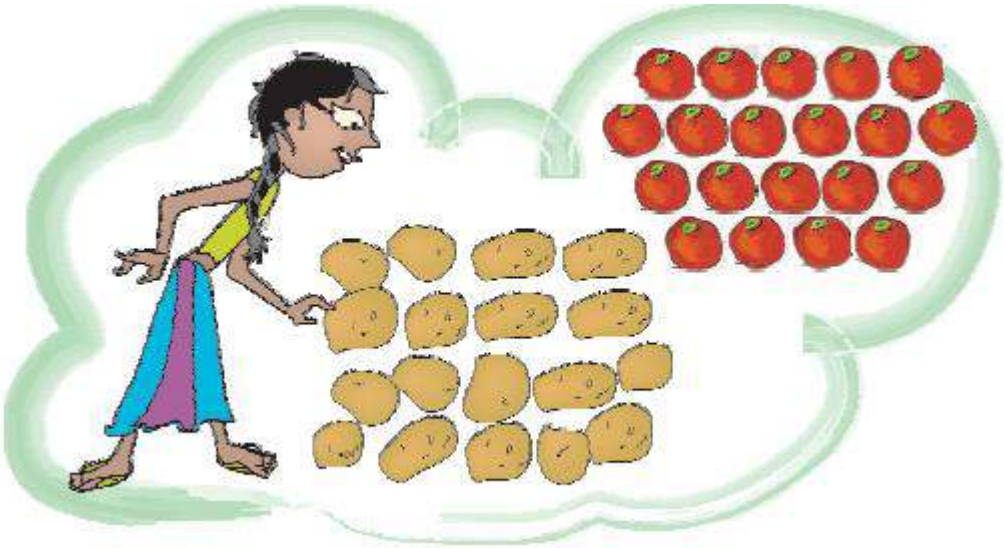

Ramu wanted to give these vegetables to his friends. He gave Aboobacker one-fifth of these tomatoes and 1/3 of the potatoes. Srija got 2/5 of the tomatoes and 3/6 of the potatoes. Nancy got the rest of these vegetables. Circle Aboobacker's share in blue. Circle Srija's share in yellow.

Solution:-

From the given figure,

Total number of potatoes = 18

Total number of tomatoes = 20

From the question,

Ramu wanted to give these vegetables to his friends.

Aboobacker got one-fifth of these tomatoes = (1/5) × 20
= 1 × 4
= 4

Aboobacker got 1/3 of the potatoes = (1/3) × 18
= 1 × 6
= 6

Srija got 2/5 of the tomatoes = (2/5) × 20
= 2 × 4
= 8

Srija got 3/6 of the potatoes = (3/6) × 18
= 3 × 3
= 9

Then,

Nancy got the rest of these vegetables.

Total number of vegetables including potatoes and tomatoes = 20 + 18
= 38

Number of vegetables got by Aboobacker and Srija = 4 + 6 + 8 + 9
= 27

So, Nancy got = 38 – 27

= 11 vegetables.

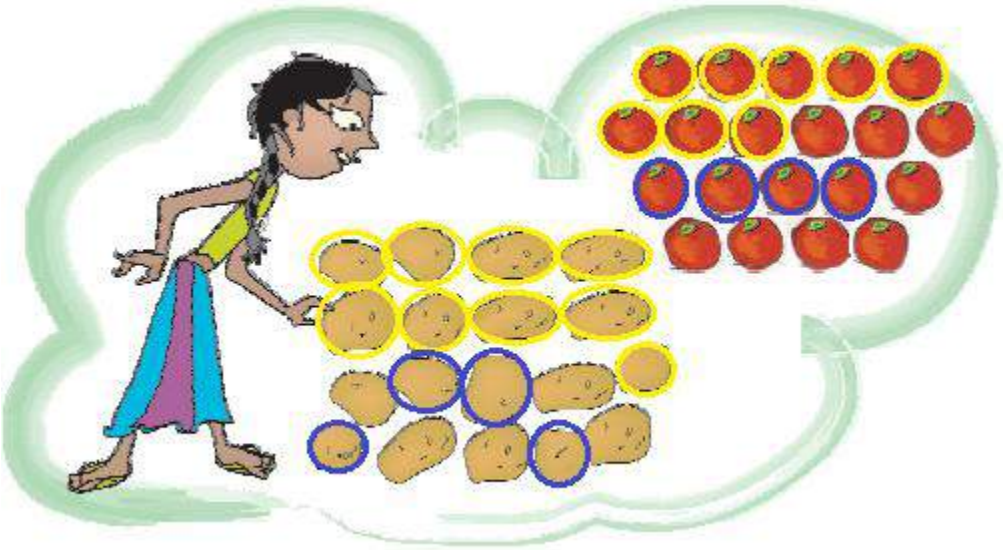

(i) How many potatoes and tomatoes did Nancy get?

Solution:-

From the above solution,

Total number of tomatoes = 20

Total number of potatoes = 18

Then,

Number of tomatoes got by Aboobacker and Srija = 4 + 8
= 12

Number of potatoes got by Aboobacker and Srija = 6 + 9
= 15

Now,

Number of tomatoes got by Nancy = 20 – 12
= 8 tomatoes

Number of potatoes got by Nancy = 18 – 15
= 3

GUESS AND CHECK PAGE: 61

A) What part of each shape is coloured?

First guess the answer, then check.

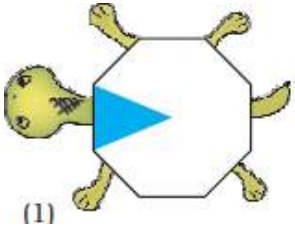

(1)

Solution:-

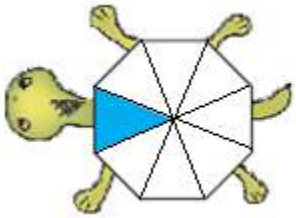

By looking at the figure we can say that, 1/8 of the shape is coloured.

(2)

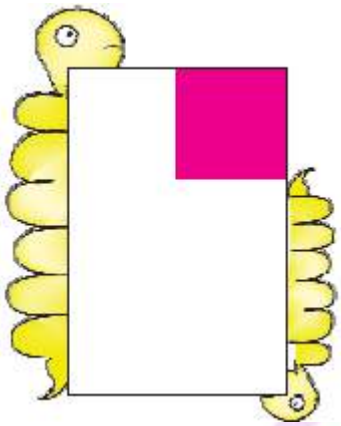

Solution:-

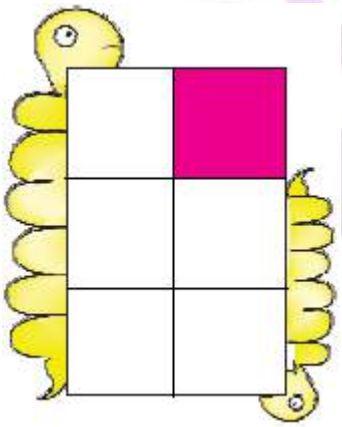

By looking at the figure we can say that, 1/6 of the shape is coloured.

(3)

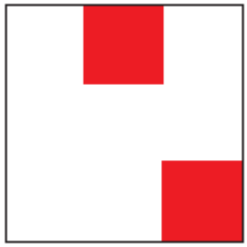

Solution:-

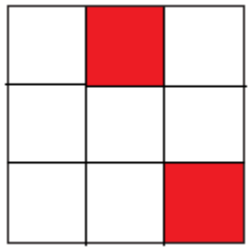

By looking at the figure we can say that, 2/9 of the shape is coloured.

(4)

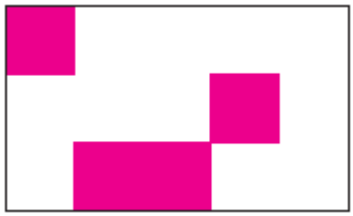

Solution:-

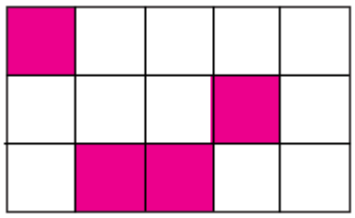

By looking at the figure we can say that, 3/12 of the shape is coloured.

2. Coloured Parts
Complete these
(i)

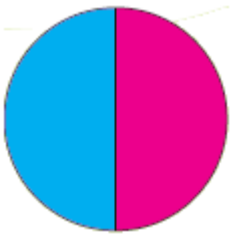

This circle is divided into two equal parts. Out of equal _____ parts one part is coloured blue.
Solution:-
This circle is divided into two equal parts. Out of equal 2 parts one part is coloured blue.

(ii)

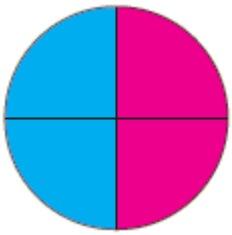

Here the circle is divided into _____ equal parts. Out of _____ equal parts, parts _____ are coloured blue.

Solution:-

Here the circle is divided into four equal parts. Out of four equal parts, parts two are coloured blue.

(iii)

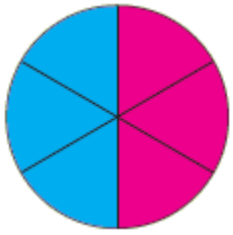

Here the circle is……

Solution:-

Here the circle is divided into six equal parts. Out of six equal parts, parts three are coloured blue.

(iv)

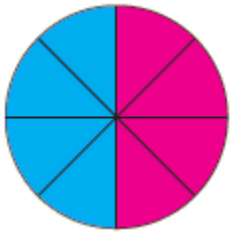

Here the circle is……

Solution:-

Here the circle is divided into eight equal parts. Out of eight equal parts, parts four are coloured blue.

So we can say that ½ = (2/4) = (3/6) = (4/8)

3.

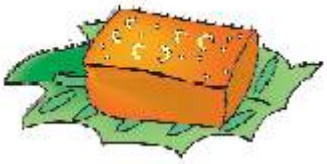

Cutting the Halwa
Ramesh bought a piece of halwa for his children Ammu and Anu.

He divided it equally for them.

(i) Each will get _____ part of halwa.
Solution:-

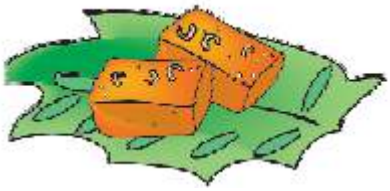

Each will get ½ part of halwa.

This piece is too big. We can't eat it, they said.
(ii)

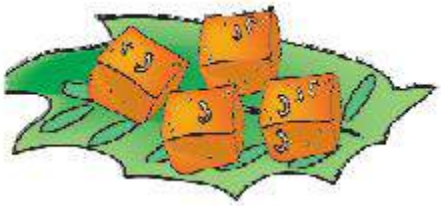

So he divided the pieces into half again. Now how many pieces will Ammu get?
Solution:-
Ammu get two pieces.

(iii) What part of the halwa is it?
Solution:-
2/4 part of halwa, or ½ part of halwa.

"Make it even smaller, Dad" they asked.

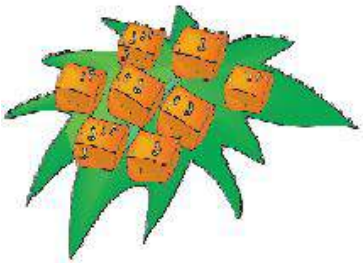

So he again cut the halwa into smaller pieces.

"Ok, thank you, Dad".
(i) Now how many pieces will each get?
Solution:-
Now, Ammu and Anu get four piece each.

(ii) What part of the halwa is each piece now?
Solution:-
Each piece is now 1/8 part of halwa.

(iii) If Ramesh had cut the halwa into 6 equal parts how many pieces each have got? Look at your answers for questions 1 to 4 and write — ½ = ___ = ___=____
Solution:-
If Ramesh had cut the halwa into 6 equal parts each got 3 pieces of halwa.
Then,
½ = 2/4 = 3/6 = 4/8 = 5/10 = 6/12

4. Parts of the Strip
(i) Look at the picture. Write what part of the strip is each green piece. Write the part for a piece of each colour.

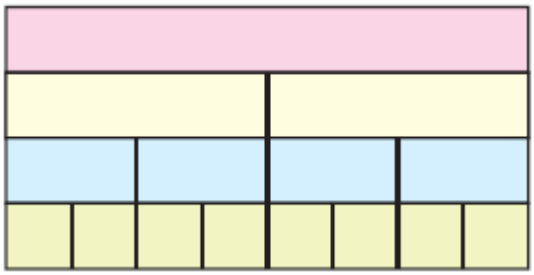

Solution:-

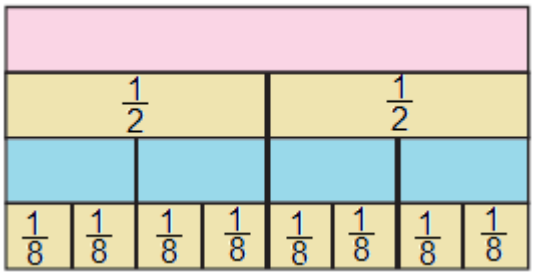

(ii) How many one-fourths will make a half?
Solution:-
Two one-fourth will make a half.
= ¼ + ¼

= 2/4 [divide both numerator and denominator by 2]
= ½ = half

(iii) How many 1/8 will make ¼?
Solution:-
Two 1/8 will make ¼.
= 1/8 + 1/8
= 2/8 [divide both numerator and denominator by 2]
= ¼

(iv) How many 1/8 are in ½?
Solution:-
Four 1/8 are in ½.
= 1/8 + 1/8 + 1/8 + 1/8
= 4/8
= ½ [divide both numerator and denominator by 4]

5. Patterns

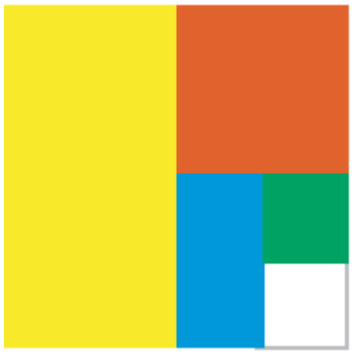

Look at the square.

(i) What part is coloured blue?
Solution:-

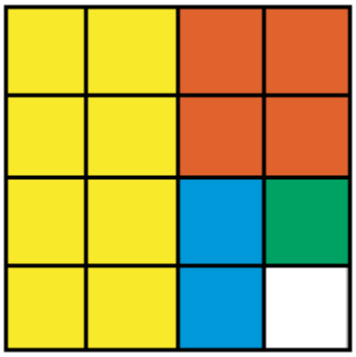

From the above figure, we can say that, out of 16 squares 2 squares are coloured blue. i.e. 2/16 or 1/8 part is coloured blue.

(ii) What part is green?
Solution:-
From the above figure, we can say that, out of 16 squares 1 square coloured green. i.e. 1/16 part is coloured green.

6. From a Part to the Whole
(i) This show 1/5 petals of a flower. Complete the flower by drawing the other petals.

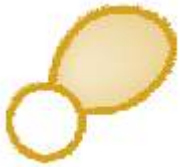

Solution:-

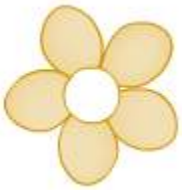

(ii) The picture shows one-third of the blades of a fan. Complete the picture by drawing the other blades.

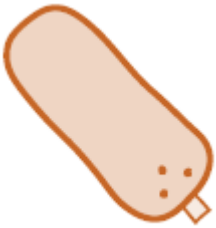

Solution:-

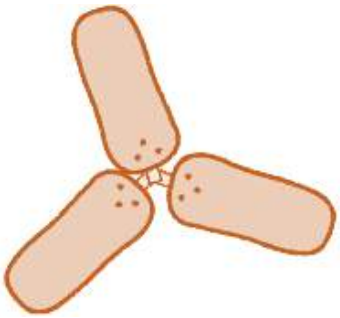

(iii) Half of the blades of another fan are shown here. Complete the picture by drawing the other half. How many blades have you drawn?

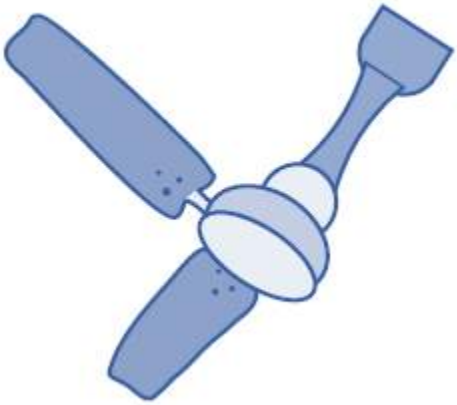

Solution:-

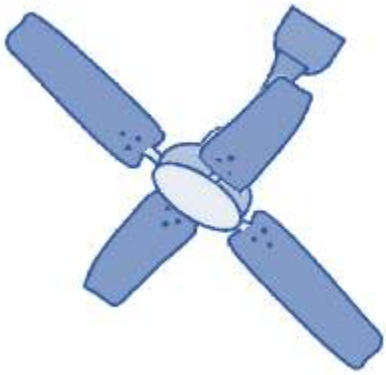

7. Rupees and Paise

(i) How many 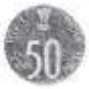 **will make one rupee?**
Solution:-
Two 50 paise coin make one rupee coin.

(ii) Is 50 paise half of one rupee?
Solution:-
Yes, 50 paise is half of one rupee.

(iii) How many 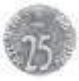 **will make one rupee?**
Solution:-
Four 25 paise coin make one rupee.

(iv) 25 paise is _____ part of one rupee
Solution:-
25 paise is ¼ part of one rupee.

(v) 20 paise is _____ part of one rupee
Solution:-
20 paise is 1/5 part of one rupee.
Five 20 paise coin make one rupee.

(vi) How many 10 paise will make one rupee?
Solution:-
Ten 10 paise coin make one rupee.

(vii) So 10 paise is _____ part of one rupee.
Solution:-
So 10 paise is 1/10 part of one rupee.

8.

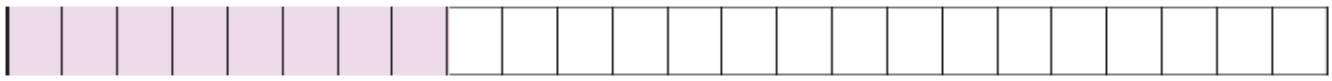

Arun's Time Table

Sleeping: One third of a day
Use different colours to show,
Playing: One eighth of a day
Studying: ¼ of a day
Solution:-

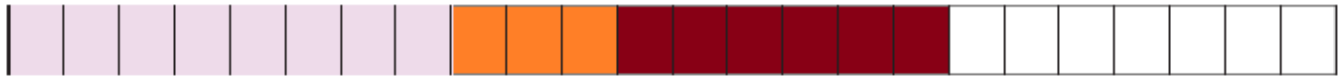

We know that, 24 hours in a day and above figure contains 25 box.
So, Arun spent one eighth of a day for playing = (1/8) × 24
= 1 × 3
= 3 hours = 3 box
He spent ¼ of a day for studying = ¼ × 24
= 1 × 6
= 6 hours = 6 box

(i). How many hours does Arun take for Sleeping, studying and Playing?

Solution:-
8 hours for sleeping, 6 hours for studying and 3 hours for playing.

(ii) What part of the day does he use for other activities?
Solution:-
He use 7/24 part of the day for other activities.

9.

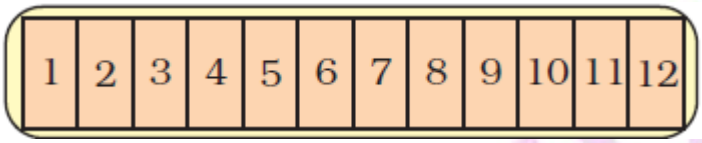

School Magazine
A school has decided to bring out a magazine every quarter of the year. How many magazines will they have in a year? If they want to print it at the end of each quarter of a year, which are the months for printing? Mark the number for those months.

Solution:-
From the question it is given that, school has decided to bring out a magazine every quarter of the year.
We know that, there are 12 months in a year.
Quarter of the year = ¼ × 12
= 1 × 3
= 3 months
So, for every three months, school has to bring out a new magazine.

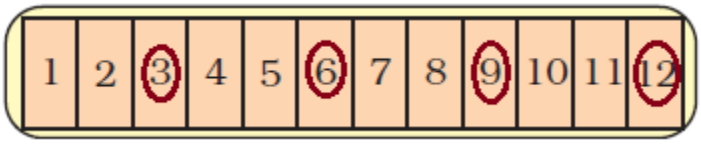

10. Sleeping Beauty
Have you heard of Kumbhakarna, the brother of Ravana? He is famous for sleeping for half a year.
(i) Most people sleep about 8 hours a day. Then what part of a day is it?
Solution:-
We know that, 24 hours in a day.
Given, most people sleep about 8 hours a day = 8/24
= 1/3 part of a day

(ii) So what part of a year do they sleep? A person 60 years old must have slept _____ years!!!

Solution:-

A person 60 years old must have slept for = 1/3 × 60
= 1 × 20
= 20 years

11.

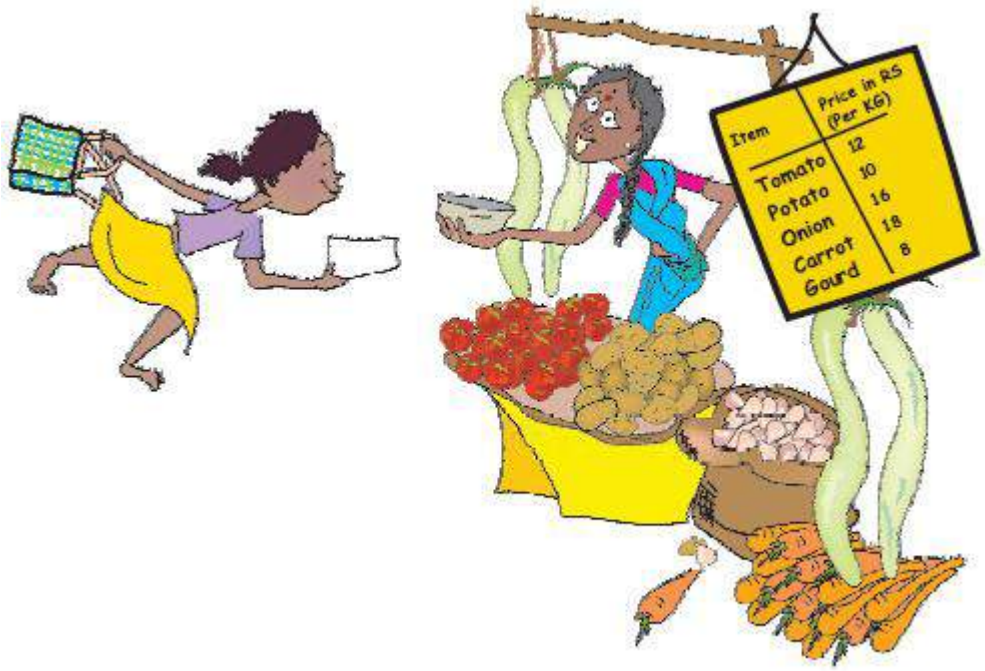

Keerti's shopping list

Look at the yellow price list.

a) How much does 2 kg of tomato cost?

Solution:-

From the price list 1 kg of tomato = ₹ 12

Then, cost of 2 kg of tomato = 12 × 2
= ₹ 24

b) How much does kg of tomato cost?

Solution:-

From the price list 1 kg of tomato = ₹ 12

c) Kiran wants 2½ kg of tomato. How much will it cost?

Solution:-

From the price list 1 kg of tomato = ₹ 12

For ½ kg of tomato = ½ × 12

= ₹ 6

Then, cost of 2 kg of tomato = 12 × 2

= ₹ 24

So, cost of 2½ kg of tomato = 24 + 6

= ₹ 30

d) How much does 3½ kg potato cost?

Solution:-

From the price list 1 kg of potato = ₹ 10

For ½ kg of potato = ½ × 10

= ₹ 5

Then, 3 kg of potato = 3 × 10

= ₹ 30

So, cost of 3½ kg of potato = 30 + 5

= ₹ 35

e) What is the price of 1¼ kg of carrot?

Solution:-

From the price list 1 kg of Carrot = ₹ 18

For ¼ kg of carrot = ¼ × 18

= 9/2

= ₹ 4.5

Then, 1¼ kg of carrot = 18 + 4.5

= ₹ 22.5

f) He bought a gourd of weight 4¾ kg and it costs?

Solution:-

From the price list 1 kg of Gourd = ₹ 8

For 4 kg of Gourd = 8 × 4

= ₹ 32

For ¾ kg of Gourd = ¾ × 8

= 3 × 2

= ₹ 6

Then, cost of 4¾ kg of Gourd = 32 + 6

= ₹ 38

g) Look at the shopping list in Keerti's hand. How much will she have to pay to buy all

of these?
Solution:-

Item	Price per kg	Total price
Potato 2¼ kg	10	22.50
Carrot 3¼ kg	18	67.50
Gourd 1 ½ kg	8	12
Total		₹ 102

12. Raheem's journey
Raheem has to travel 1¼ km to reach school. What distance does he travel to go to school and come back home?
Solution:-
From the question it is given that,
To reach the school Raheem has to travel = 1 ¼ km = 5/4 km
From school to home = 1 ¼ km = 5/4 km
Total distance travelled by Raheem = 5/4 + 5/4
= 10/4
= 5/2
= 2 ½ km
Therefore, he travel to go to school and come back home = 2 ½ km

13. What coins?
Latha bought a pencil and a pen for seven and a half rupees. She gave Rs 10/–. The shopkeeper gave back the money in half and quarter rupees. What are the coins she got?
From the question it is given that,
Latha bought a pencil and a pen for = ₹ 7½
Money given by latha to the shopkeeper = ₹ 10
Shopkeeper gave back the money = 10 – 7.5
= ₹ 2.5
So, the shopkeeper can return as ₹ 2.5 in the following ways
a) 1 half rupee coin and 8 quarter rupee coins
b) 2 half rupee coins and 6 quarter rupee coins
c) 3 half rupee coins and 4 quarter rupee coins
d) 4 half rupee coins and 2 quarter rupee coins

14. At the railway station

Your attention please. Mangalore Express coming from Mangalore and going to Thiruvananthapuram is now running late by half an hour.
Oh the train is late today. The right time is a quarter to 7.
a) What time is the train expected to come today?
Solution:-
The right time is a quarter to 7 i.e. 6: 45
But, train is delayed by half an hour i.e. 30 minutes.
So, exact time train will arrive at 6: 45 + 0: 30 = 7: 15

b) Nazia gets off at a station after 2½ hours from this station. What time will she get off?
Solution:-
From the question,
Nazia gets off at a station after = 2: 30 hours
Then, total time taken by Nazia to reach = 2: 30 + 7: 15
= 9: 45

c) Shaji will take 5 hours to reach Ernakulam by this train. At what time will he reach there?
Solution:-
From the question, it is given that,
Shaji will take 5 hours to reach Ernakulam
Then, total time taken by Shaji to reach Ernakulam = 7: 15 + 5
= 12: 15