Class 2 Maths Worksheet - I

1. Annie gives you three apples, then John takes away two. How many apples do you have right now?

A. 1
B. 2
C. 3
D. 0

2. Which among these is an odd number?

A. 20
B. 23
C. 26
D. 28

3. Which among these is an even number?

A. 22
B. 23
C. 55
D. 61

4. Annie gives you three apples, John gives you another two apples. How many apples do you have right now?

A. 3
B. 2
C. 5
D. None

5. You have 10 apples. And you need to divide the 10 apples among your 2 friends Annie and John. How much would they each get?

A. 1 each
B. 2 each
C. 10 each
D. 5 each

6. Which is the biggest number among the following?

A. 1000
B. 00100
C. 00001
D. 00010

7.

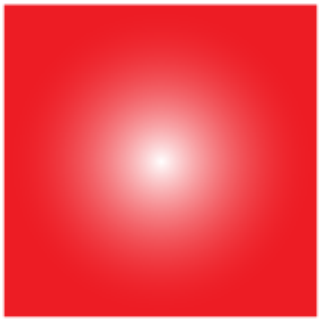

How many corners does this shape have?

© Byjus.com

A. 0
B. 2
C. 5
D. 4

8.

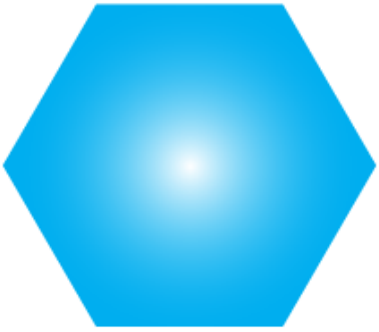

How many corners does this shape have?

© Byjus.com

A. 2
B. 5
C. 6
D. 9

9.

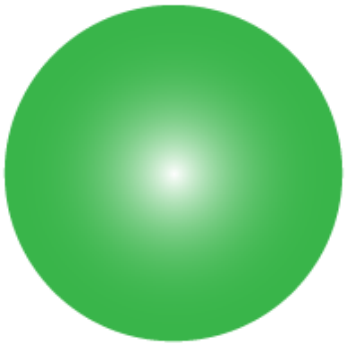

How many corners does this shape have?

© Byjus.com

A. 0
B. 1
C. 2
D. 3

10. You are given 6 candies, and then you ate two because you were hungry. Now, you need to share the remaining candies with two of your friends equally. How much would each of your friends get?

A. 1
B. 2
C. 3
D. None.