# MATHEMATICS

***(Two hours and a half)***

*Answers to this Paper must be written on the paper provided separately.*

*You will **not** be allowed to write during the first **15** minutes.*

*This time is to be spent in reading the question paper.*

*The time given at the head of this Paper is the time allowed for writing the answers.*

---

*Attempt **all** questions from **Section A** and **any four** questions from **Section B**.*

***All working, including rough work, must be clearly shown and must be done on the same sheet as the rest of the answer.***

***Omission of essential working will result in loss of marks.***

*The intended marks for questions or parts of questions are given in brackets [ ].*

*Mathematical tables are provided.*

---

## SECTION A (40 Marks)

*Attempt **all** questions from this Section.*

**Question 1**

(a) Rationalize the denominator: [3]

$$\frac{14}{5\sqrt{3}-\sqrt{5}}$$

(b) Factorize the given expression completely: [3]

$6x^2 + 7x - 5$

(c)

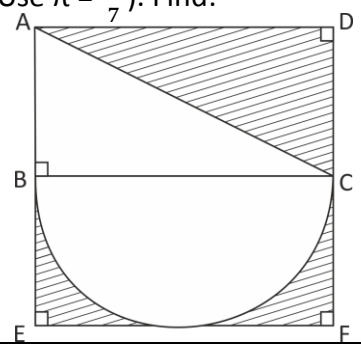

In the given figure, AB = $\frac{1}{2}$ BC, where BC = 14 cm (Use $\pi = \frac{22}{7}$). Find: [4]

(i) Area of quad. AEFD

(ii) Area of $\Delta$ABC

(iii) Area of semicircle.

Hence find the area of shaded region.

https://byjus.com

**Question 2**

(a) Mr. Ravi borrows ₹ 16,000 for 2 years. The rate of interest for the two successive years are 10% and 12% respectively. If he repays ₹ 5,600 at the end of first year, find the amount outstanding at the end of the second year. [3]

(b) Simplify: [3]

$$\left(\frac{8}{27}\right)^{-\frac{1}{3}} \times \left(\frac{25}{4}\right)^{\frac{1}{2}} \times \left(\frac{4}{9}\right)^{0} + \left(\frac{125}{64}\right)^{\frac{1}{3}}$$

(c)

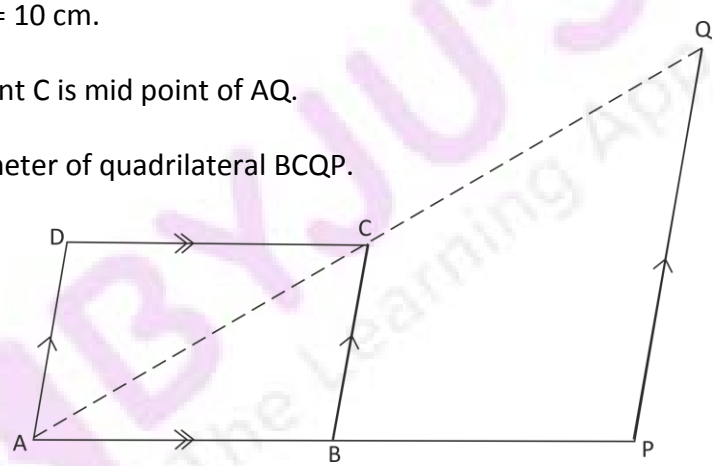

In the given figure, ABCD is a parallelogram. AB is produced to P, such that AB = BP and PQ is drawn parallel to BC to meet AC produced at Q. Given AB = 8 cm, AD = 5 cm, AC = 10 cm. [4]

(i) Prove that point C is mid point of AQ.

(ii) Find the perimeter of quadrilateral BCQP.

**Question 3**

(a) Solve following pairs of linear equations using cross-multiplication method: [3]

$5x - 3y = 2$

$4x + 7y = -3$

(b) Without using tables, evaluate: [3]

$$4\tan 60^\circ \sec 30^\circ + \frac{\sin 31^\circ \sec 59^\circ + \cot 59^\circ \cot 31^\circ}{8\sin^2 30^\circ - \tan^2 45^\circ}$$



https://byjus.com

(c) Construct a frequency polygon for the following frequency distribution, using a graph sheet. [4]

| Marks | 40 – 50 | 50 – 60 | 60 – 70 | 70 – 80 | 80 – 90 | 90 – 100 |
|---|---|---|---|---|---|---|
| No. of students | 7 | 18 | 26 | 37 | 20 | 6 |

Use 2 cm = 10 marks

2 cm = 5 students

**Question 4**

(a) Evaluate : [3]

$$3log2 - \frac{1}{3}log27 + log12 - log4 + 3log5$$

(b) If $x - \frac{1}{x} = 3$, Evaluate $x^3 - \frac{1}{x^3}$ [3]

(c)

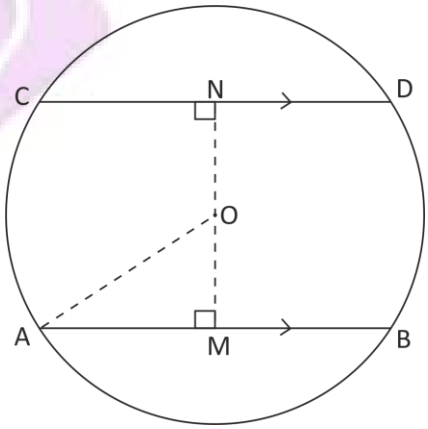

In the given diagram 'O' is the centre of the circle and AB is parallel to CD. AB = 24 cm and distance between the chords AB and CD is 17 cm. If the radius of the circle is 13 cm, find the length of the chord CD. [4]

https://byjus.com

## SECTION B (40 Marks)

*Attempt any **four** questions from this Section*

**Question 5**

(a) Find the coordinates of the points on Y-axis which are at a distance of $5\sqrt{2}$ units from the point (5,8). [3]

(b)

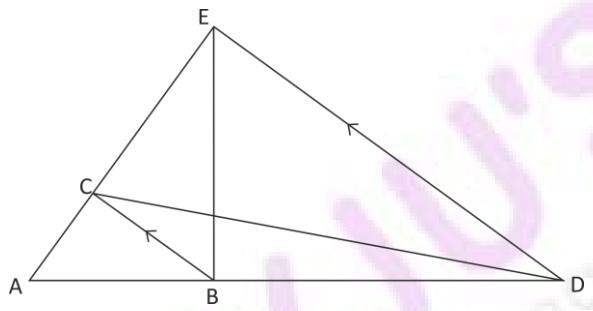

In the given figure BC is parallel to DE. Prove that: [3]

area $\Delta$ABE = area $\Delta$ACD

(c) A sum of ₹ 12,500 is deposited for 1½ years, compounded half yearly. It amounts to ₹ 13,000/- at the end of first half year. Find: [4]

(i) The rate of interest

(ii) The final amount. Give your answer correct to the nearest rupee.

**Question 6**

(a) Construct a prallellogram ABCD in which AB = 6.4 cm, AD = 5.2 cm and **the perpendicular** distance between AB and DC is 4 cm. [3]

(b) Factorize: [3]

$4a^2 - 9b^2 - 16c^2 + 24bc$



https://byjus.com

(c)

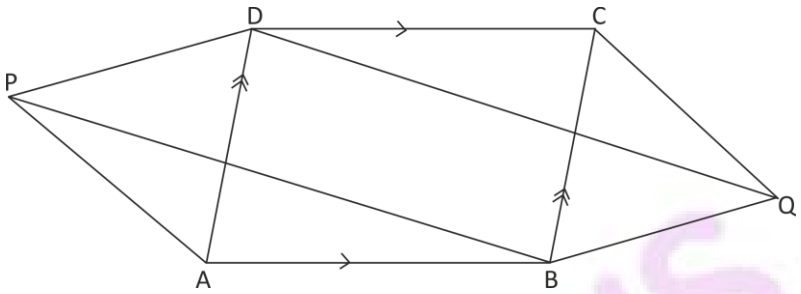

In the given diagram ABCD is a parallelogram. $\Delta$APD and $\Delta$BQC are equilateral triangles. Prove that: [4]

(i) $\angle$PAB = $\angle$QCD

(ii) PB = QD

**Question 7**

(a) Solve for $x$; where $0° \leq x \leq 90°$ [3]

$$\sin^2 x + \cos^2 30° = \frac{5}{4}$$

(b) Evaluate for $x$: [3]

$$\left(\sqrt{\frac{5}{3}}\right)^{x-8} = \left(\frac{27}{125}\right)^{2x-3}$$

(c)

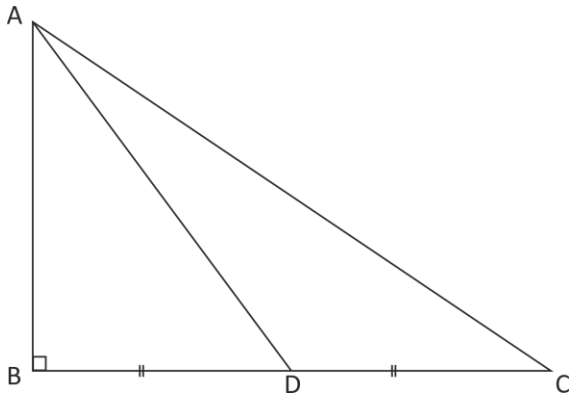

In the given figure, triangle ABC is a right angle triangle with $\angle$B = 90° and D is mid point of side BC. Prove that: [4]

$AC^2 = AD^2 + 3CD^2$

https://byjus.com

**Question 8**

(a)

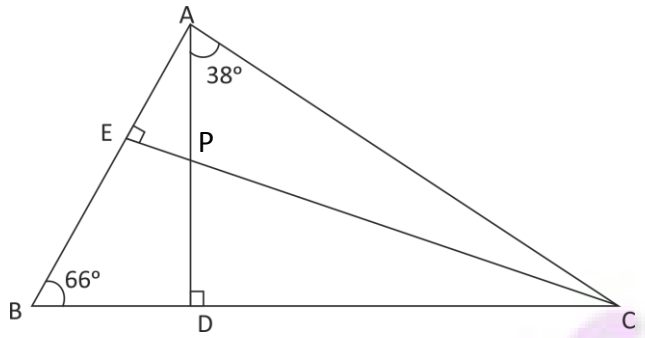

In the given figure ∠ABC = 66°, ∠DAC = 38°. CE is perpendicular to AB and AD is perpendicular to BC. Prove that: CP > AP [3]

(b) Mr. Mohan has ₹ 256 in the form of ₹1 and ₹ 2 coins. If the number of ₹ 2 coins are three more than twice the number of ₹ 1 coins, find the total value of ₹ 2 coins. [3]

(c) Find: [4]

(i) Mean and

(ii) Median

for the following observations:

10, 47, 3, 9, 17, 27, 4, 48, 12, 15

**Question 9**

(a) Three cubes are kept adjacently, edge to edge. If **the** edge of each cube is 7 cm, find total surface area of the resulting cuboid. [3]

(b)

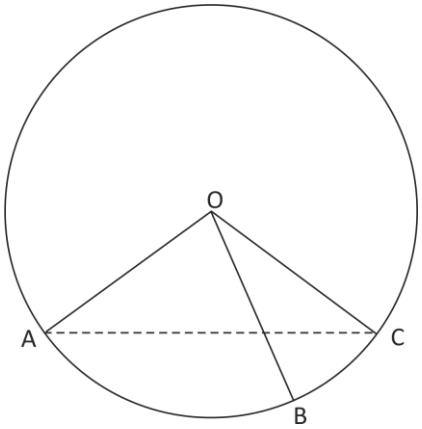

In the given figure, arc AB = twice arc BC and ∠AOB = 80°. Find: [3]

(i) ∠BOC

(ii) ∠OAC

https://byjus.com

(c) Solve graphically **the** following system of linear equations **(use graph sheet):** [4]

$$x - 3y = 3$$

$$2x + 3y = 6$$

Also, find the area of the triangle formed by these two lines and the y-axis.

**Question 10**

(a) Each interior angle of a regular polygon is 135°. Find: [3]

(i) the measure of each exterior angle.

(ii) number of sides of the polygon.

(iii) name the polygon.

(b) If log4 = 0.6020, find the value of log80. [3]

(c)

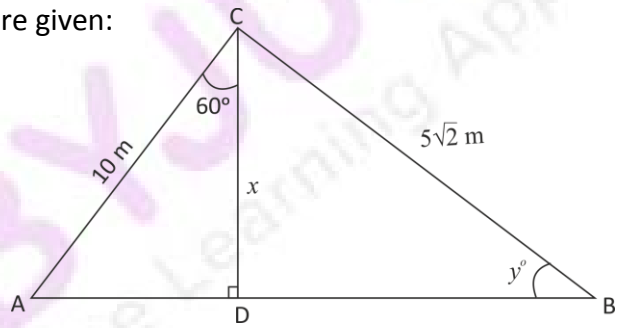

**Evaluate** $x$ and $y$ from the figure given: [4]

**Question 11.**

(a) ΔABC is an isosceles triangle such that AB = AC. D is a point on side AB such that BC = CD. Given ∠BAC = 28°. Find the value of ∠DCA. [3]

(b) Prove that opposite angles of a parallelogram are equal. [3]

(c)

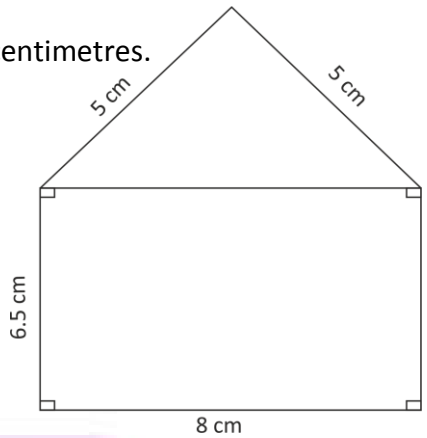

The cross-section of a 6 m long piece of metal is shown in the figure. Calculate: [4]

(i) the area of the cross-section

(ii) The volume of the piece of metal in cubic centimetres.